First in Class First in Life

Cosmo School

1st Term

Revision worksheet

Subject: **G. Science** Chapter: **Living & non-living things**

1. Chose the correct answer and put a tick (√) mark beside it:

1) Which one is living thing?

a. 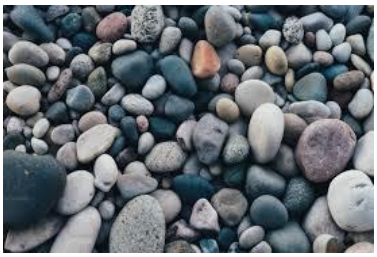

b. 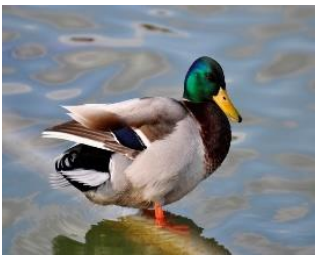

c. 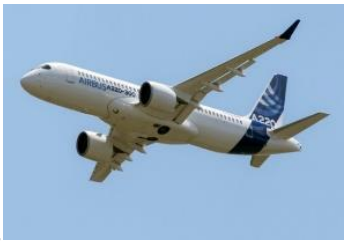

2) Which one can grow on its own?

a. 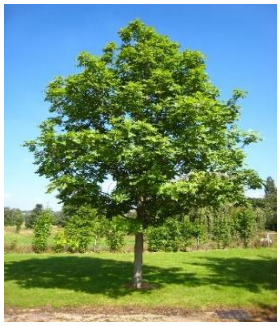

b. 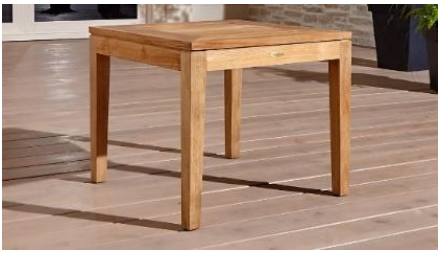

c. 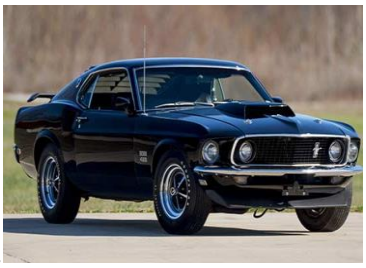

3) Which one can feel?

a. 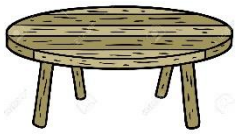

b. 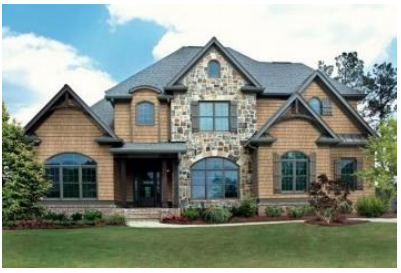

c. 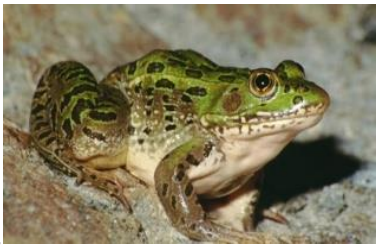

4) Which one can have baby?

a. 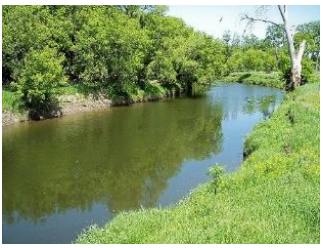

b. 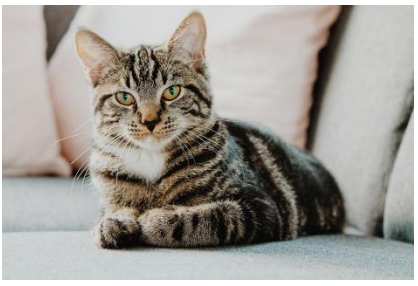

c. 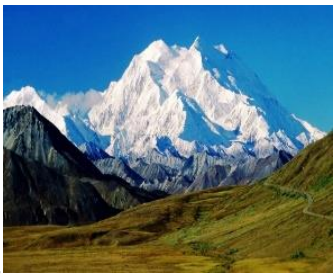

5) Which one is natural non-living thing?

a. 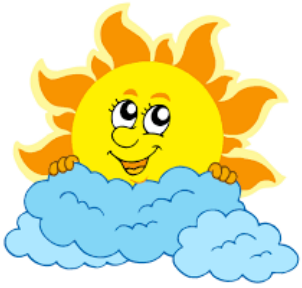

b. 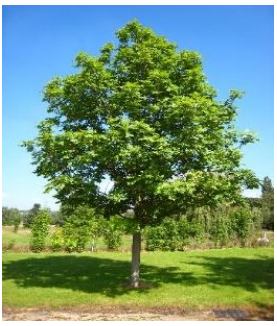

c. 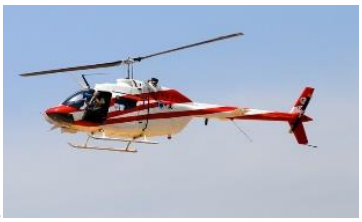

6) Which one is man-made thing?

a. 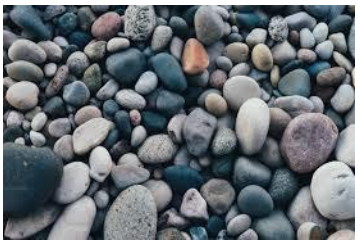

b. 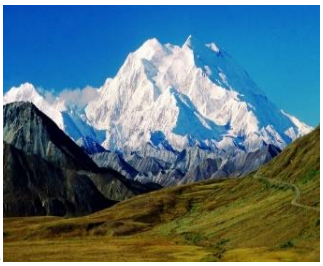

c. 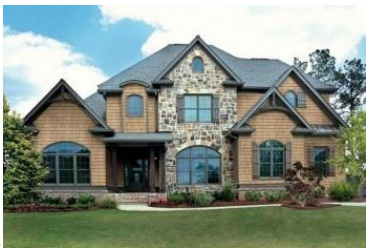

7) Which one can move?

a. 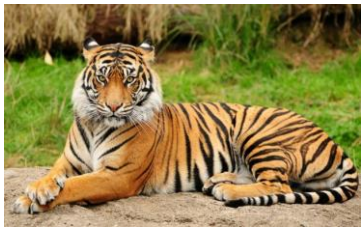

b. 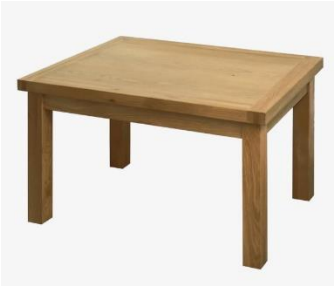

c. 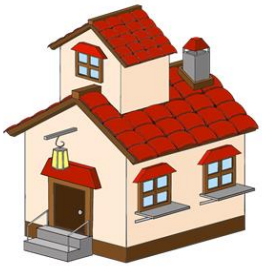

8) Which one can eat?

a. 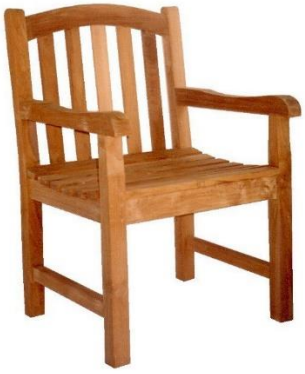

b. 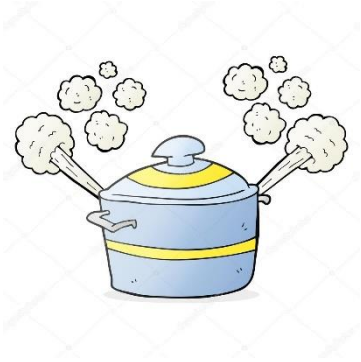

c. 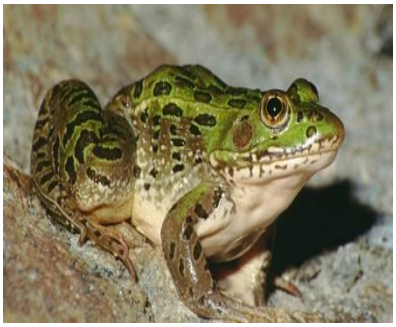

2. **Write down the missing letters to make a meaningful word with the help of the given pictures:**

1) m ____ u ____ t ____ i ____	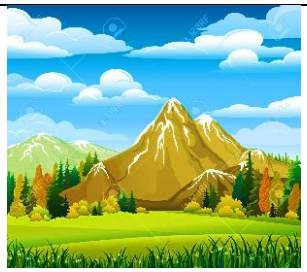
2) ____ i ____ e ____	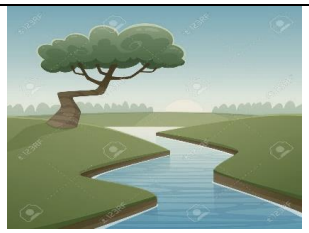
3) s ____ ____ n ____	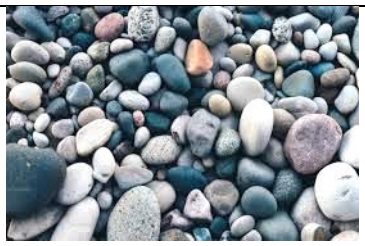
4) s ____ a ____	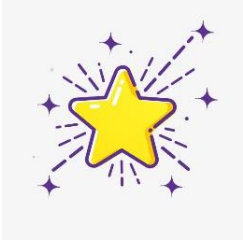
5) ____ o ____ e	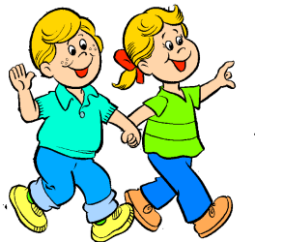
6) g ____ o ____	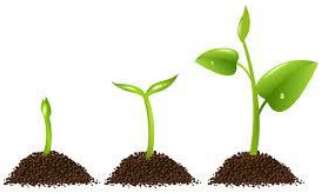
7) f____ e ____	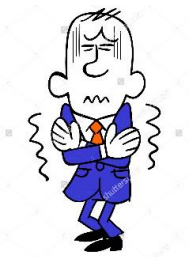

3. Fill in the blanks with the following appropriate words:

natural	non-living	can not	living	bus	seed

a. A star is a _____ non-living thing.

b. Plants _____ move on their own.

c. A small plant is born from _____.

d. A toy is a _____ thing.

e. All plants and animals are _____ things.

f. A _____ is a man-made thing.

4. Read the following sentences and put a tick (√) mark on the correct option:

a. A river is made by man. (**True / False**)

b. Living things can feel. (**True / False**)

c. Snow is living things. (**True / False**)

d. A stone can breathe. (**True / False**)

e. Water and moon are natural non-living things. (**True / False**)

f. A fish does not need food. (**True / False**)

g. A plant can walk. (**True / False**)

5. Match with the correct option by drawing a line:

a) Ball		sun
b) Plant		Bridge
c) Natural non-living thing		play
d) Made by man		banyan

6. Look at the pictures below. Colour the things which are living in these pictures.

a)

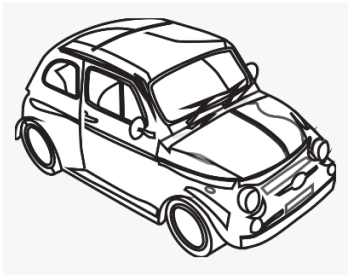

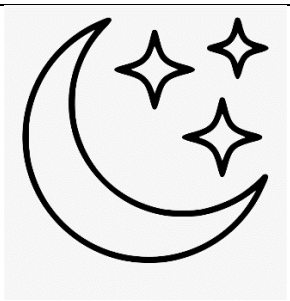

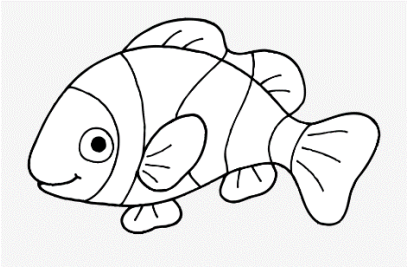

b)

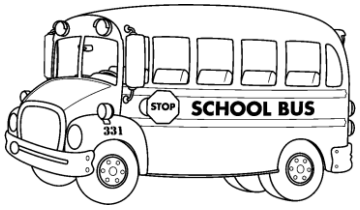

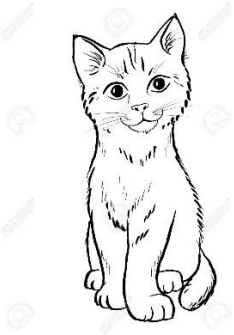

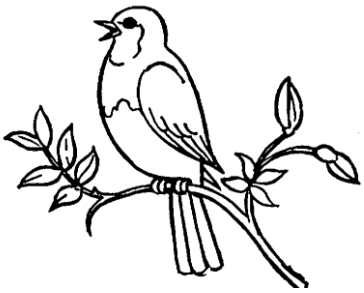

c)

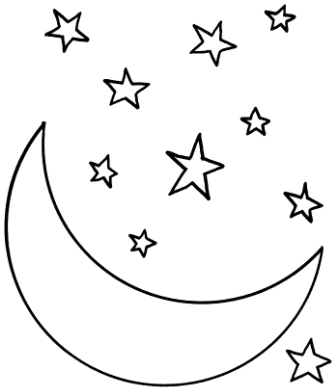

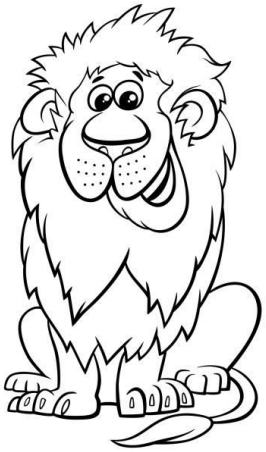

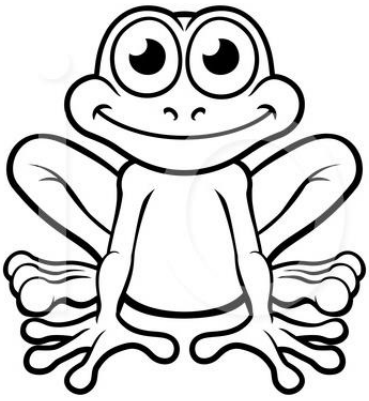

d)

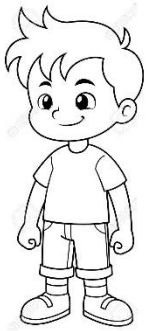

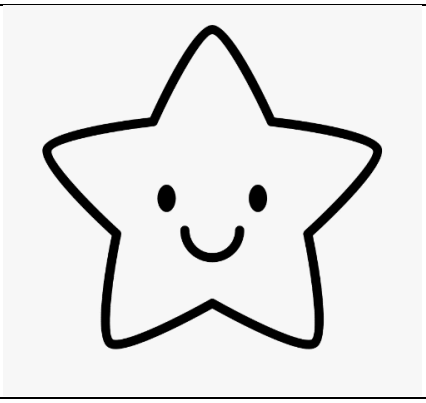

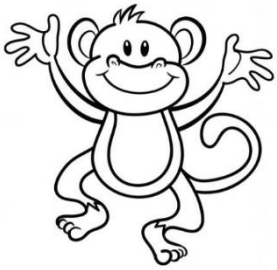

First in Class First in Life

Cosmo School

1st Term

Revision worksheet

Subject: **G. Science** Chapter: **Materials**

1. Write down the material name given in the table below, by which these objects in the picture are made of:

wood	paper	plastic	metal	glass	cloth

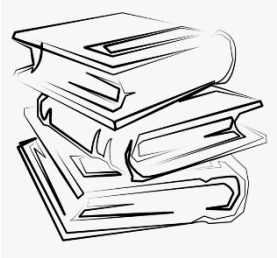

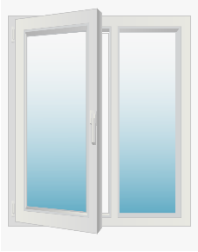

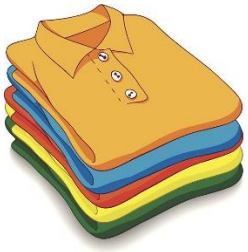

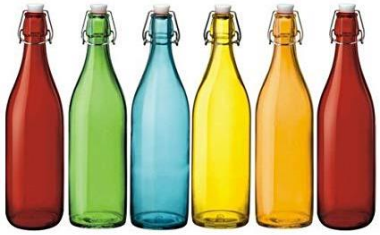

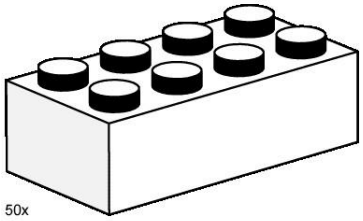

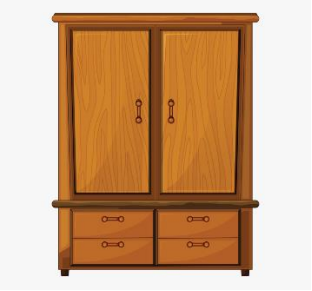

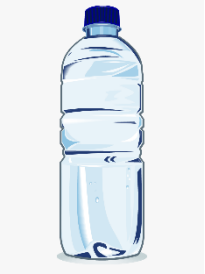

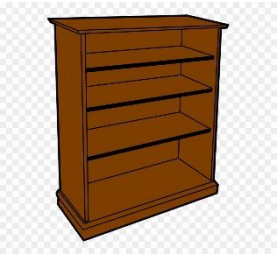

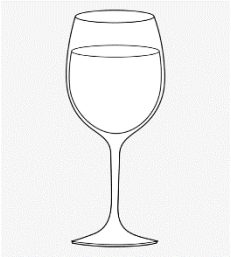

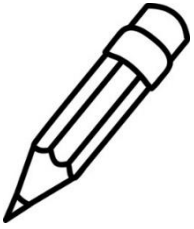

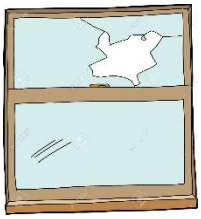

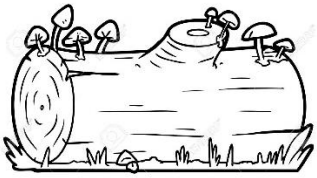

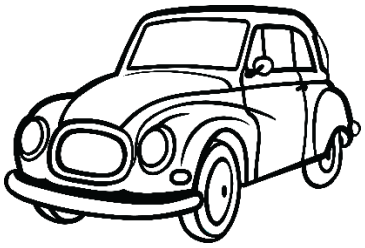

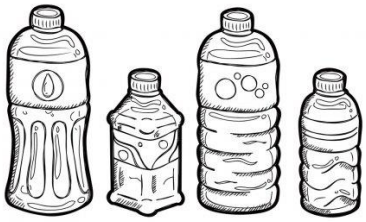

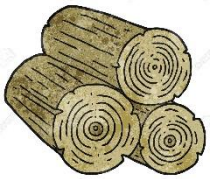

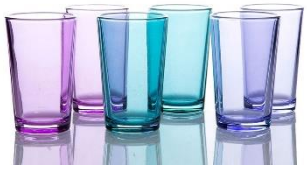

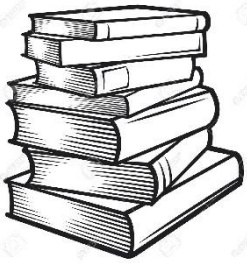

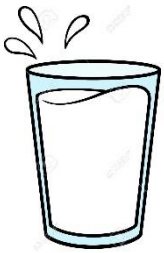

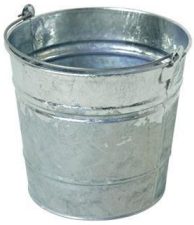

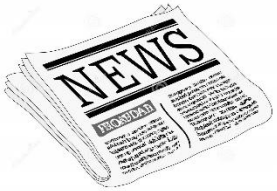
NEWS

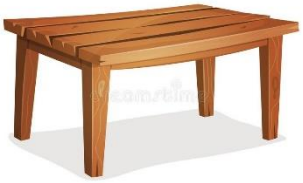

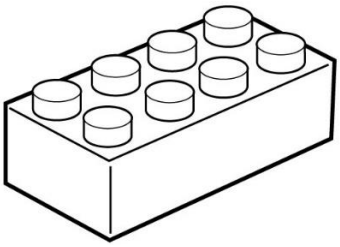

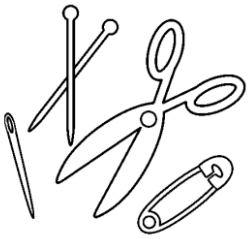

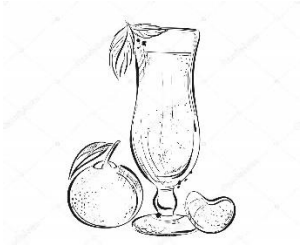

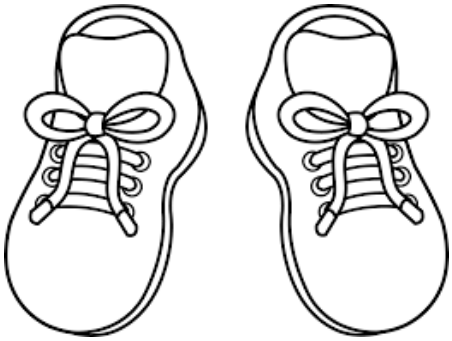

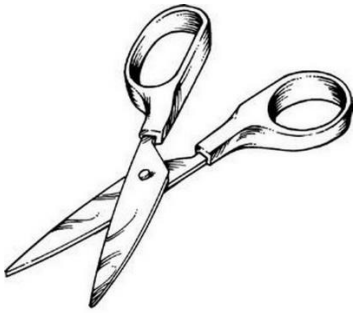

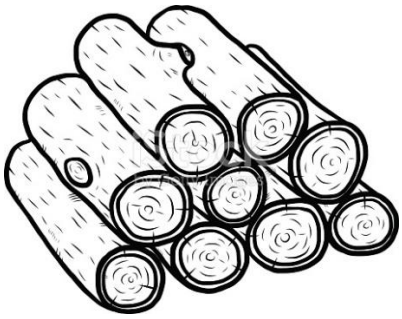

2.

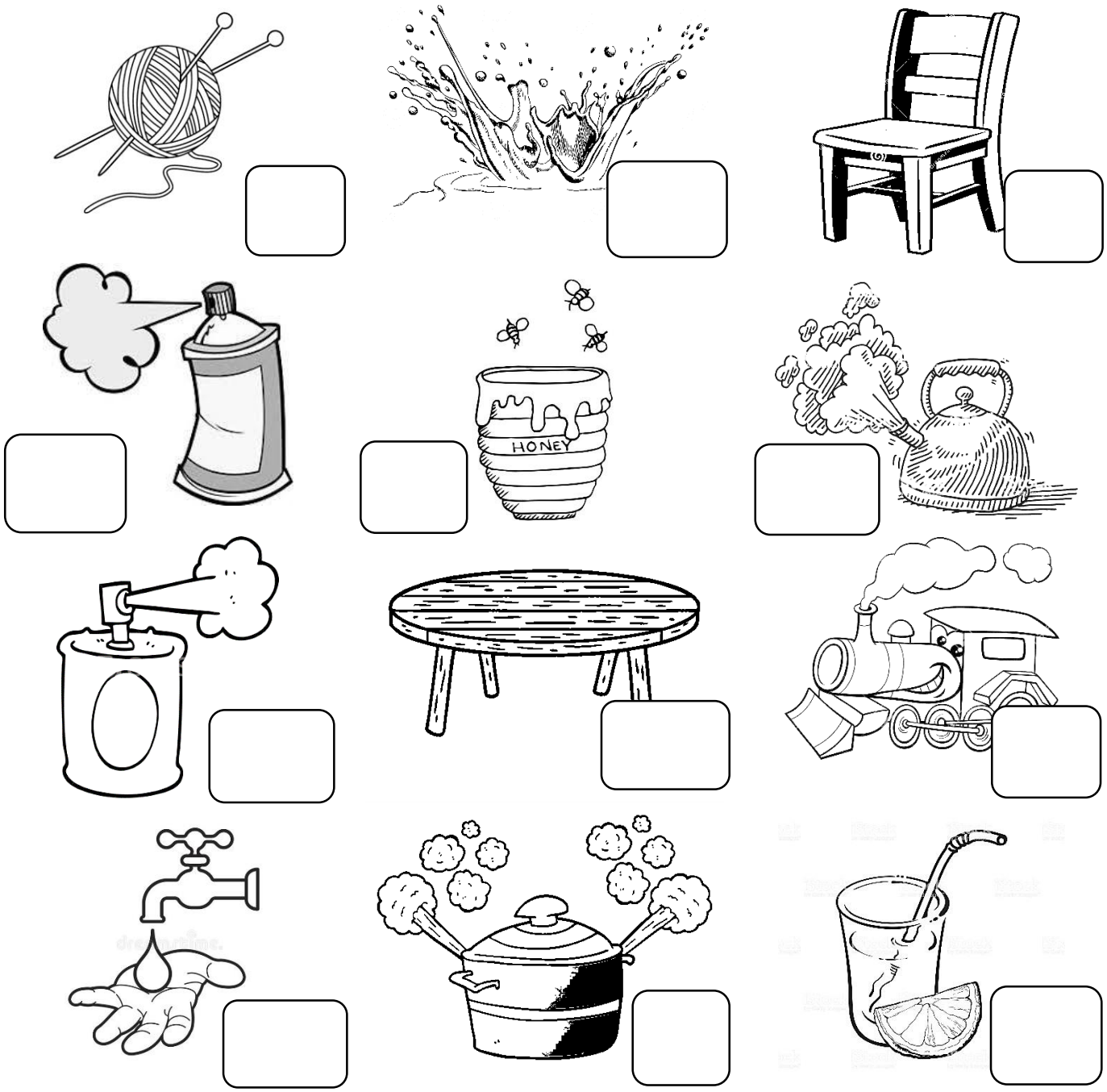

Mark each material with the correct letter using the given key:

Solid= S	Liquid=L	Gas=G

3. Chose the correct answer and put a tick (√) mark beside it:

1)

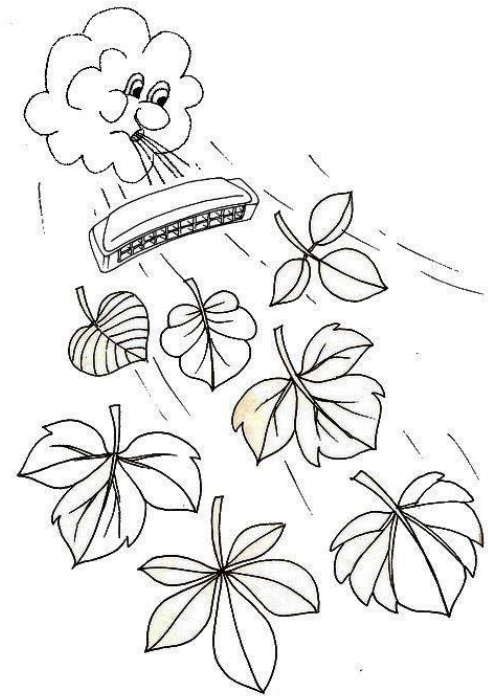

Cloth is a __ thing.

i. solid ii. liquid iii. wood

2) Book is made by __.

i. paper ii. plastic iii. glass

3) Laptop is made by__.

i. paper ii. metal iii. liquid

4)

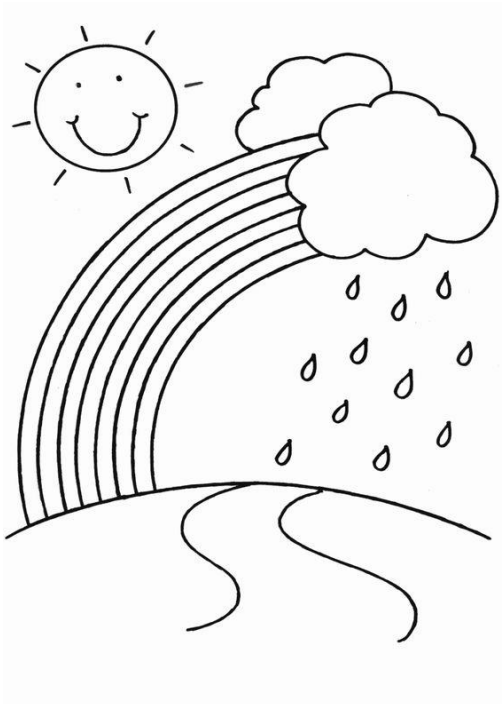

Milk is ___ thing.

i. solid ii. liquid iii. gas

5) Wood is very __.

i. hard ii. soft iii. liquid

6) Liquids can be __.

i. poured ii. cut iii. bent

7) There are __ types of materials.

i. 5 ii. 3 iii. 6

8) Steel is __ material.

i. solid ii. liquid iii. gas

9) Juice is __ material.

i. liquid ii. gas iii. solid

10) Oil is __ material.

i. liquid ii. solid iii. gas

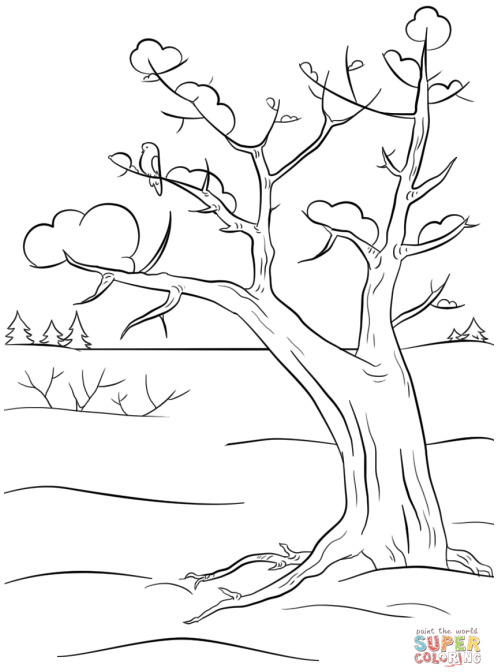

4. Fill in the blanks with the following appropriate words:

hard	tear	woods	poured

a. _____ can be cut easily with a saw.

b. Liquids can be _____.

c. Metal is very _____.

d. Paper can _____ easily.

5. Write two things name made out each of the following:

a. Glass = _____, _____.

b. Paper = _____, _____.

c. Plastic = _____, _____.

d. Wood = _____, _____.

e. Metal = _____, _____.

f. Cloth = _____, _____.

First in Class First in Life

Cosmo School

1st Term

Revision worksheet

Subject: **G. Science** Chapter: **My Body**

1.

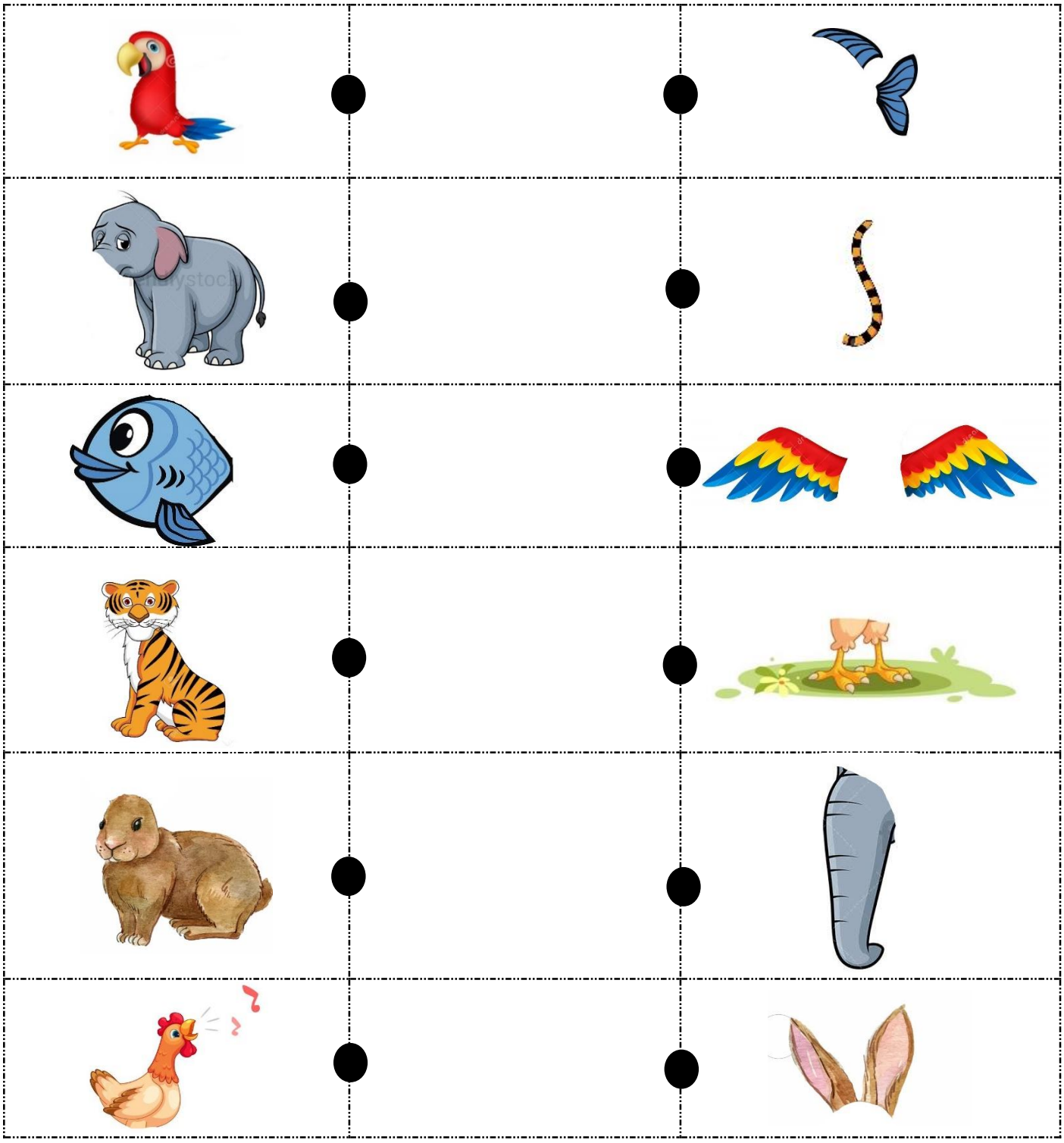

Match the body parts with the correct animal by drawing a straight line:

2. Draw a circle around the picture that is correct

a. 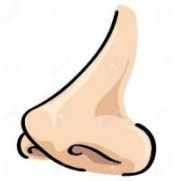	b. 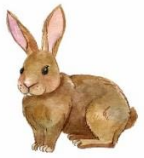
Nose	Bird
c. 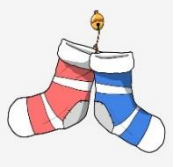	d. 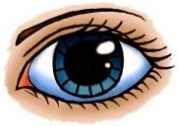
Sock	Eye
e. 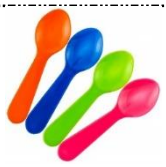	f. 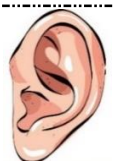
Table	Tongue
g. 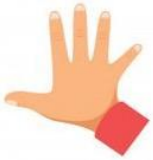	h. 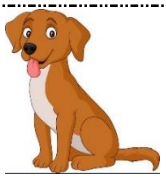 _____
Feet	Cat

3. Fill in the blanks with the following appropriate words:

fingers	eyes	feel	teeth	many	skin

a. Our body has _____ parts.

b. Sense organs help to _____ the world.

c. Our _____ help us to write.

d. We have _____ inside our mouth.

e. Eyes, ears, nose, tongue and _____ are called sense organs.

f. While reading book, we use our _____.

4. Which parts of your body do you use when you do the following things? Circle the correct parts:

Clap:				
Kick:				
Bite:				
Write:				
Hear:				

5. How many numbers have for the following parts in our body which are given below:

a. toe = _____

b. leg = _____

c. finger = _____

d. nose = _____

e. eye =_____

f. ear = _____

g. hand = _____

h. head = _____

6. Match the body parts with the actions shown in the pictures

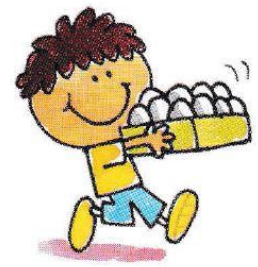

Carrying things

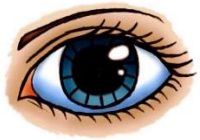

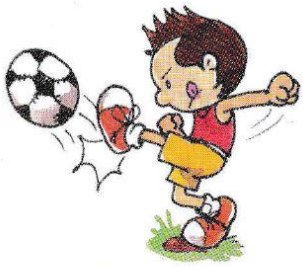

Kicking a football

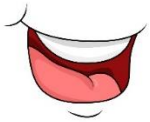

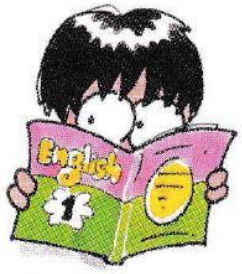

Reading a book

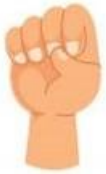

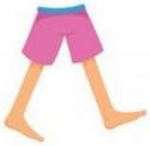

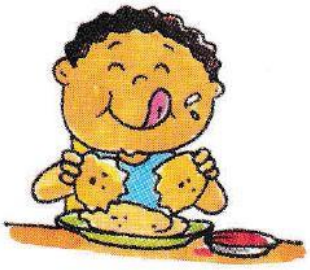

Tasting food

7. Read the following sentences and put a tick (√) mark on the correct option:

a. We can clearly see in the dark. (**True / False**)

b. We feel different objects by touching. (**True / False**)

c. We taste with our hands. (**True / False**)

d. We jump with our legs. (**True / False**)

e. We smell with our nose. (**True / False**)

f. We have 8 senses. (**True / False**)

g. We have 5 sense organs. (**True / False**)

8. In the blanks below the picture, write down which part of the body each child is using. Choose from the words given in the box

ear	nose	eye	skin	tongue

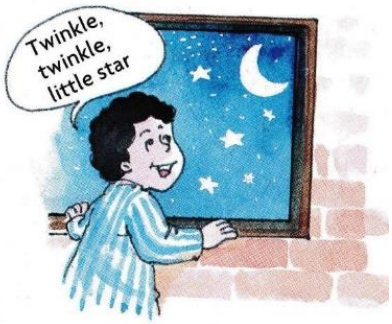

_____

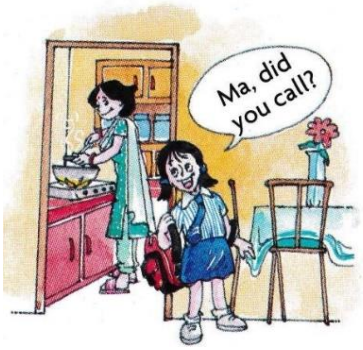

_____

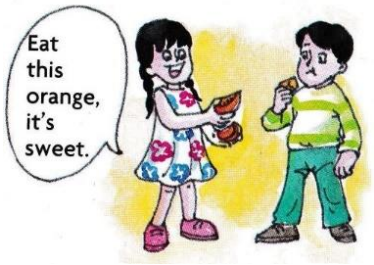

_____

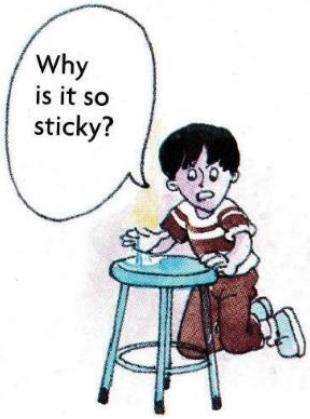

_____

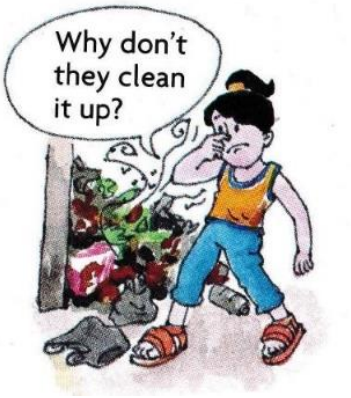

_____

9. Write down the use of the sense organs given below:

a. ears = _____

b. nose = _____

c. skin = _____

d. tongue = _____

10. Match with the correct option

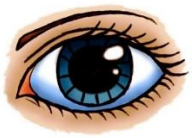			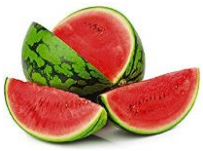
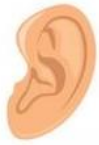			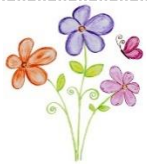
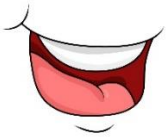			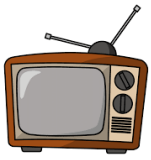
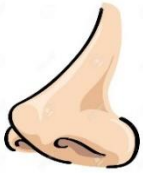			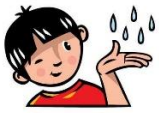
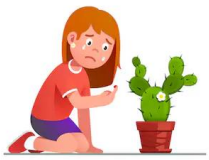			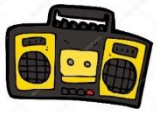

11.

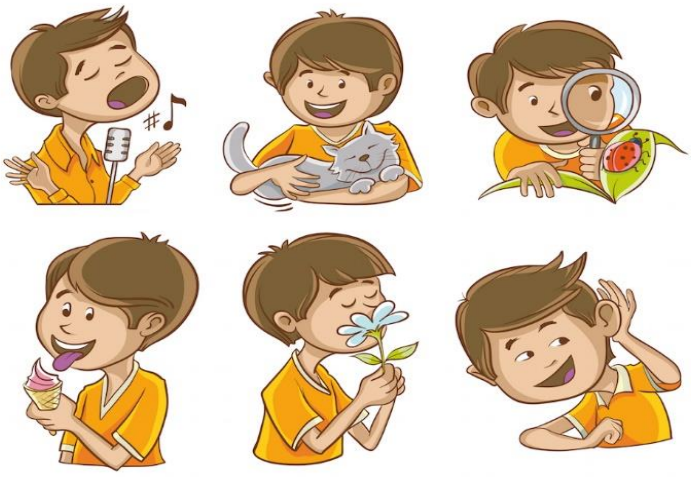

Write down the use of the sense organs in one word with the help of the picture:

a. eye _____ b. nose _____

c. skin _____ d. tongue _____

12.

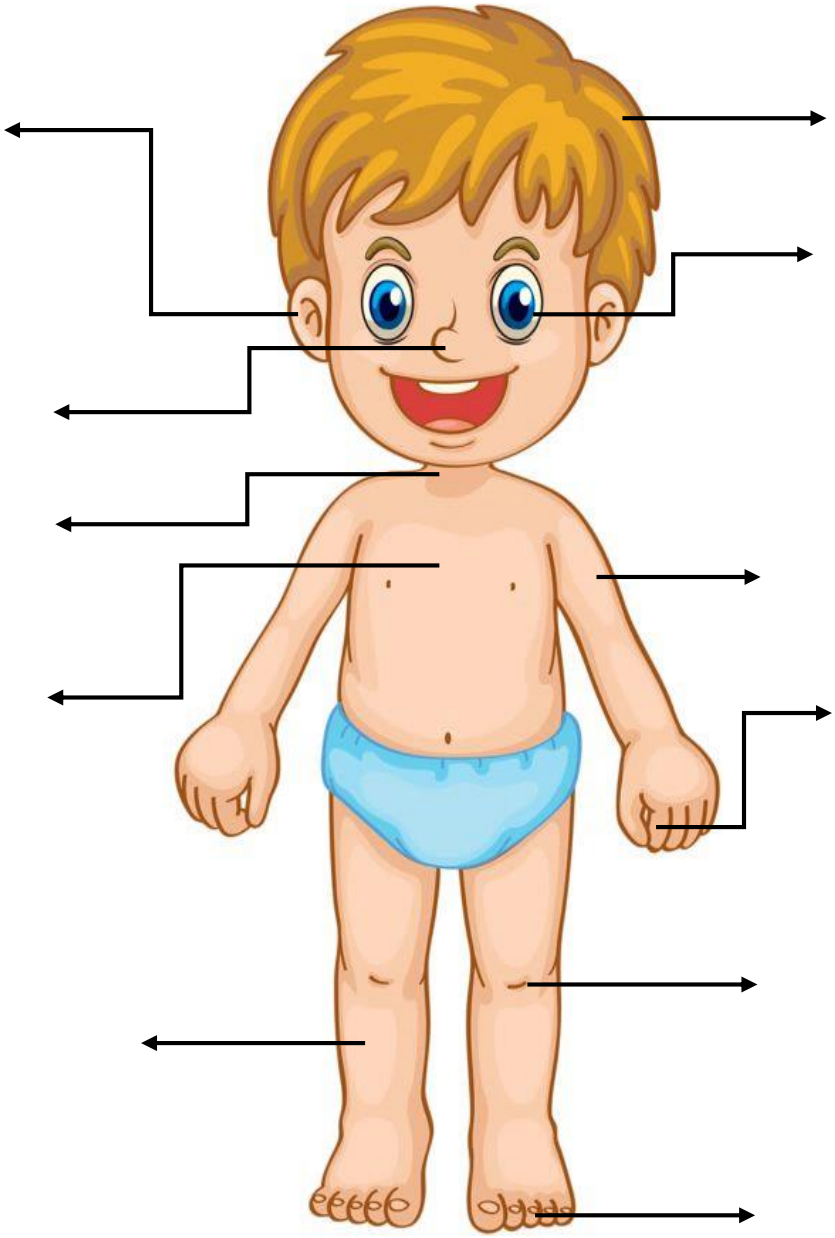

Label the name of the following body parts in the picture from the options which are given in the box:

neck	nose	hair	hand	leg	eye
toe	ear	finger	knee	chest	