Cosmo School

Class-5

Subject- Mathematics,

Chapter- Geometry

Circle

Lecture-2

Q 1: Draw a circle of radius 3 cm. Write characteristics of circle.

Solution:

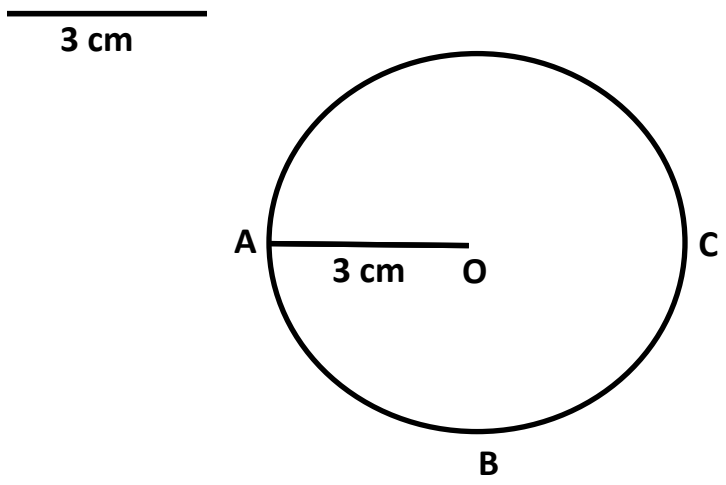

Here, ABC is the circle. OA is the radius and OA = 3 cm.

Characteristics:

1. It is a completely round figure.
2. Each and every point on a circle is equidistance from its centre.
3. Its diameter is 2 times of its radius.

Q 2: Draw a circle of radius 2.5 cm. Write characteristics of circle.

Solution:

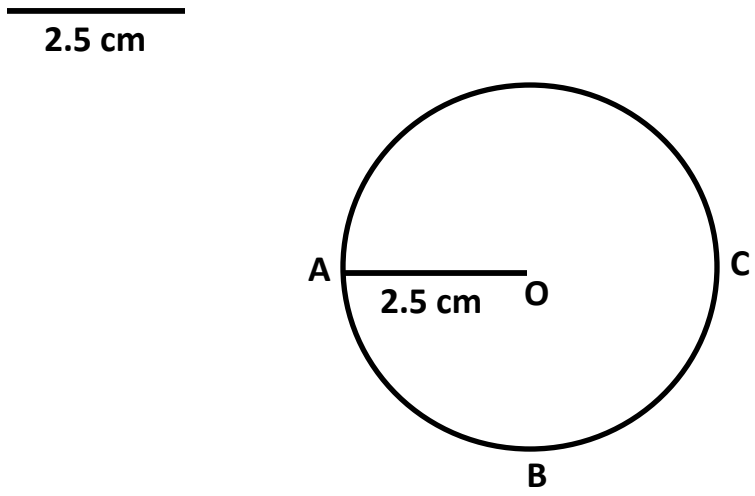

Here, ABC is the circle. OA is the radius and OA = 2.5 cm.

Characteristics:

1. It is a completely round figure.
2. Each and every point on a circle is equidistance from its centre.
3. Its diameter is 2 times of its radius.

Q 3: Define circle and Draw a circle whose diameter is 6 cm.

Solution:

Circle: Acircle is a closed curved line in which all the points on the curve are in the same distance from the centre.

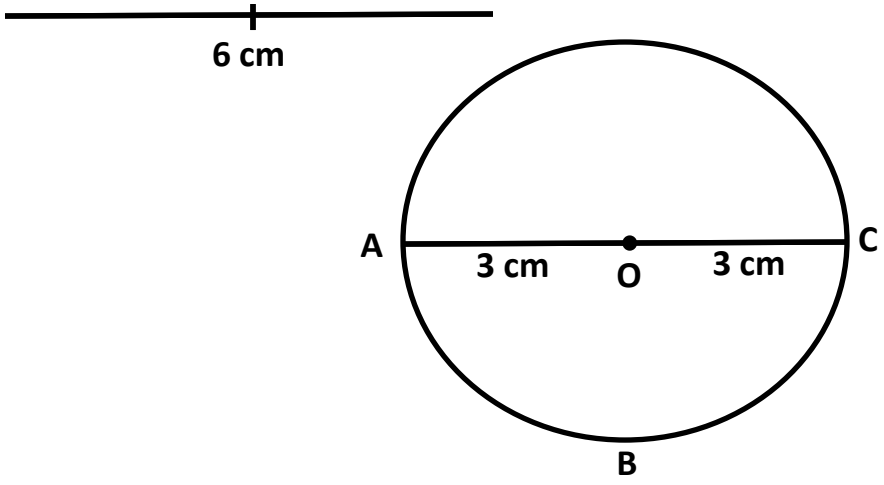

Here, ABC is the circle. AC is the diameter and AC = 6 cm. OA is the radius and OA = 3 cm.

Short question answer:

1. **What is called the chord that passes through the centre of a circle?**

Ans: Diameter.

2. **How many times is diameter of radius?**

Ans: Two times.

3. **What is the largest chord of a circle?**

Ans: Diameter.

4. **If diameter of a circle is 4 cm, what is the radius?**

Ans: 2 cm

Rough

$$\text{Radius} = \frac{1}{2} \times \text{Diameter}$$

$$= (\frac{1}{2} \times 4)\ \text{cm}$$

$$= 2\ \text{cm}$$

5. **If AB and AD are two radius of a circle then how are they?**

Ans: Equal.

6. **The radius of a circle is 2.5 cm. What is the diameter?**

Ans: 5 cm.

Rough

Diameter = 2 × Radius

= (2 × 2.5) cm

= 5 cm

7. **The radius of a circle is 3 cm. What is the diameter?**

Ans: 6 cm.

8. **What is the relationship between radius and diameter of a circle?**

Ans: Diameter = 2 × Radius

OR

Radius = $\frac{1}{2}$ × Diameter

9. **Arc is the part of what?**

Ans: Circumference.

10. **What is circumference?**

Ans: A curved line that bound a circle is called circumference.

Exercise (Do yourself)

1. Draw a circle of radius 3.5 cm. Write characteristics of circle.
2. Draw a circle whose diameter is 7 cm.
3. Define: circle, circumference, arc, radius, chord, diameter.