Cosmo School

Revision worksheet

Class: Three **Subject: Mathematics**

Chapter: Number

Answer to the question number. 1

1) 58
2) 86
3) 390
4) 900
5) 901
6) 399
7) 501
8) 699
9) 201
10) 855
11) 501
12) 161
13) 700
14) 477
15) 581
16) 650
17) 476
18) 212
19) 2490
20) 4300
21) 1058
22) 2086
23) 3390
24) 4900
25) 5909
26) 6399
27) 7501
28) 3501
29) 5161
30) 9700
31) 8477
32) 3581
33) 33650
34) 55475

Answer to the question number. 2

a. 8 → 8 ones =8

Eight

b. 4 → 4 ones =4

Four

c. 7 → 7 ones =7

Seven

d. 3 4

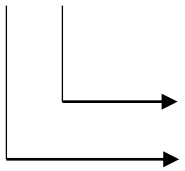

4 ones = 4

3 tens= 30

Thirty-four

e. 7 6

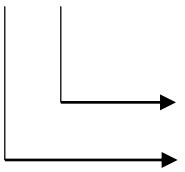

6 ones = 6

7 tens= 70

Seventy-six

f. 8 4

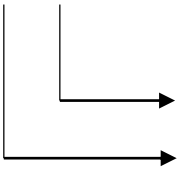

4 ones = 4

8 tens= 80

Eighty-four

g. 2 3

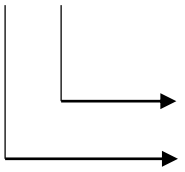

3 ones = 3

2 tens= 20

Twenty-three

h. 1 1

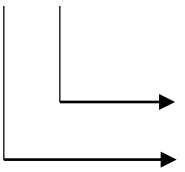

1 ones = 1

1 tens= 10

Eleven

i. 9 0

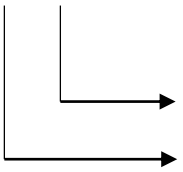

0 ones = 0

9 tens= 90

Ninety

j. 4 5

5 ones = 5
4tens= 40

Forty-five

k. 5 2

2 ones = 2
5 tens= 50

Fifty-two

l. 6 7 6 9 9

9 ones = 9
9 tens= 90
6 hundreds = 600
7 thousands= 7000
6 ajuts = 60000

Sixty-seven thousand six hundred ninety-nine

m. 9 0 6 7 8

8 ones = 8
7 tens= 70
6 hundreds = 600
0 thousands= 0000
9 ajuts = 90000

Ninety thousand six hundred seventy-eight.

n. 6 7 8 9 0

0 ones = 0
9 tens= 90
8 hundreds = 800
7 thousands= 7000
6 ajuts= 60000

Six-seven thousand eight hundred ninety.

DO YOURSELFVS 'O' TO 'SS'

Answer to the question number -3

a. 328, 330

b. 999 ,1001

c. 6665,6667

d. 998,1000

e. 869, 871

Answer to the question number. 4

a.

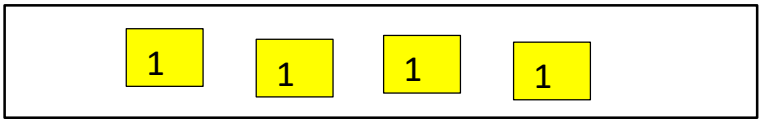

1. How many groups of ones are there in the picture above?
   Answer: 4
2. What is the number?
   Answer: 4 (ADD TOLAL AMMOUNT TO FIND THE NUMBER)

b.

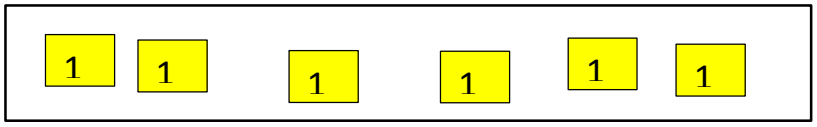

1. How many groups of ones are there in the picture above?
   Answer:6
2. What is the number?
   Answer:6

c.

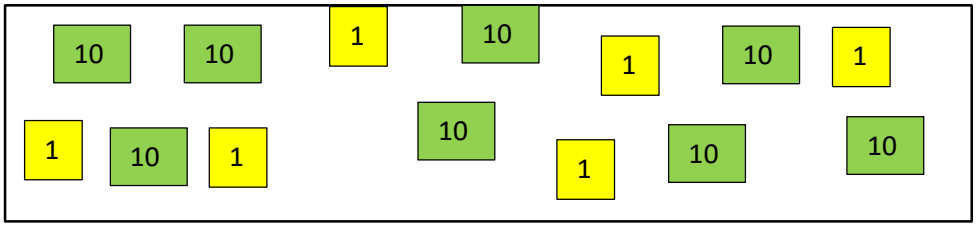

1. How many groups of 1 are there in the picture above?
   Answer:6
2. How many groups of 10 are there in the picture above?

Answer:8

3. What is the number?
   Answer:86

d.

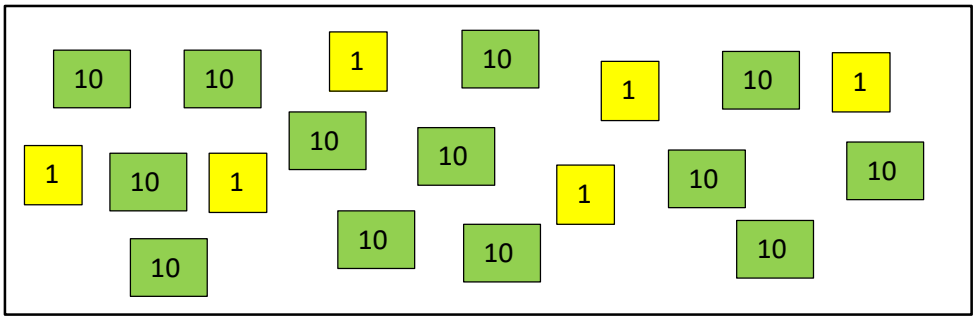

1. How many groups of 1are there in the picture above?
   Answer:6
2. How many groups of 10 are there in the picture above?
   Answer:13
3. What is the number?
4. Answer:136

e.

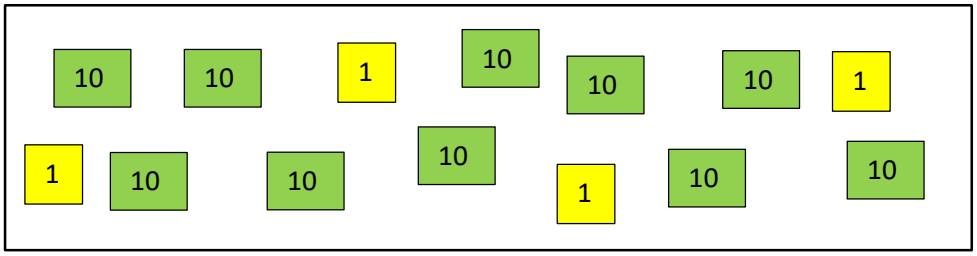

1. How many groups of 1are there in the picture above?
   Answer: 4
2. How many groups of 10 are there in the picture above?
   Answer: 10
3. What is the number?
   Answer: 104

f.

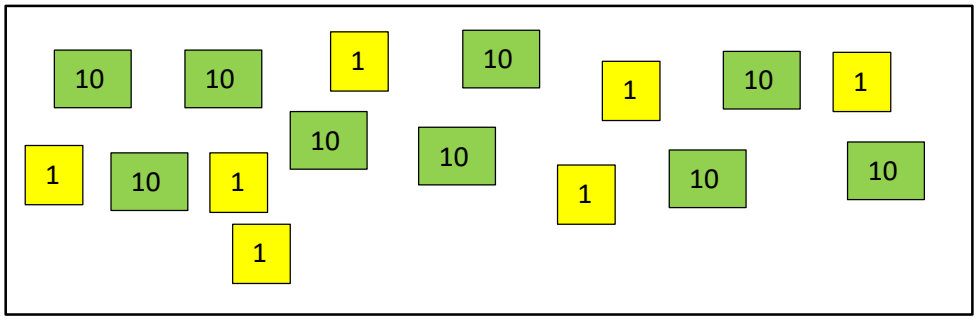

1. How many groups of 1are there in the picture above?
   Answer:7
2. How many groups of 10 are there in the picture above?
   Answer:9
3. What is the number?
   Answer:97

g.

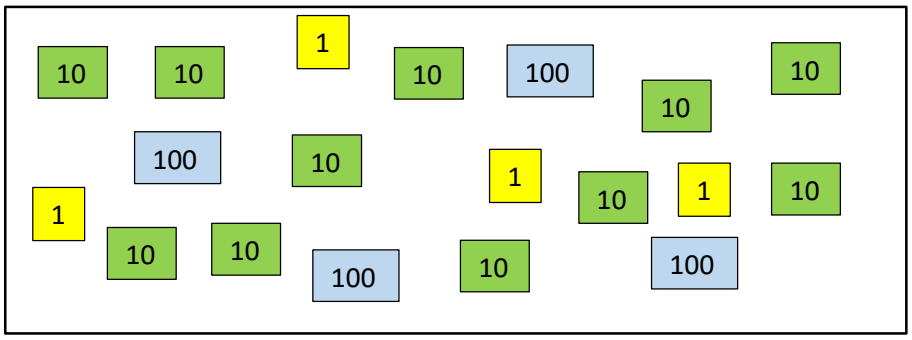

1. How many groups of 1are there in the picture above?
   Answer:4
2. How many groups of 10 are there in the picture above?
   Answer:11
3. How many groups of 100 are there in the picture above?
   Answer:4
4. What is the number?
   Answer:514

h.

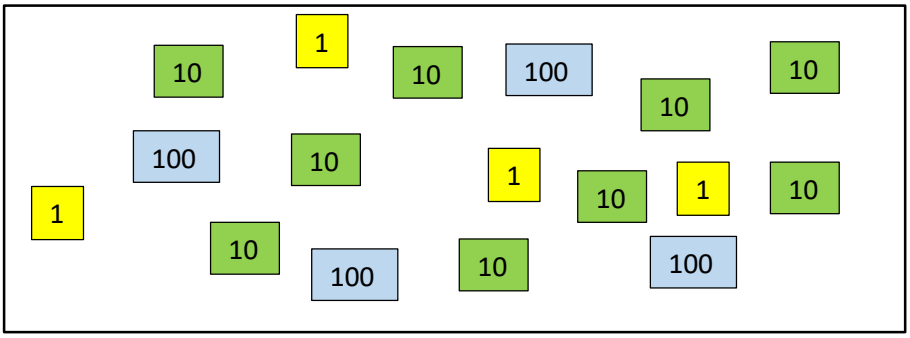

1. How many groups of 1are there in the picture above?
   Answer:4
2. How many groups of 10 are there in the picture above?
   Answer:9
3. How many groups of 100 are there in the picture above?
   Answer:4
4. What is the number?
   Answer:494

i

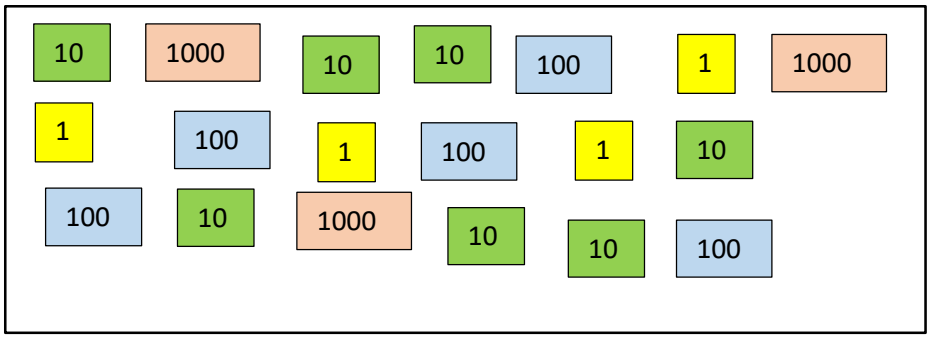

1. How many groups of 1are there in the picture above?
   Answer:4
2. How many groups of 10 are there in the picture above?
   Answer:7
3. How many groups of 100 are there in the picture above?
   Answer:5
4. How many groups of 1000 are there in the picture above?
   Answer:3
5. What is the number?
   Answer:3574

Answer to the question number. 5

:

Numbers	Ascending order	Descending order
a. 299,309,480,397	299 <309< 397 <480	480> 397> 309> 299
b. 609,766,635,402	402< 609< 635<766	766> 635 >609> 402
c. 611,689,690,609	609 <611 <689< 690	690 > 689 >611 >609
d. 1000, 809, 888, 1088	809< 888 <1000< 1088	1088 >1000 > 888 > 809

Answer to the question number. 6

Name	Total marks	Ordinal position
Oishi	98	First
Shimu	96	Second
Emon	95	Third
Tapon	92	Fourth
Lucky	90	Fifth
Monir	87	Sixth
Shipu	85	Seventh
Kalpona	84	Eighth
David	82	Ninth
Firoz	80	Tenth
Arif	79	Eleventh
Dipa	76	Twelfth
Rifat	75	Thirteenth
Ruma	69	Fourteenth
Munira	65	Fifteenth
Mitu	63	sixteenth
Nishat	60	seventeenth
Happy	58	Eighteenth
Siam	56	Nineteenth
Mitali	55	Twentieth