Cosmo School

Demo Exam-2020

Prep-II

Subject: Math

Name : _____

Section : _____

1. Pre number concept:

(a)

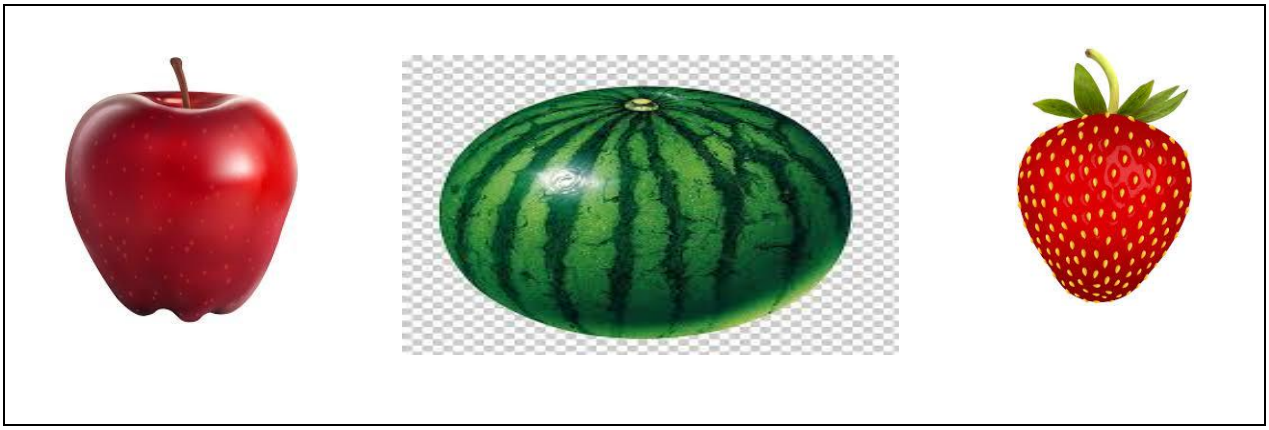

Circle the medium object:

(b)

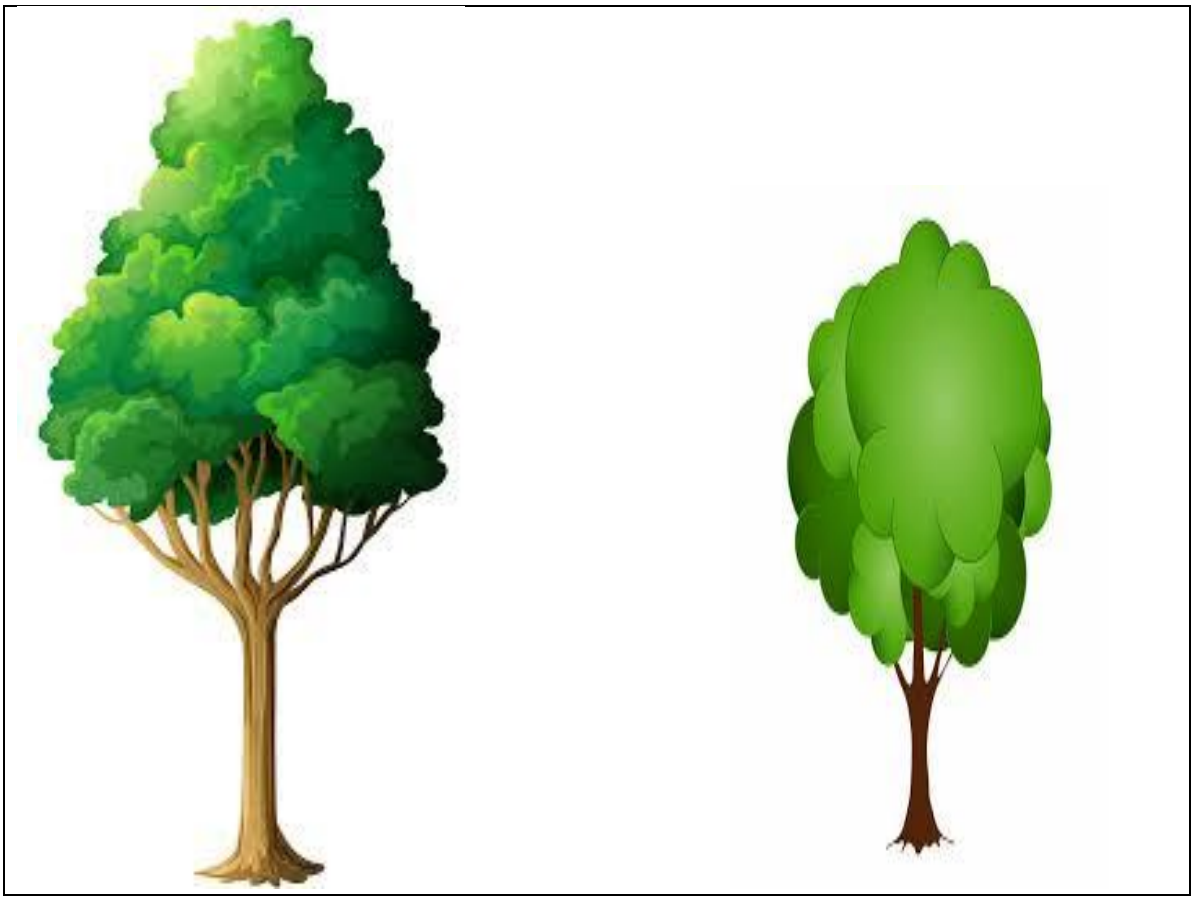

Put a tick on the tall object:

(c)

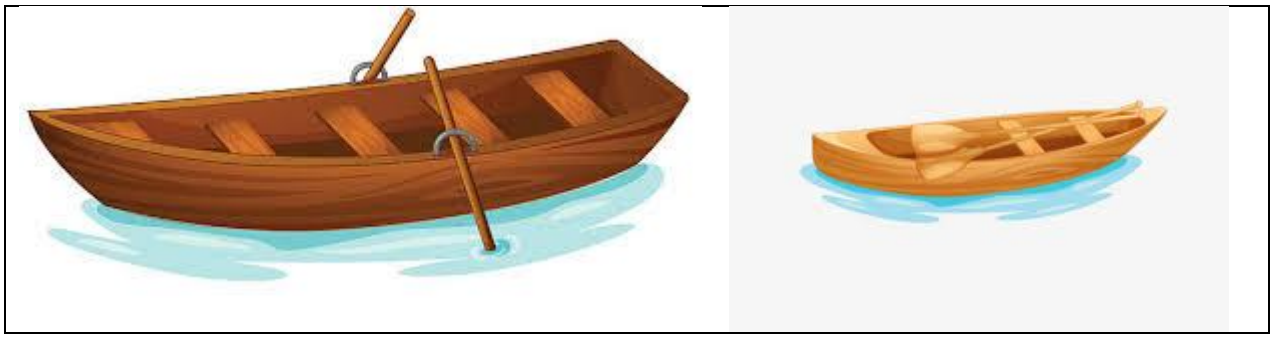

Put a tick on the long object:

(d)

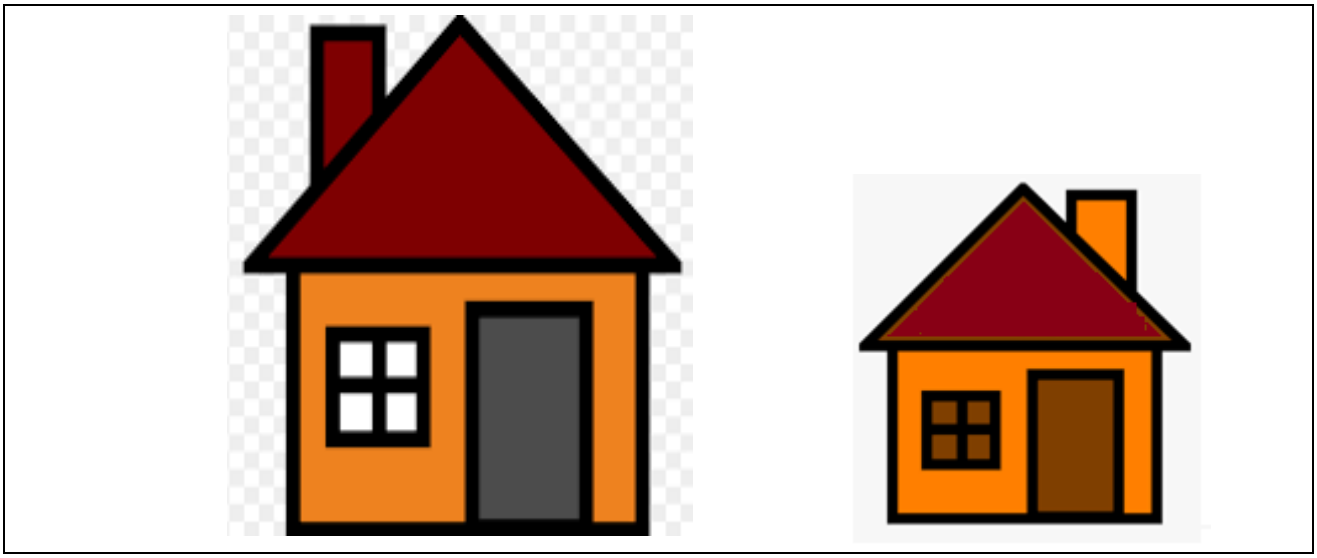

Circle the big object:

(e)

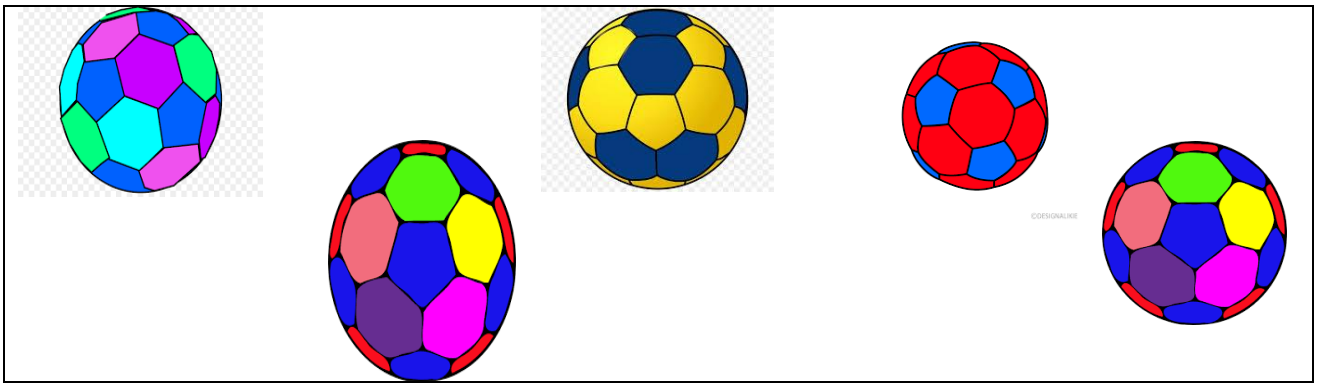

Draw line to join same size object:

2. Write down the numbers 51-60 in the given boxes:

3. Write down the missing numbers in the given boxes:

21	22	23		25	26	27	28	29	
31		33	34	35	36		38		40

4.

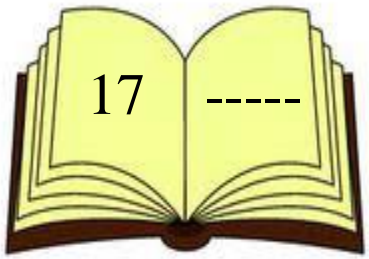

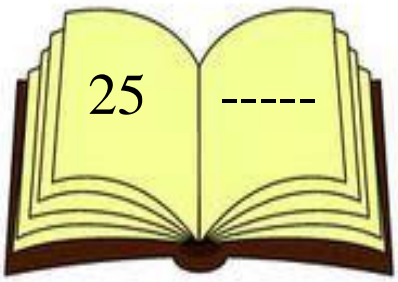

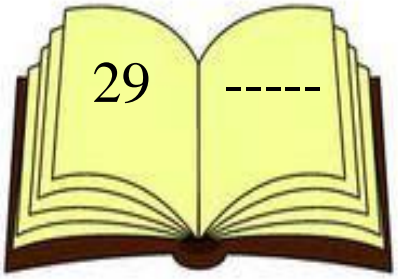

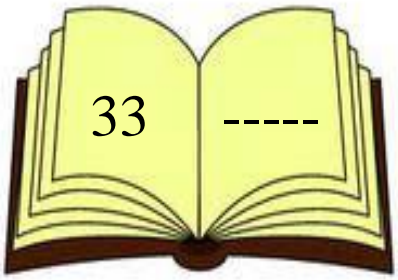

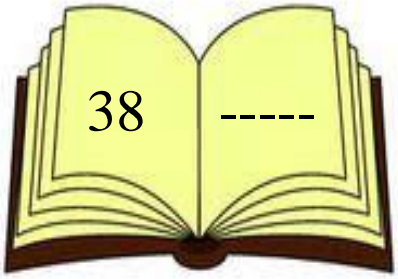

Write down the after numbers which are given below:

5. Put <, >, =in the given boxes as required:

1 8 ,7 4 , 12 12,6 16,13 19

6. Write down the number in ascending order which are given below:

3	10	**6**	**7**	**1**

7. নিচেপ্রদত্তখালিঘরেসংখ্যালিখ (৩১-৪০)ঃ

8. শূণ্য স্থানপূরণ করঃ

২১	২২		২৪	২৫	২৬		২৮	
৩০		৩২	৩৩	৩৪		৩৬	৩৭	৩৮

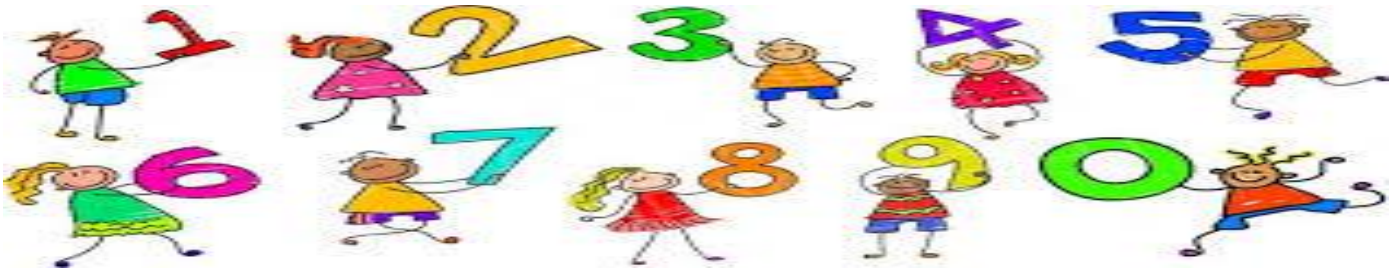

9.

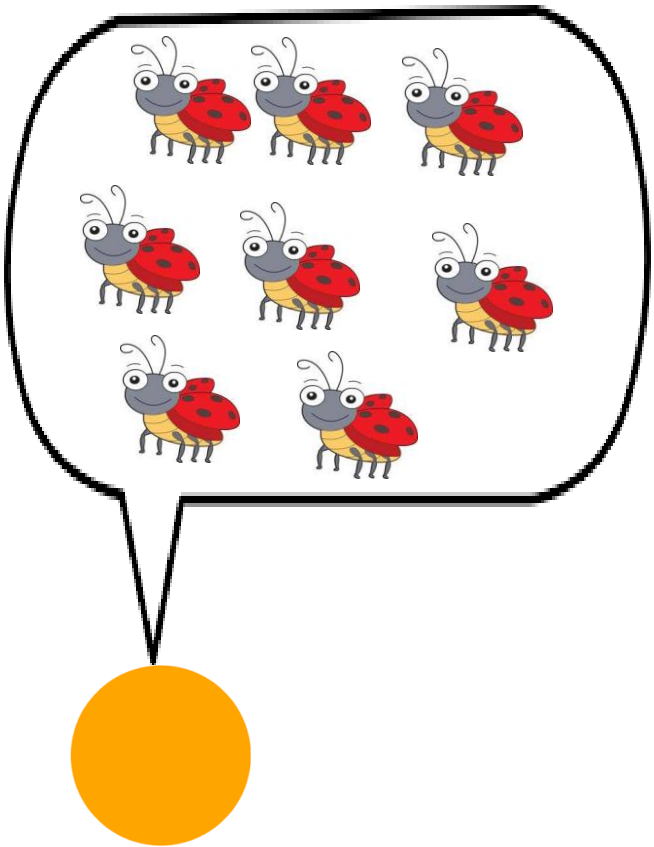

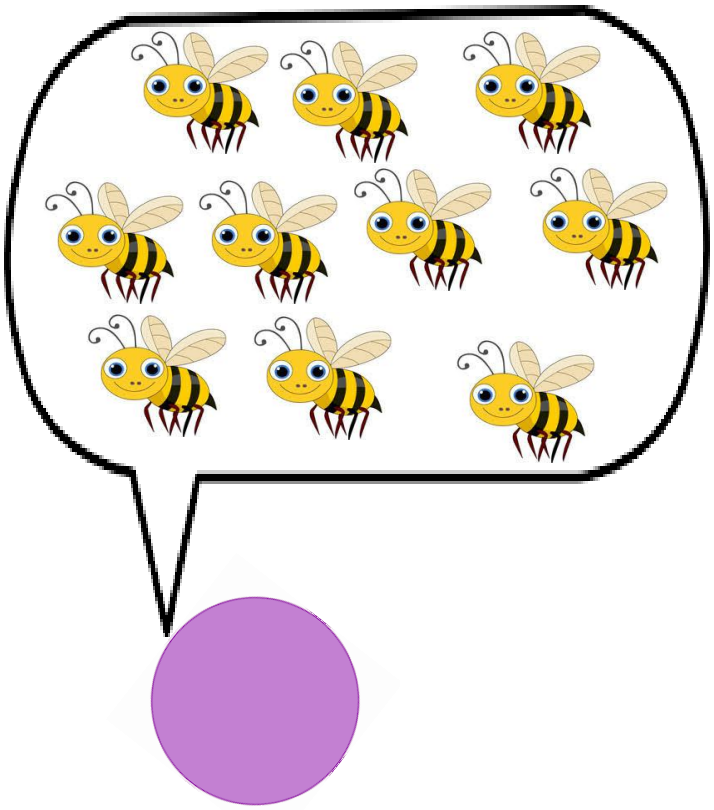

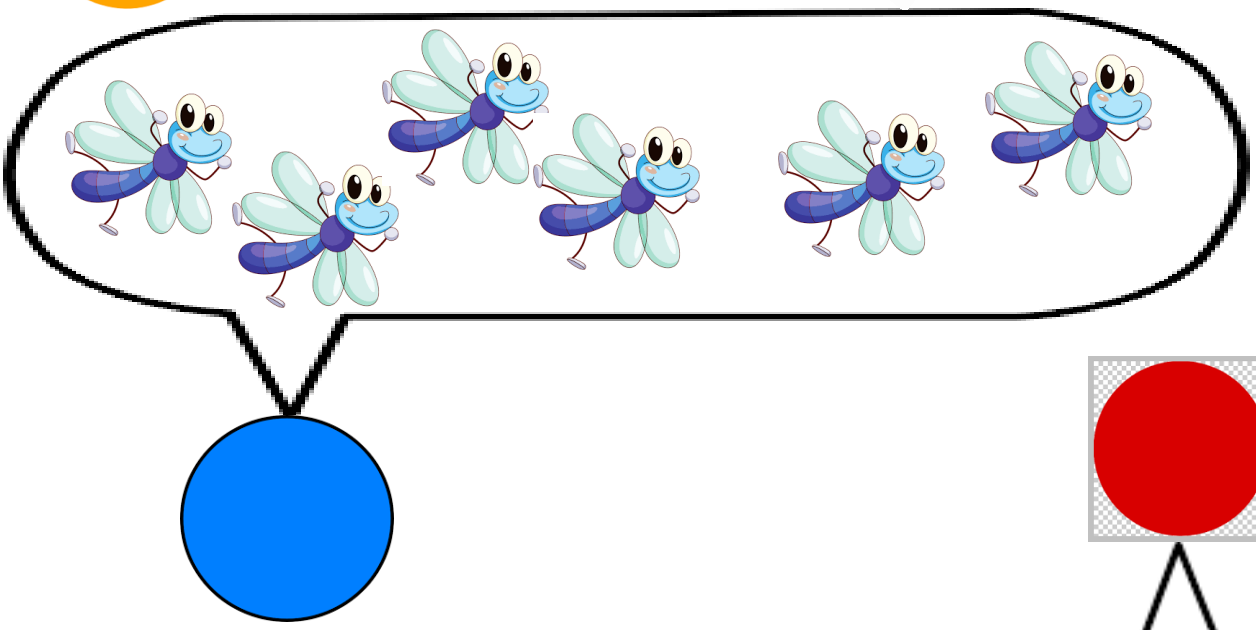

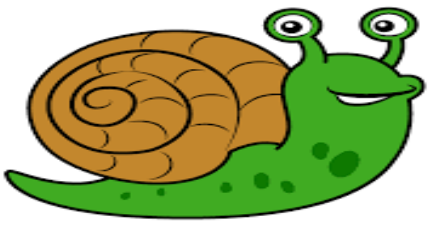

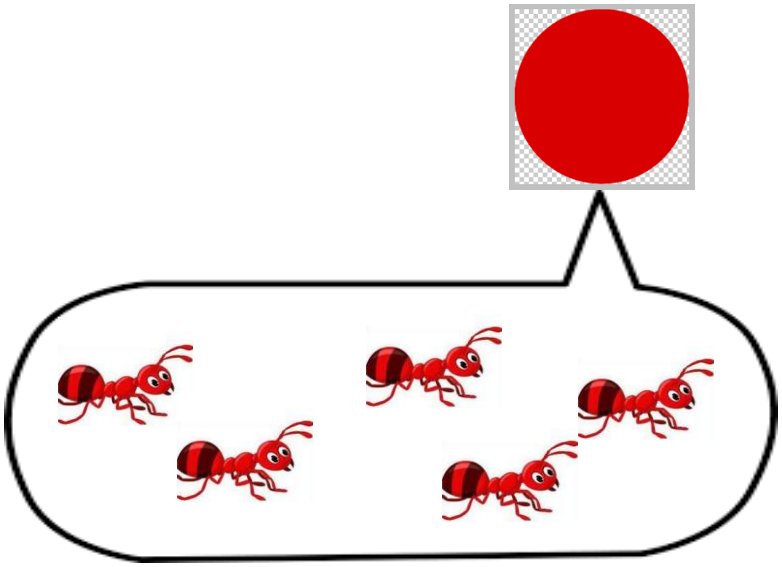

Count the picture and write down the number in the given circls :

©DESIGNALIKE

10.

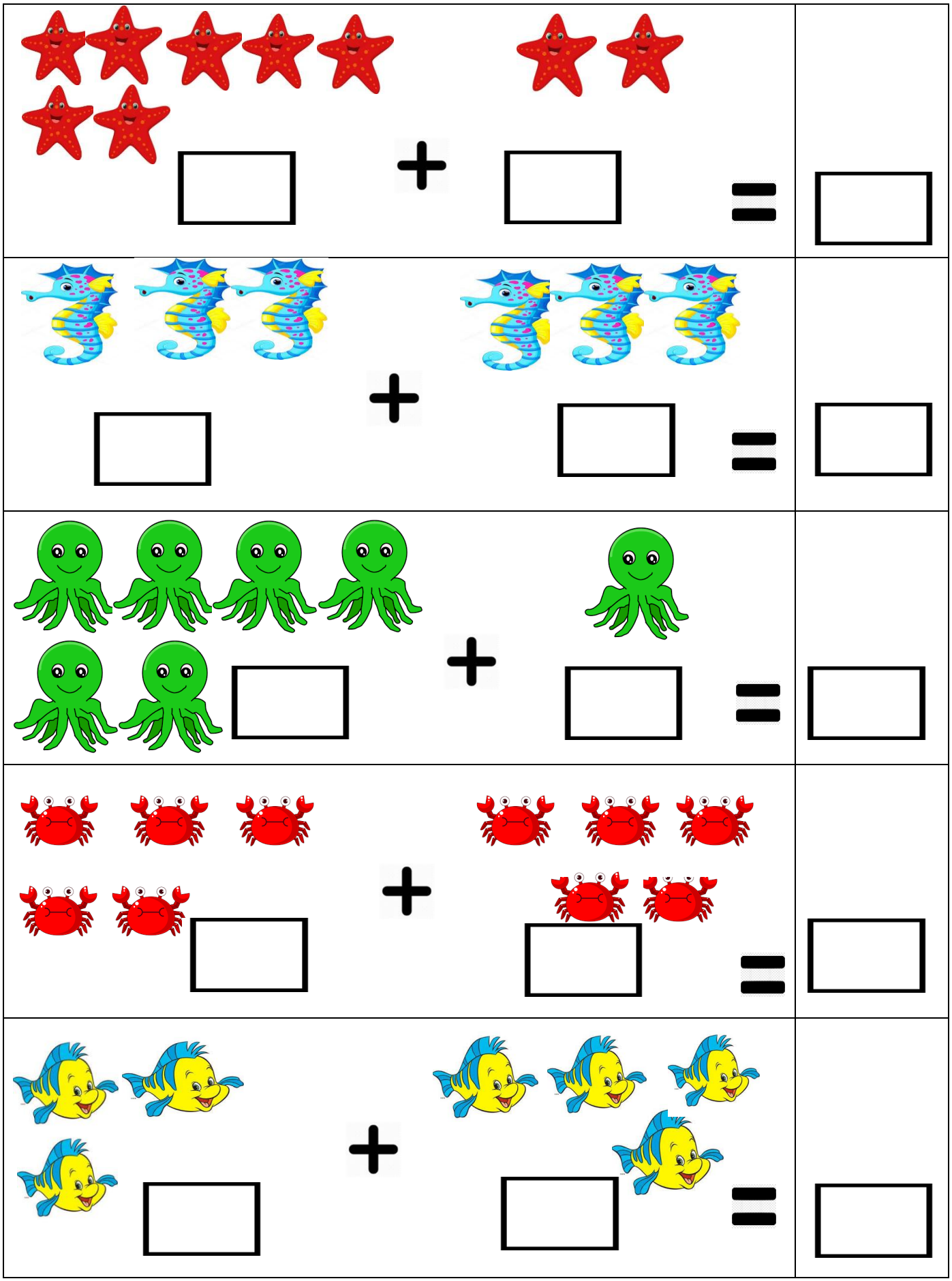

Count the picture and write down the number in the given boxes and do addition: