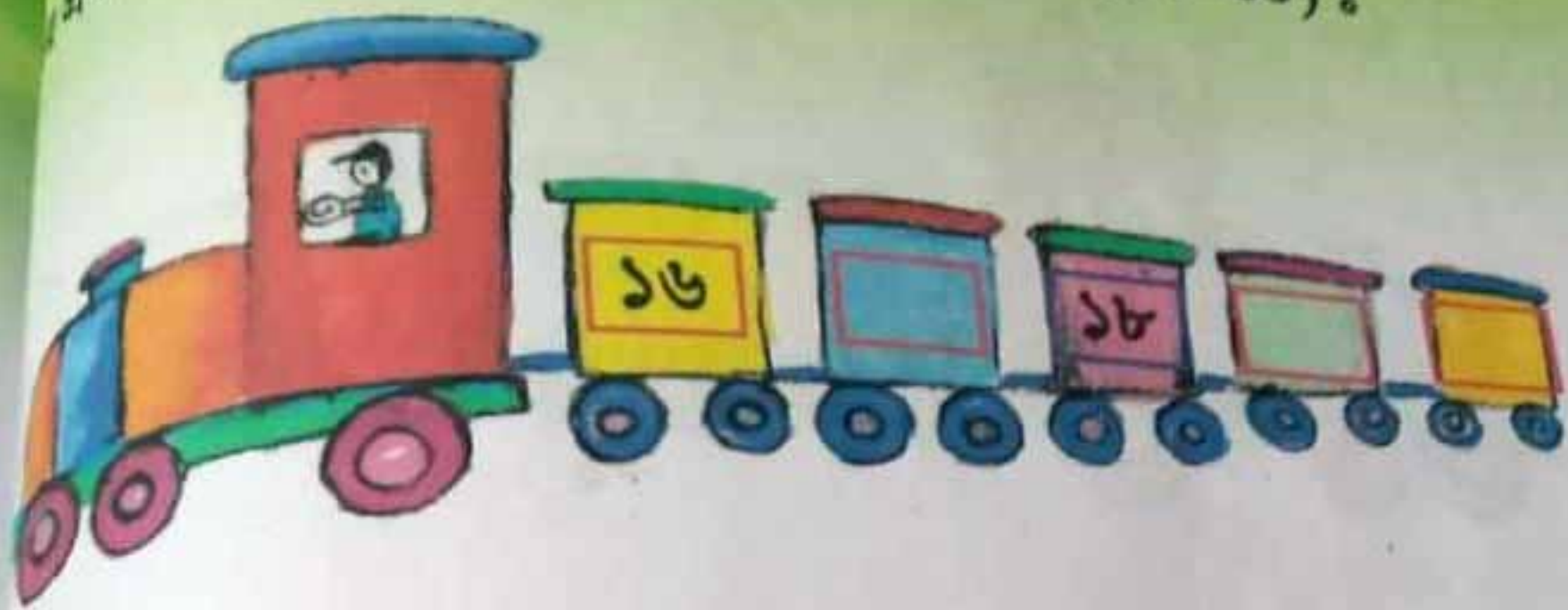

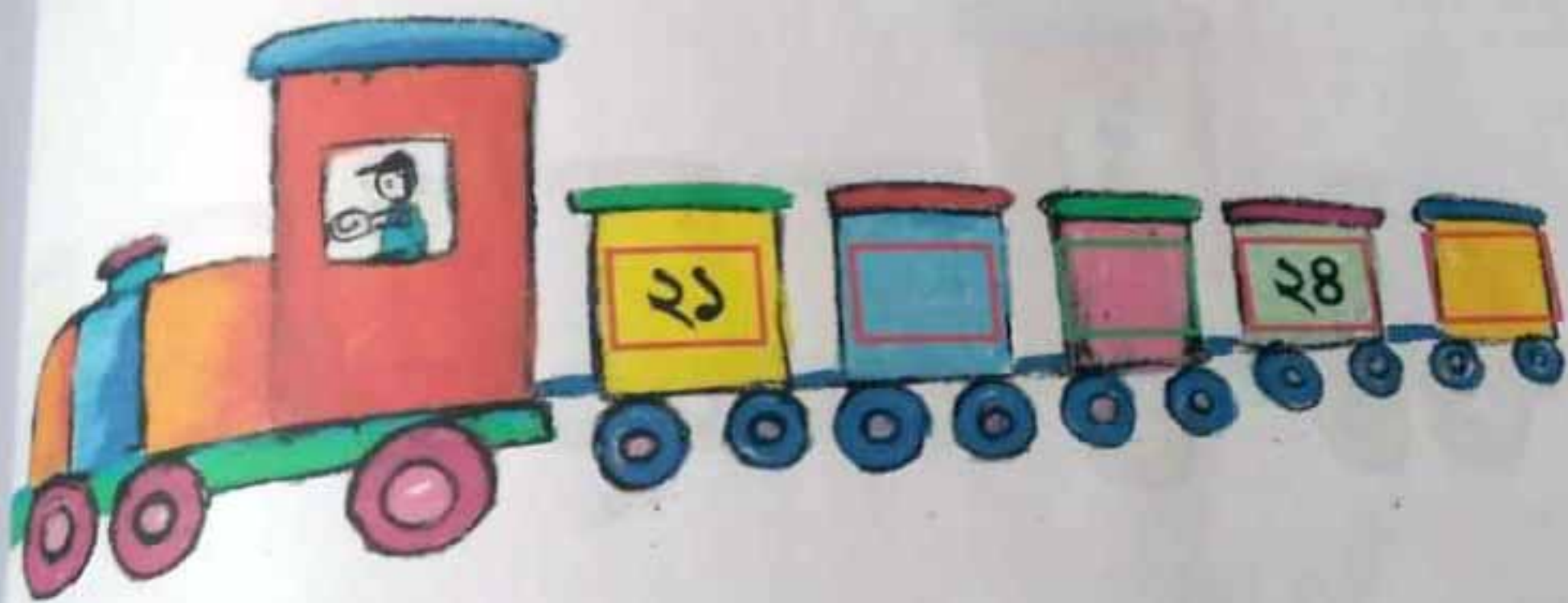

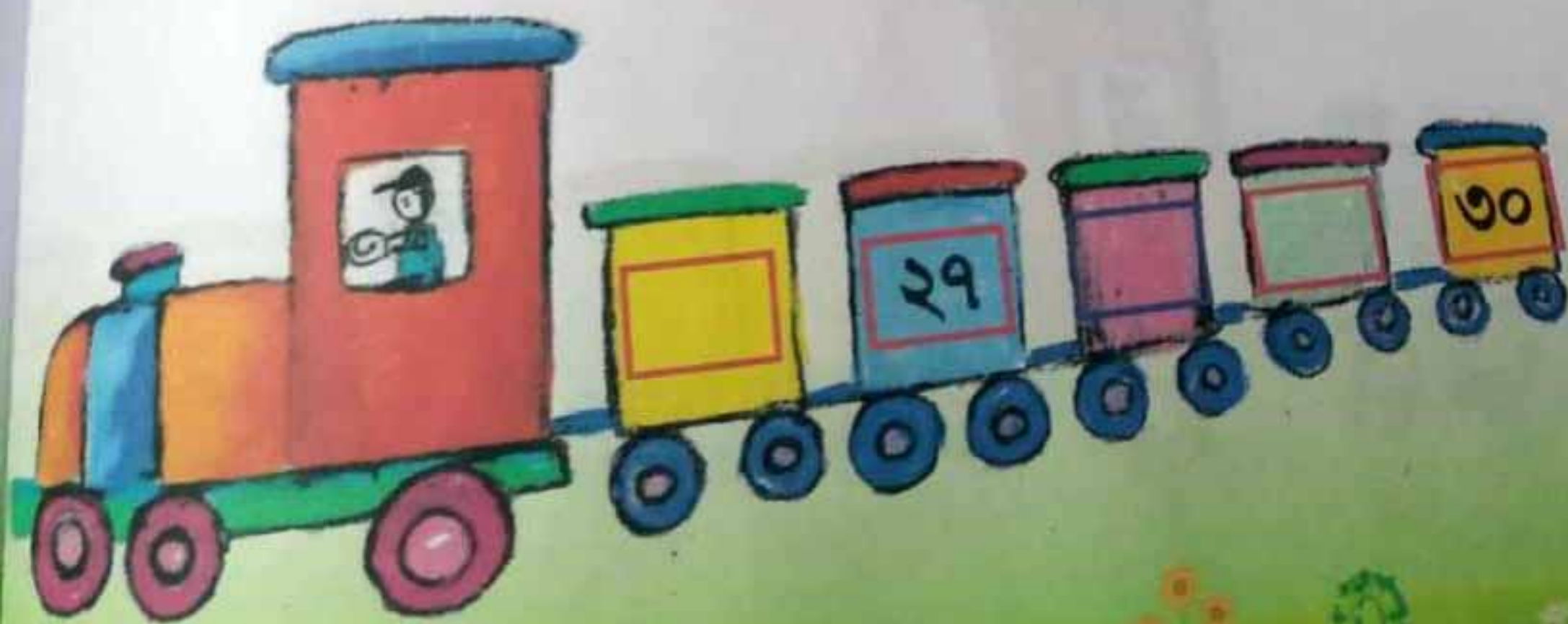

প্রদত্ত খালি ঘরে ক্রমানুসারে শূন্যস্থান পূরণ কর (১৬-৩০) ঃ

শূন্যস্থান পূরণ কর ঃ (১-৫০)

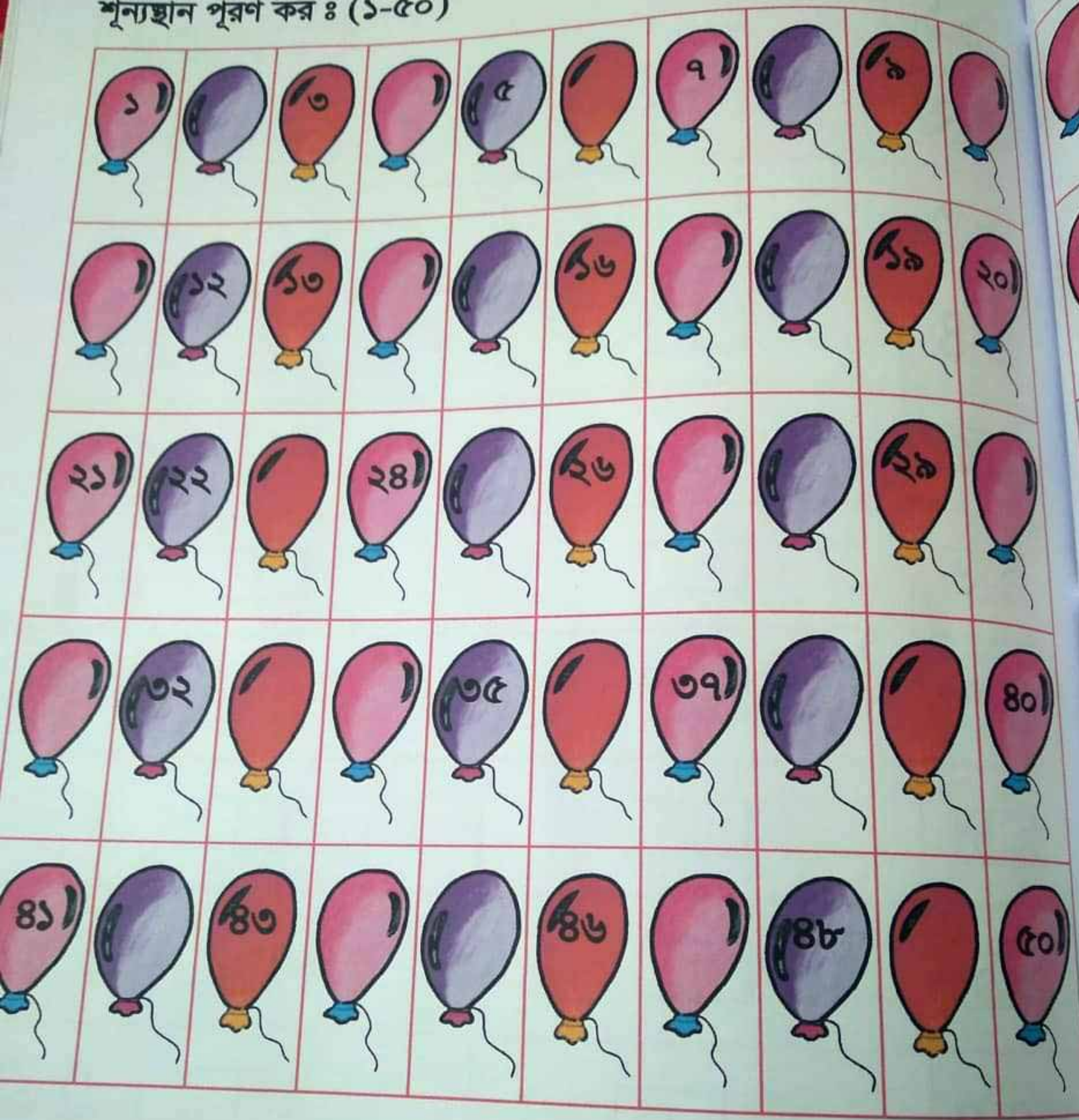

Write down numbers as required

After		Before		Between		
2			3	3		5
9			7	7		9
15			12	13		15
19			17	18		20
24			26	22		24
28			29	26		28
37			36	31		33
39			38	35		37
44			42	42		44
48			50	48		50

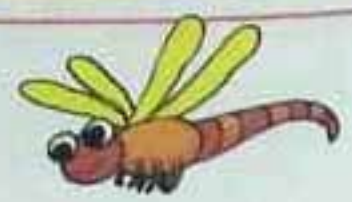

1 + + 0 =

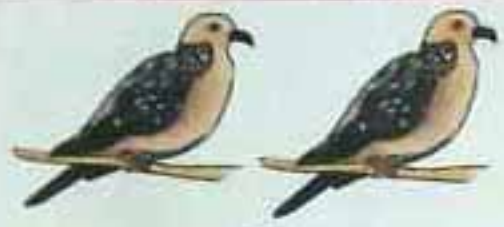

2 + + 0 =

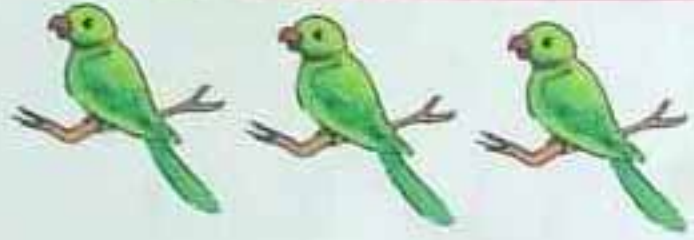

3 + + 0 =

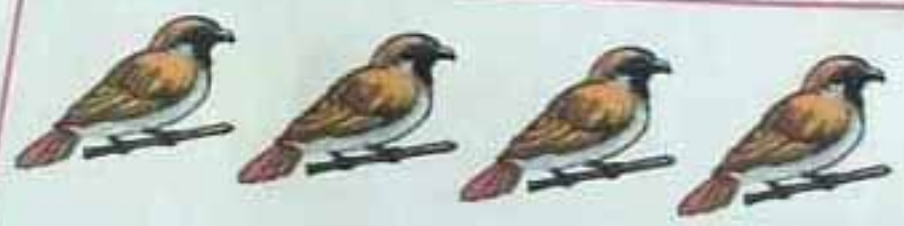

4 + + 0 =

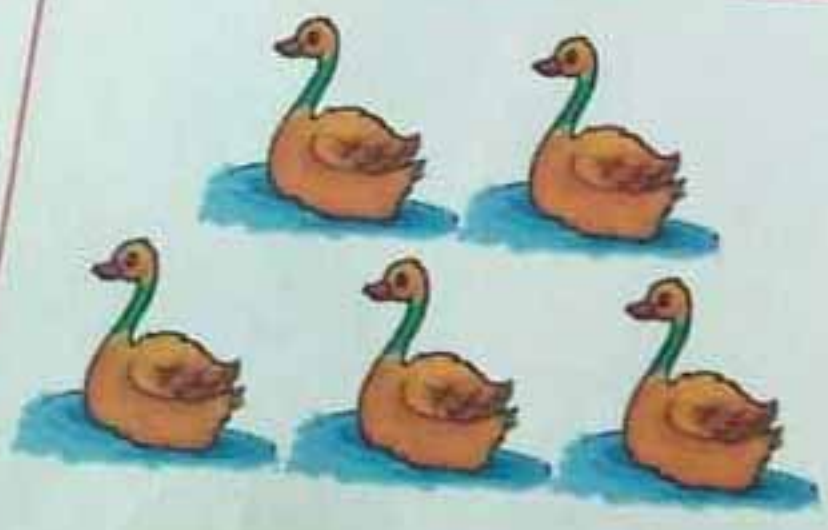

5 + + 0 =

Counting

Count and Write numbers in the given boxes:

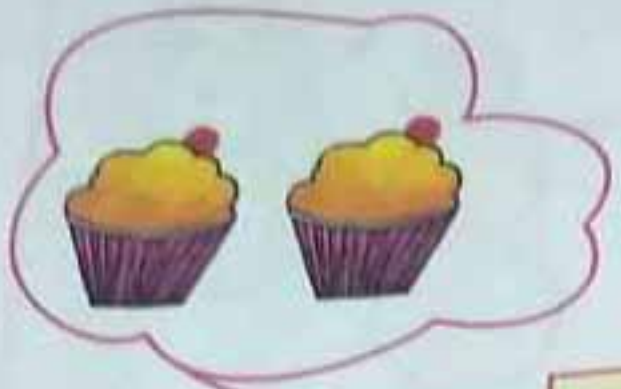

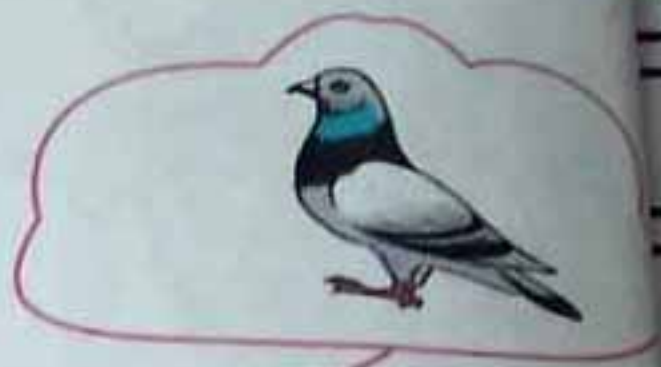

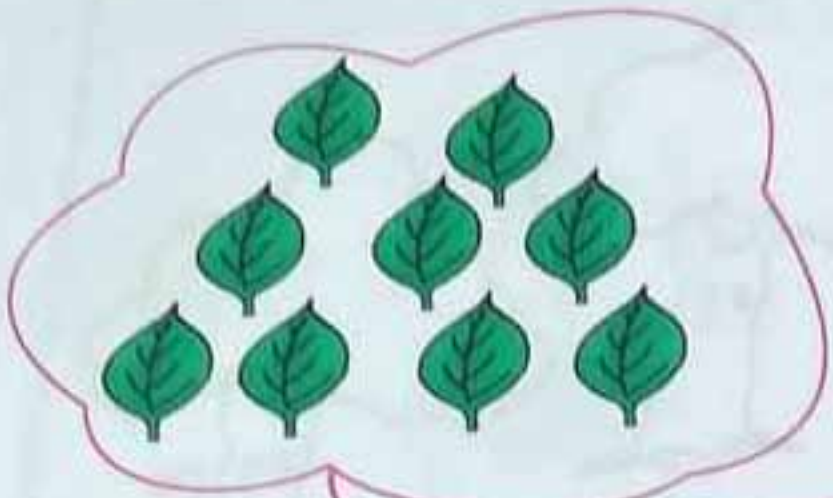

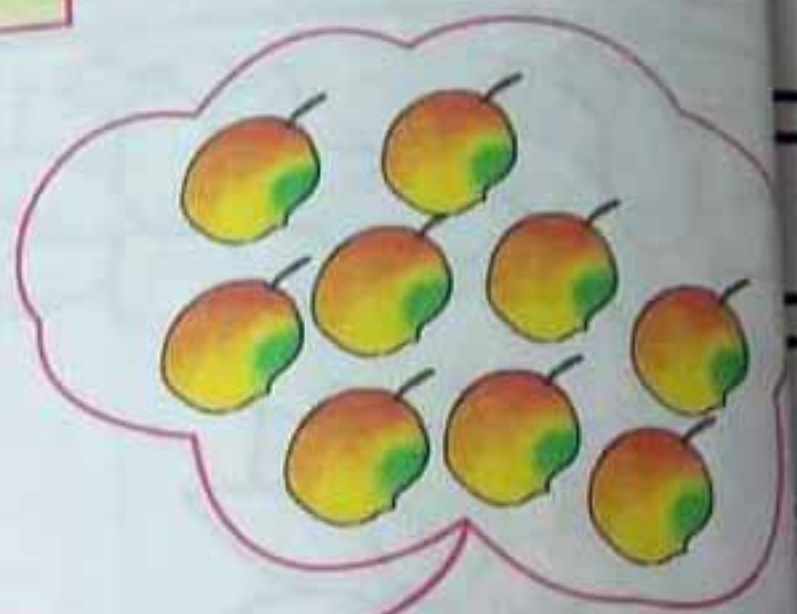

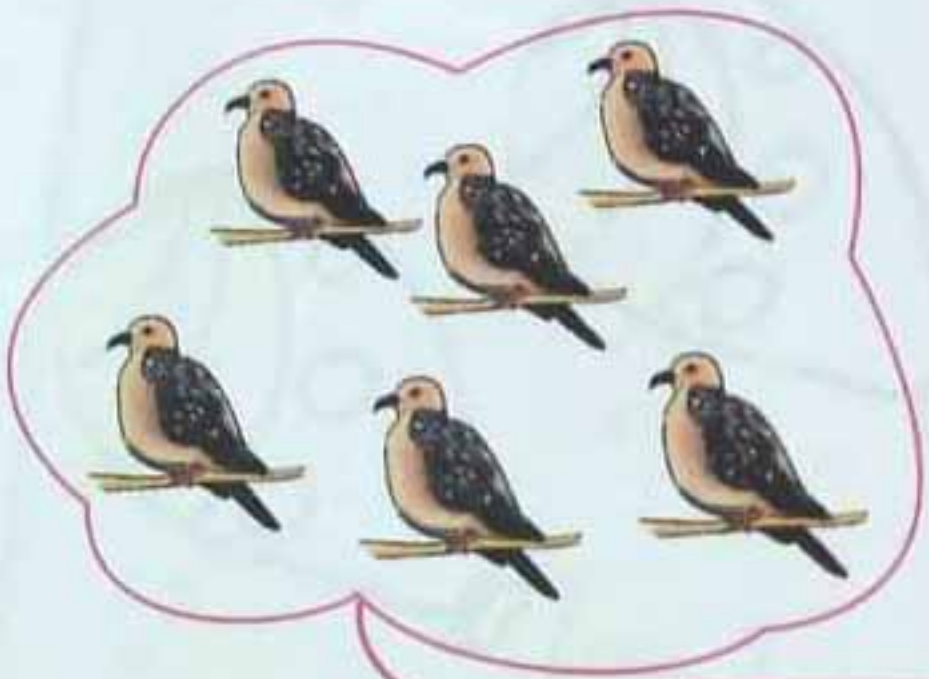

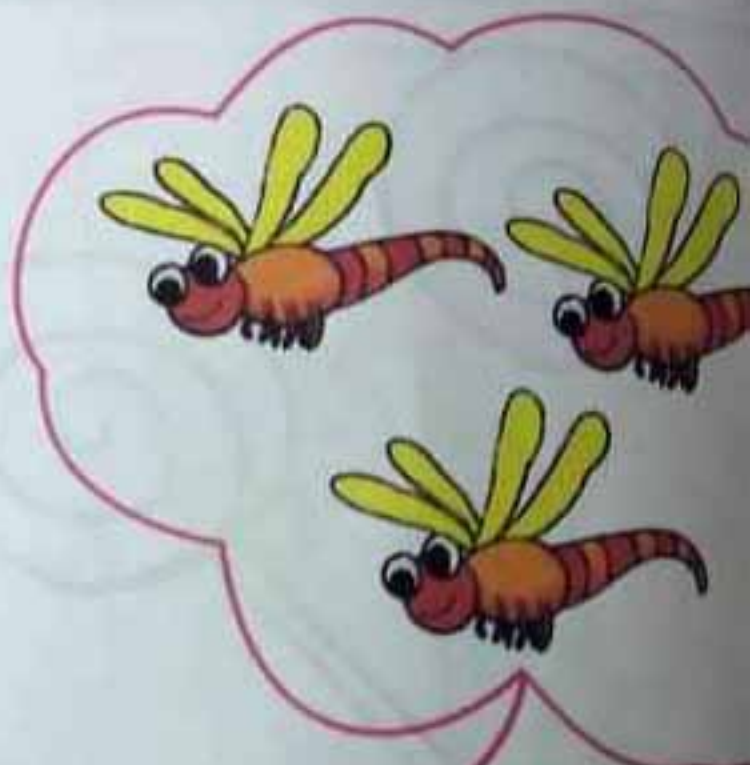

Greater than > / Less than </ equal to =

Fill in the box ☐ with > or < or =

C.W. 19.02.2020

2	☐	8	12	<	16
1	☐	3	15	>	11
6	☐	2	13	=	13
6	☐	7	18	>	12
5	☐	5	20	>	19
0	☐	10	17	>	9
3	☐	6	10	<	20
9	☐	4	15	>	8

19.02.2020

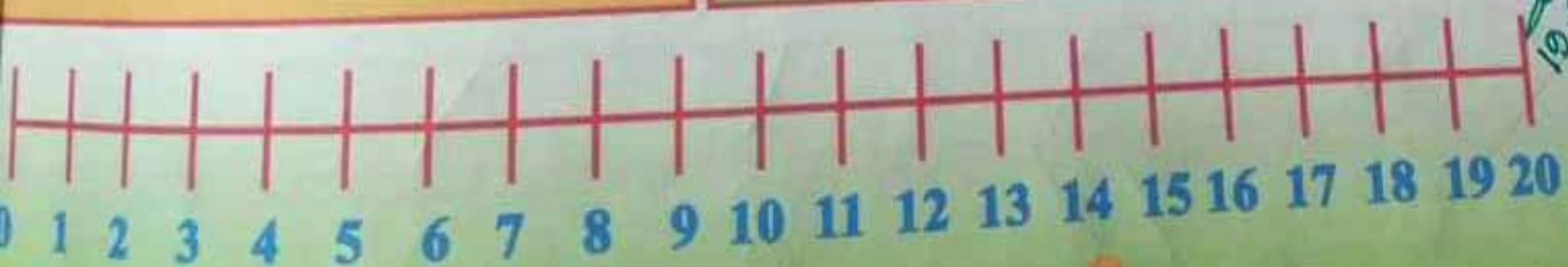

Write down the missing numbers in the blank balls (1-50)

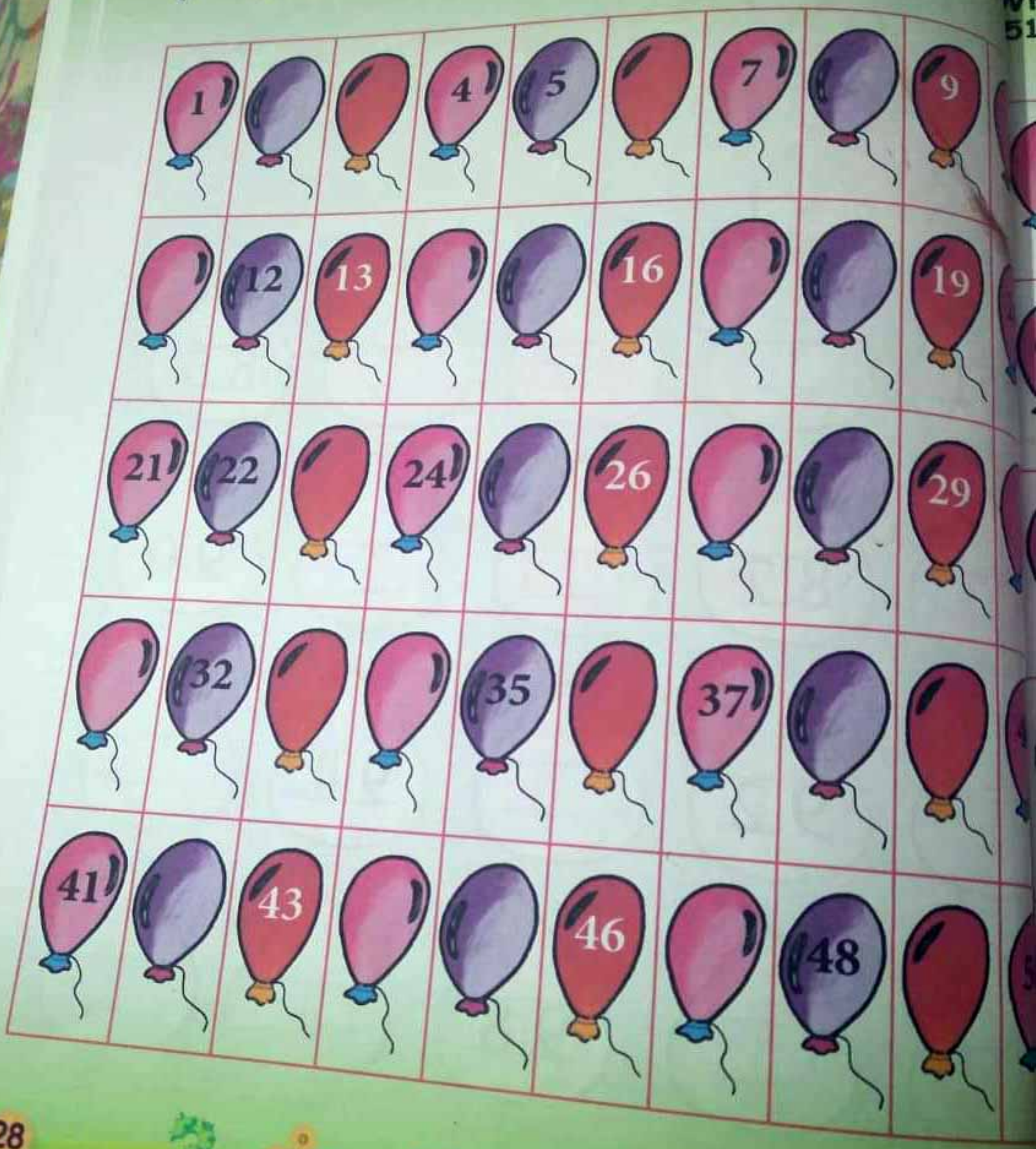

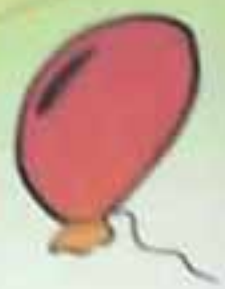
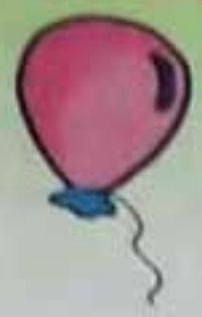

1 + 1 =

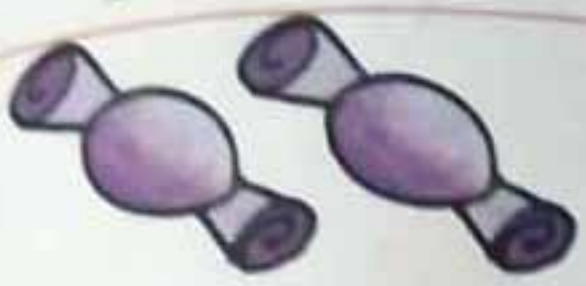
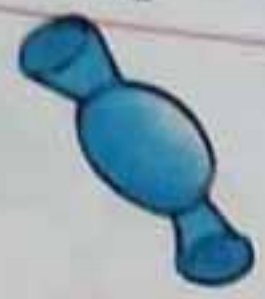

2 + 1 =

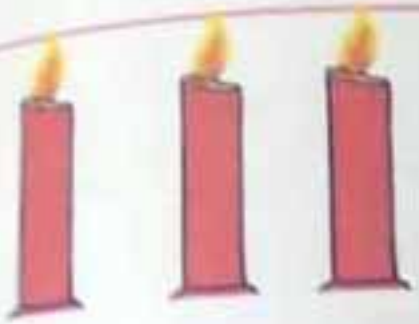
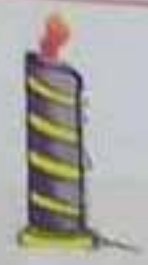

3 + 1 =

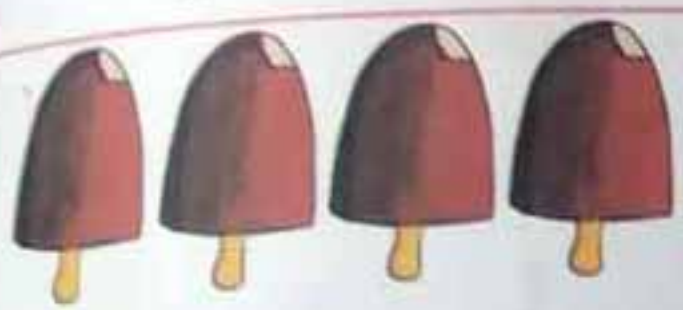
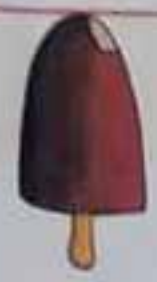

4 + 1 =

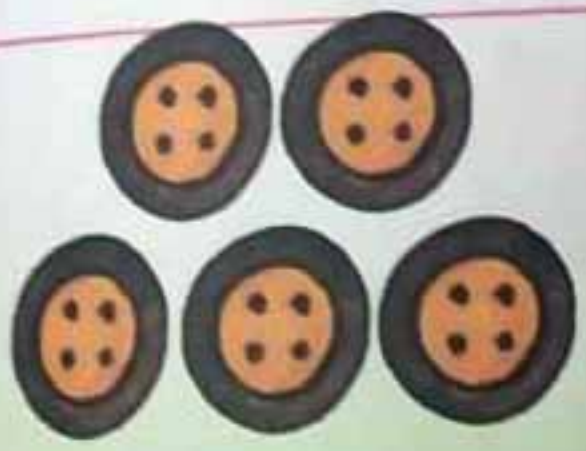
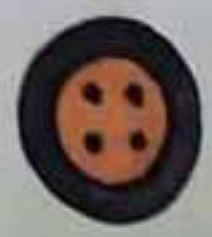

5 + 1 =

Join the dots in order and colour the pictures formed

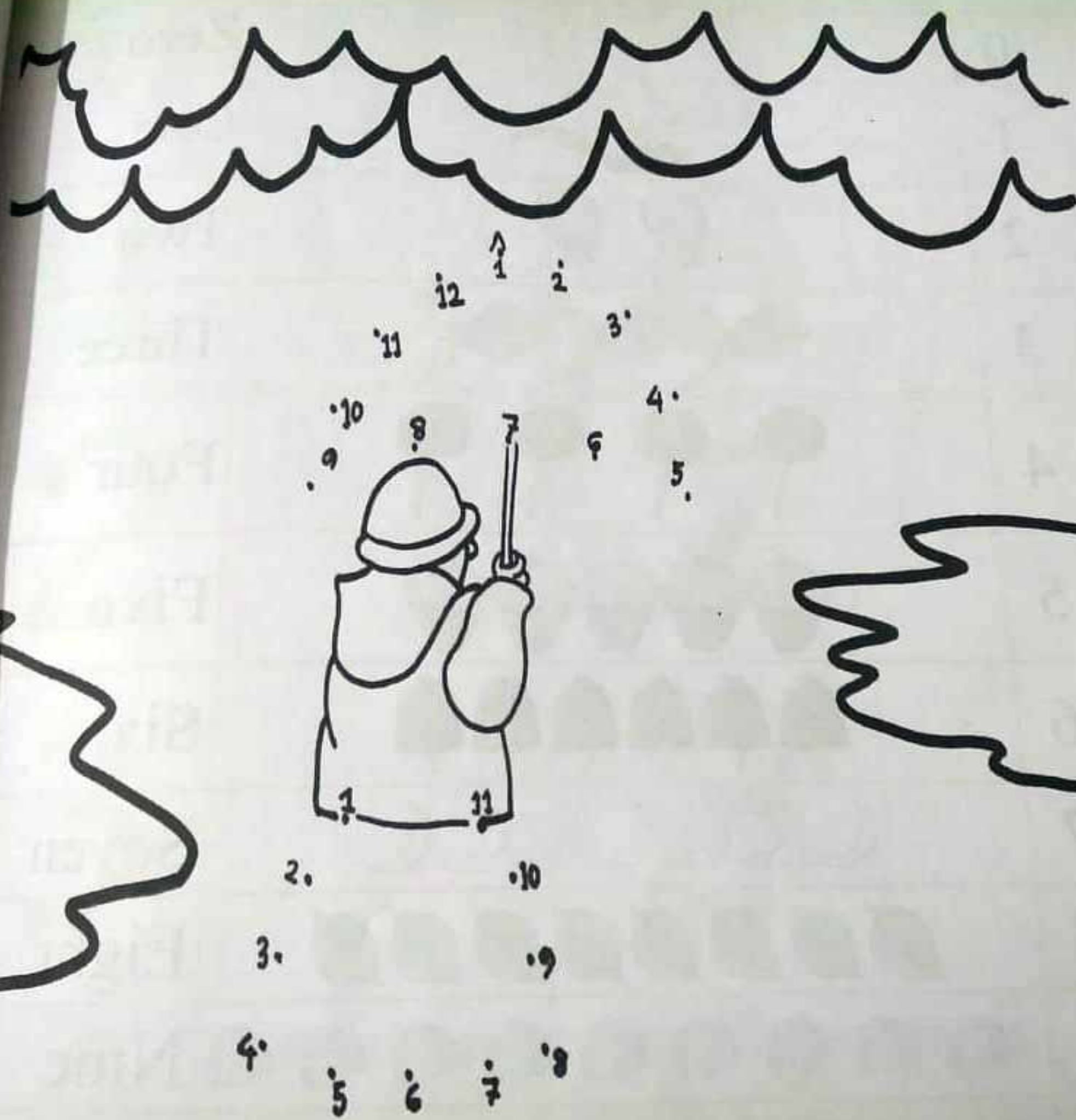

Tall-Short and Long-Short

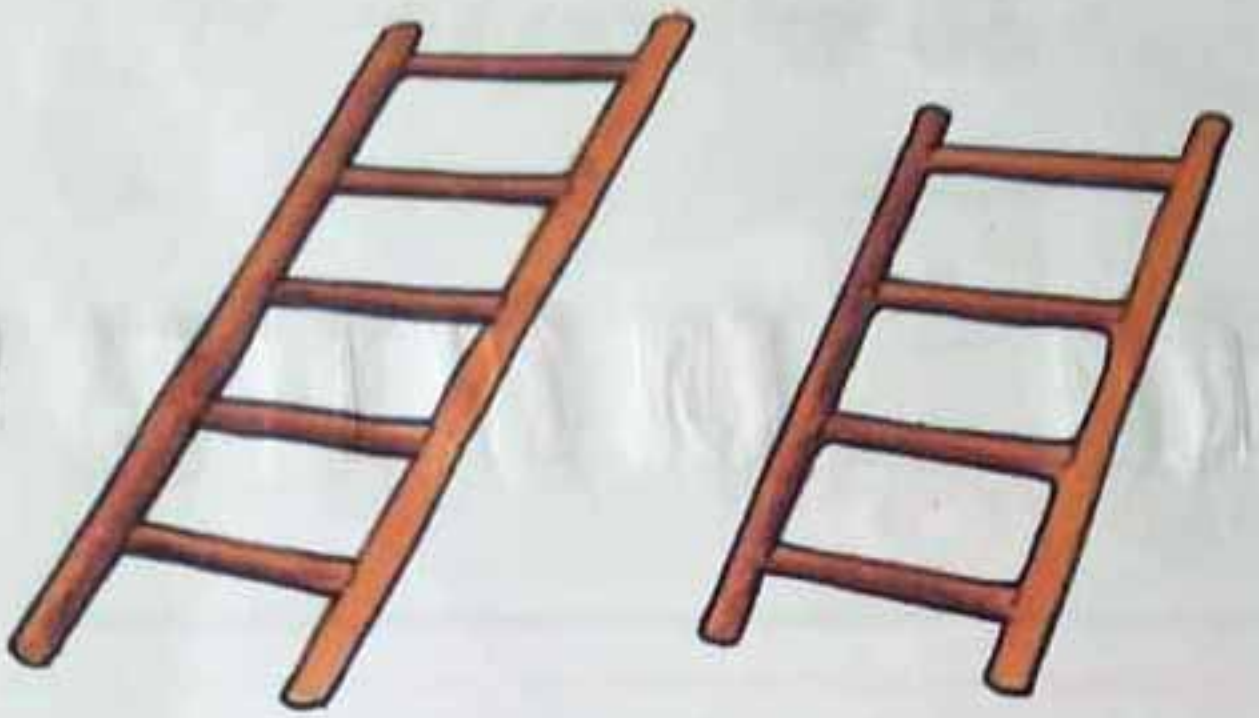

Put a tick (✓) on the tall object:

Put a tick (✓) on the short one:

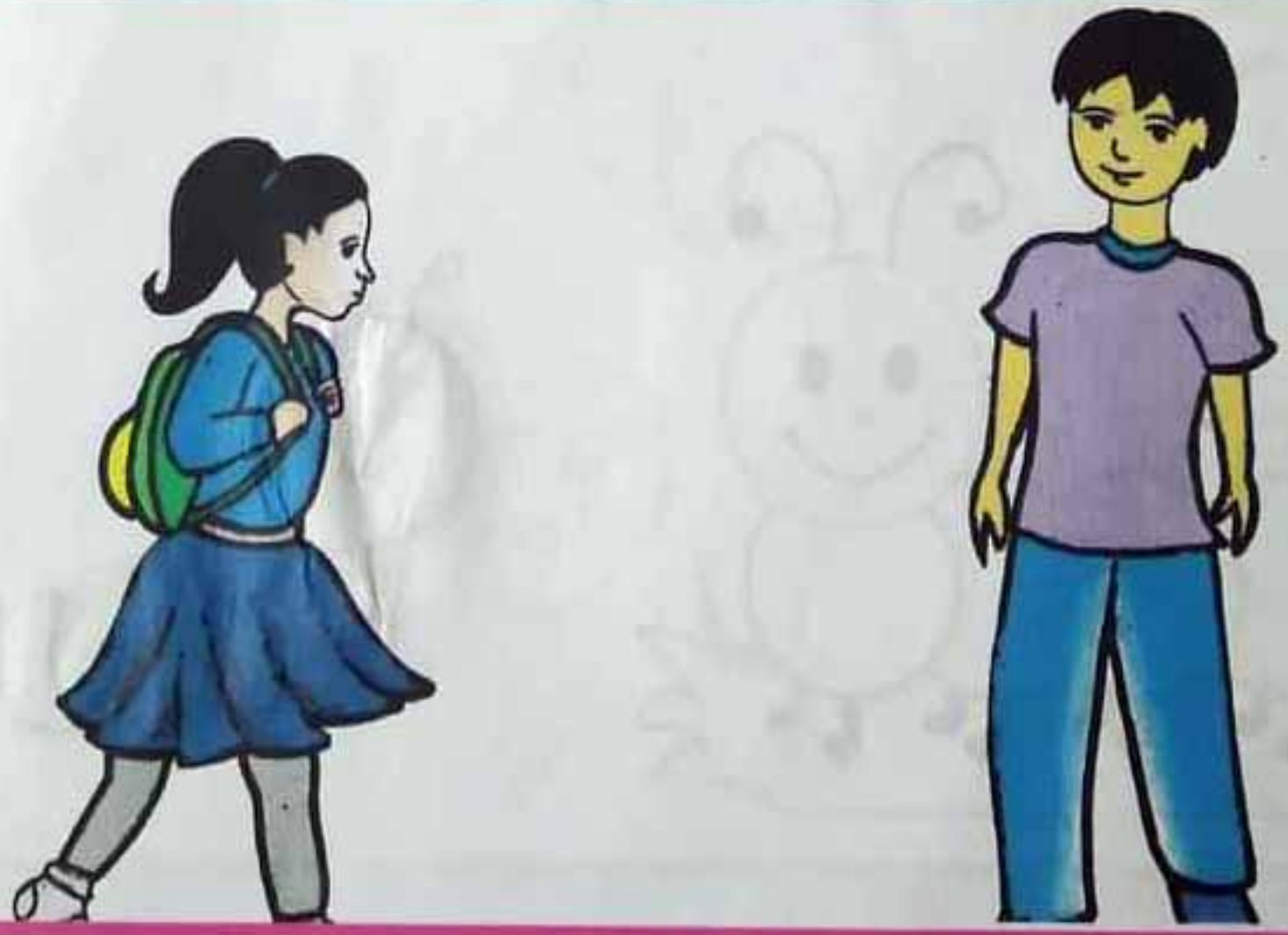

শূন্যস্থান পূরণ ঃ (১-২০)

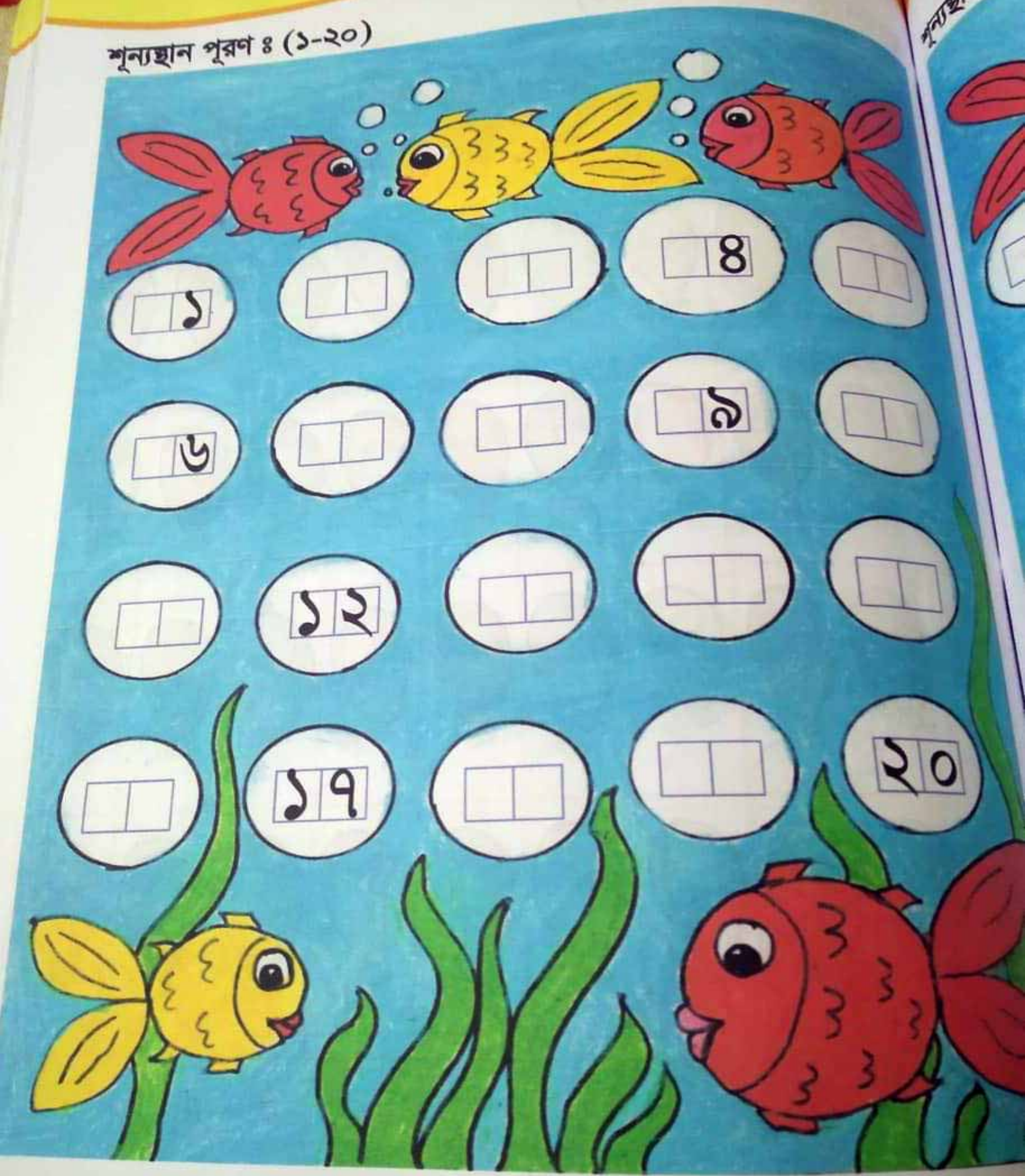

শূন্যস্থান পূরণ ঃ (২১-৪০)

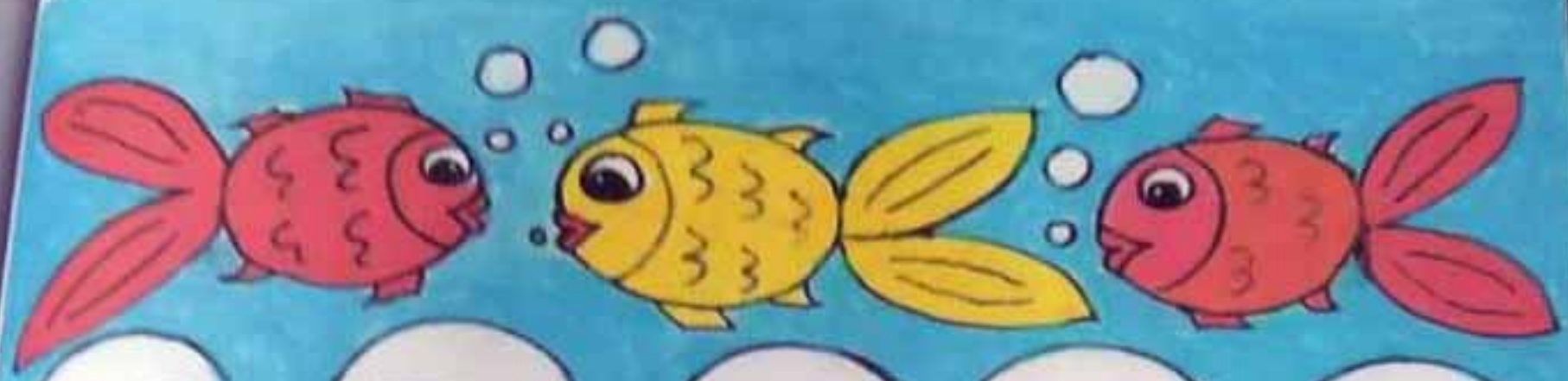

	২২	২৩		
২৬			২৯	
৩১				
৩৬				৪০

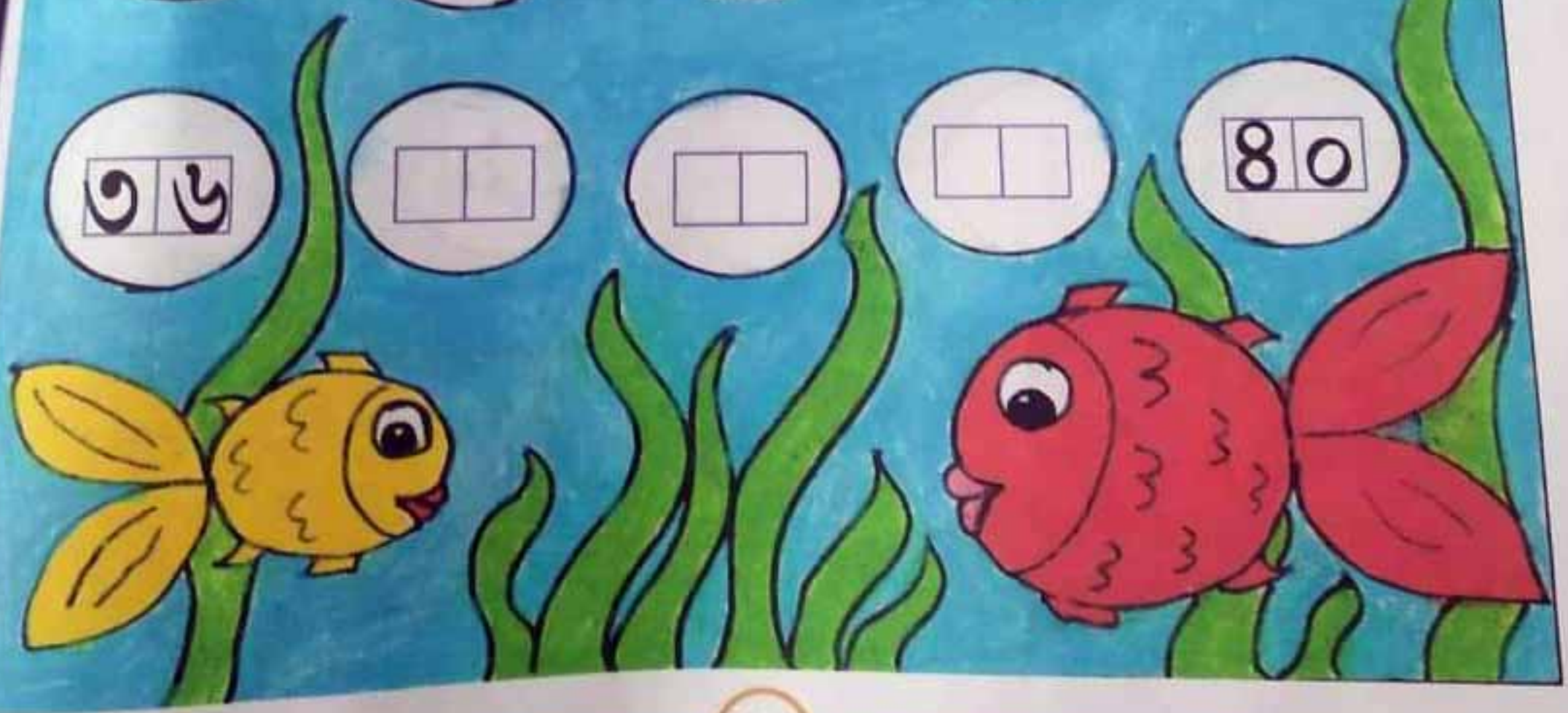

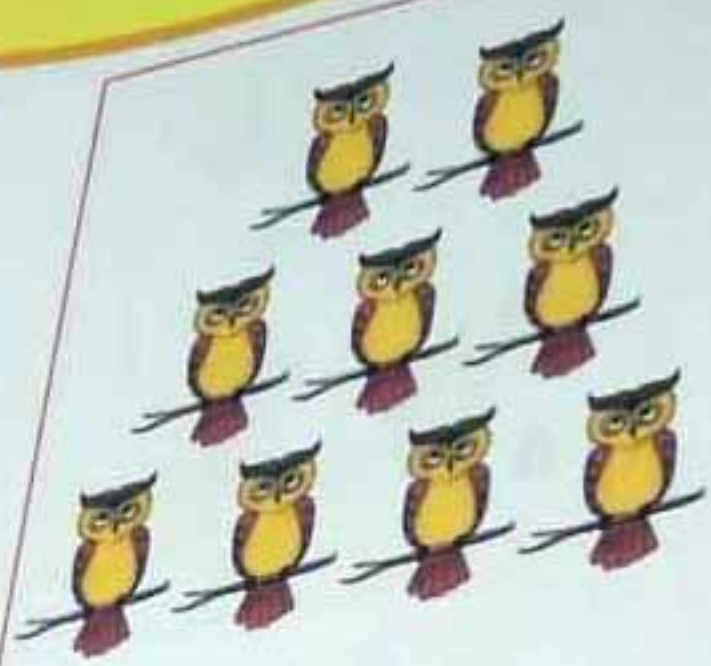

9 + 0 =

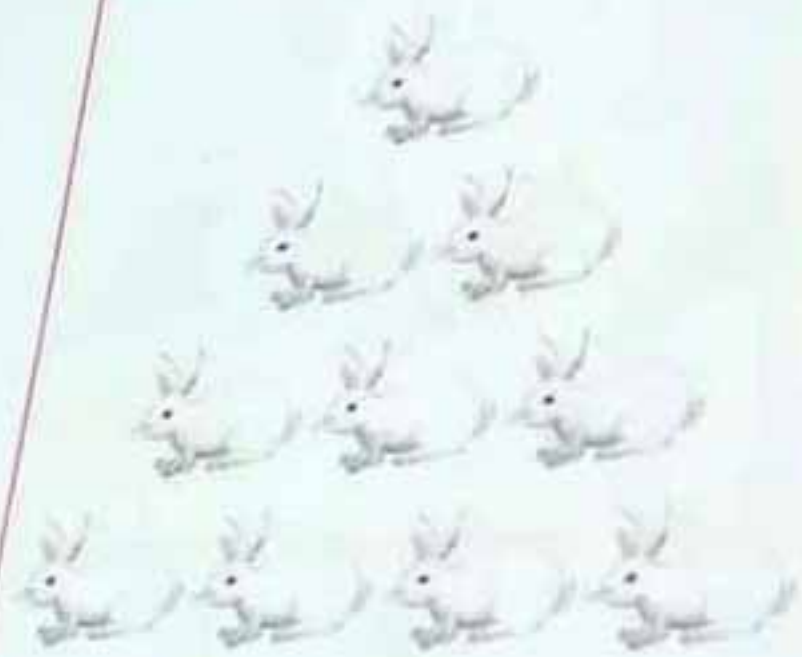

10 + 0 =

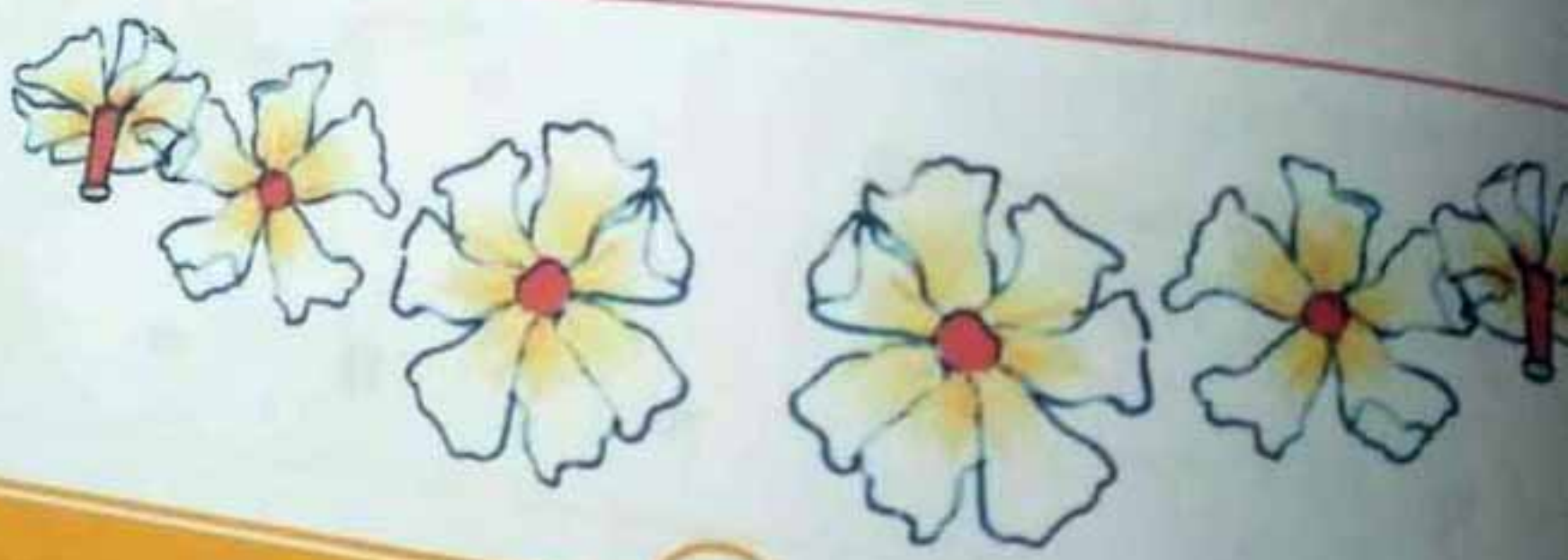

Count the pictures and write down the numbers below the given boxex:

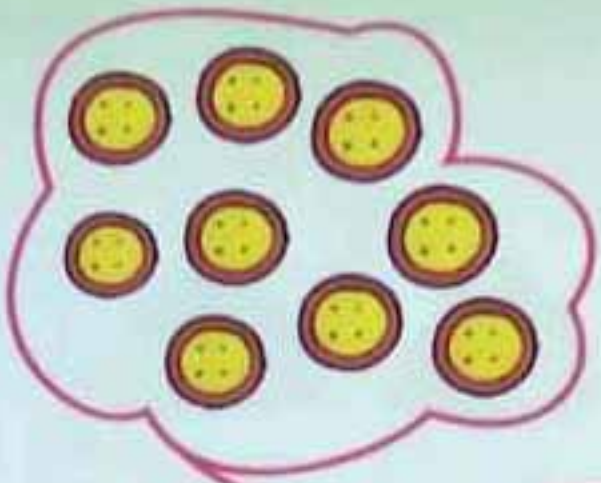

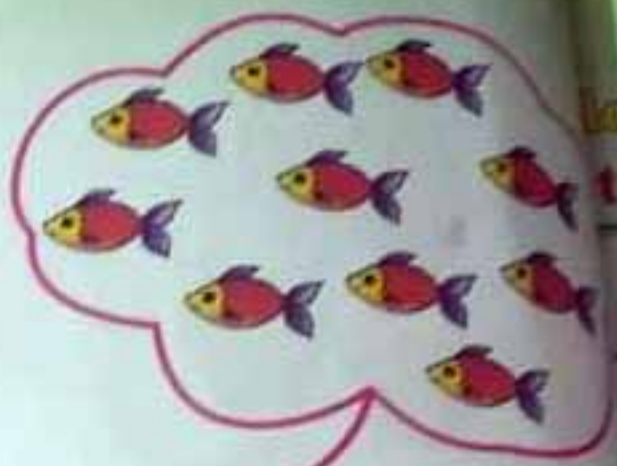

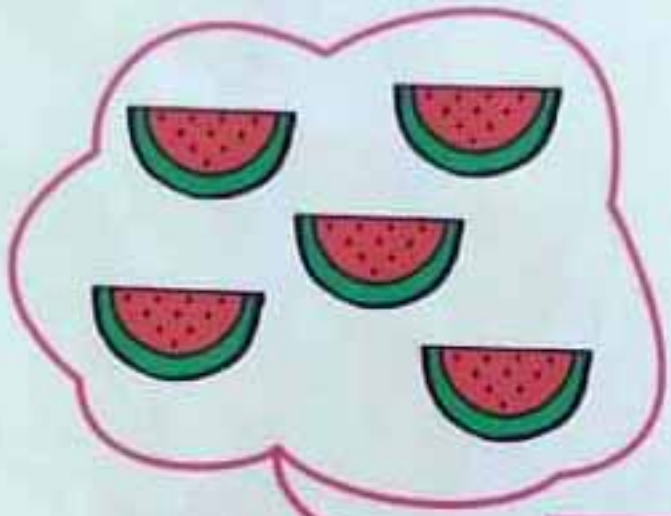

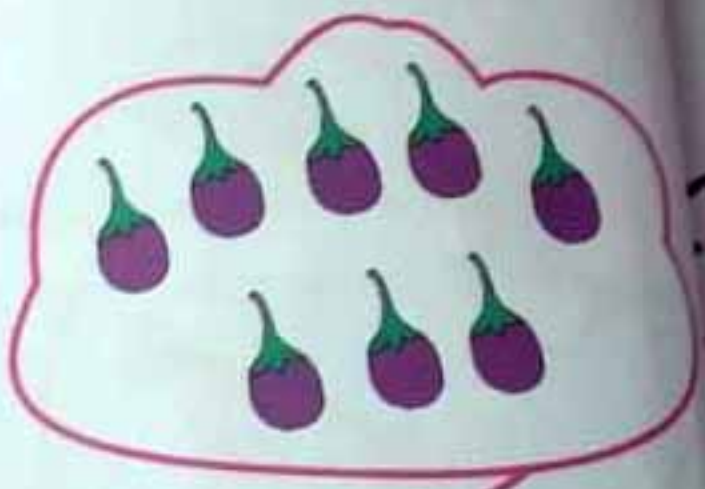

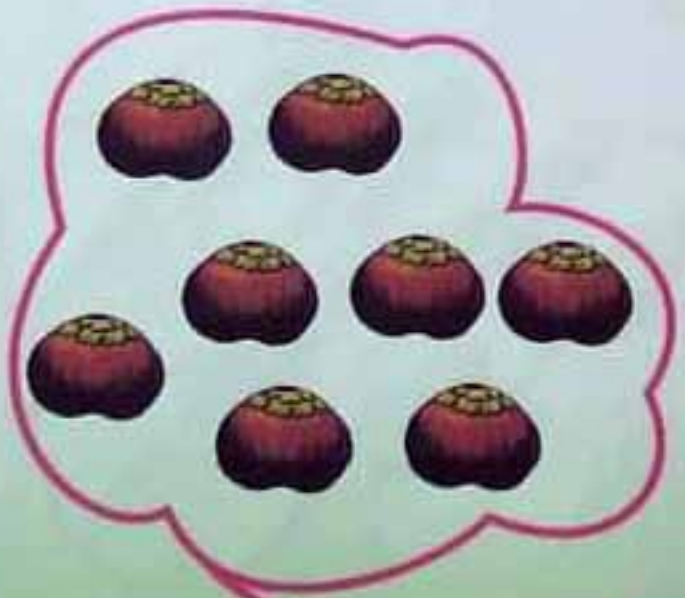

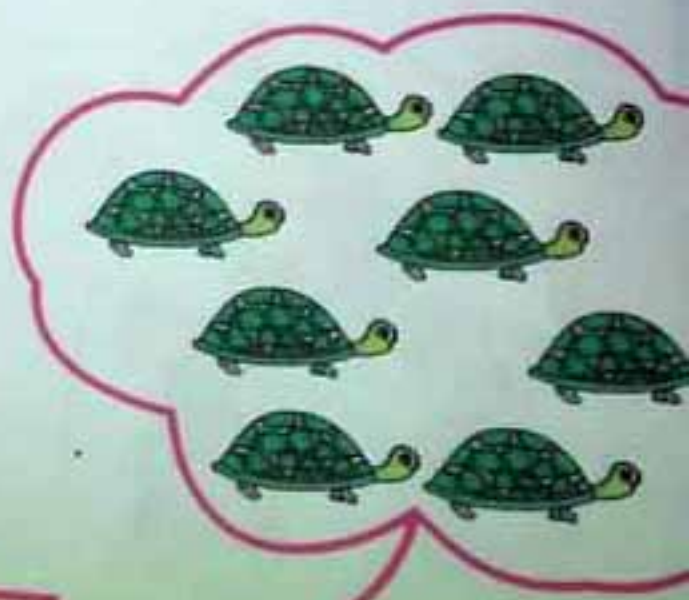

Lets do:

Use your fingers to show that

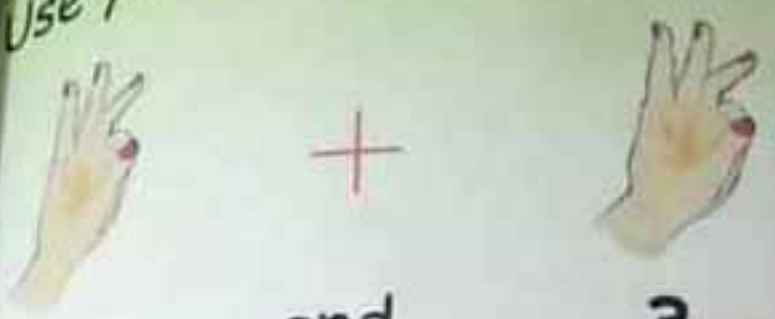

3 and 3 make = 6

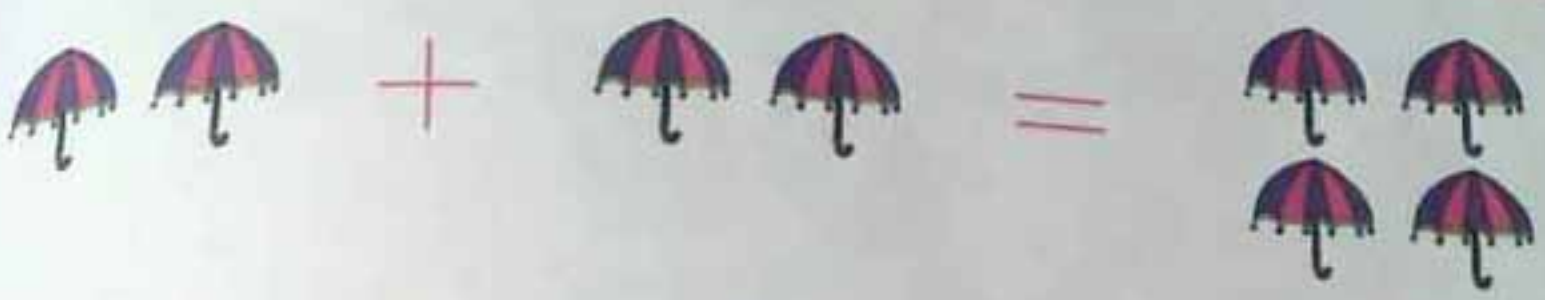

2 and 2 make

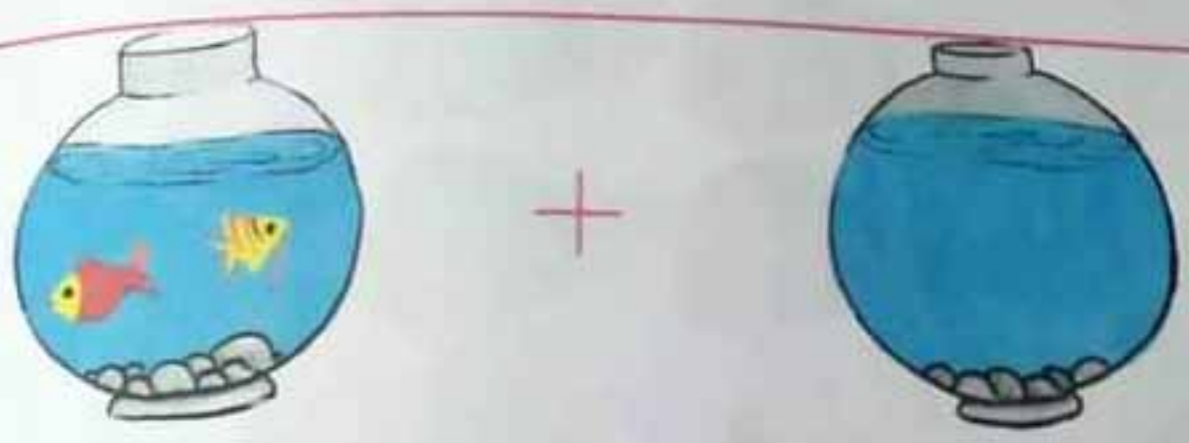

2 + 0 =

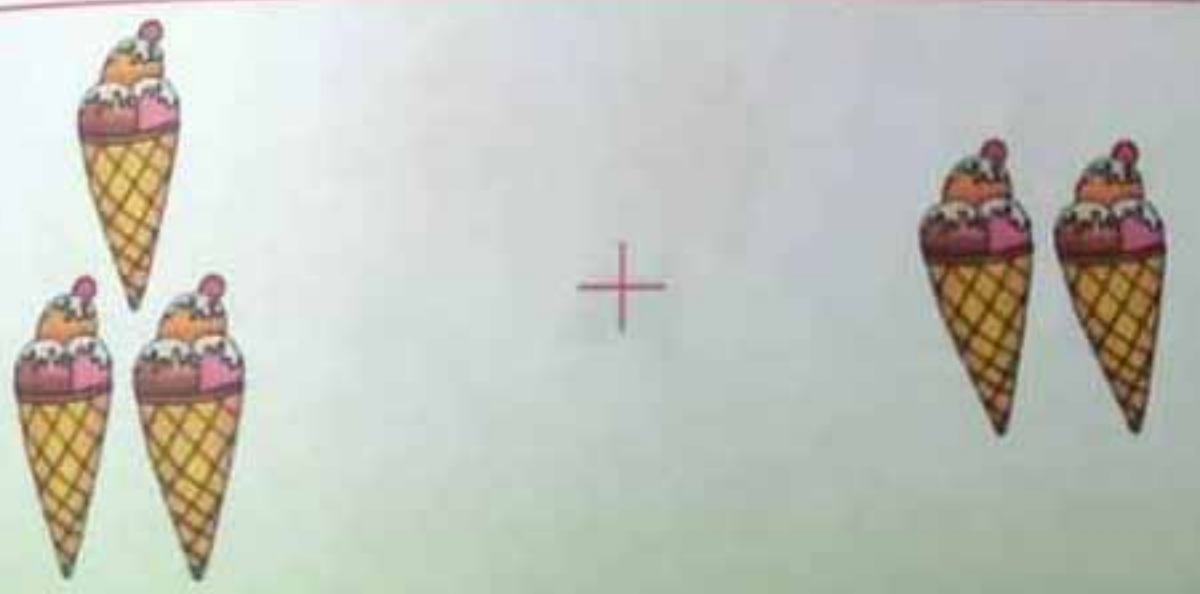

3 + 2 =

Count and Colour

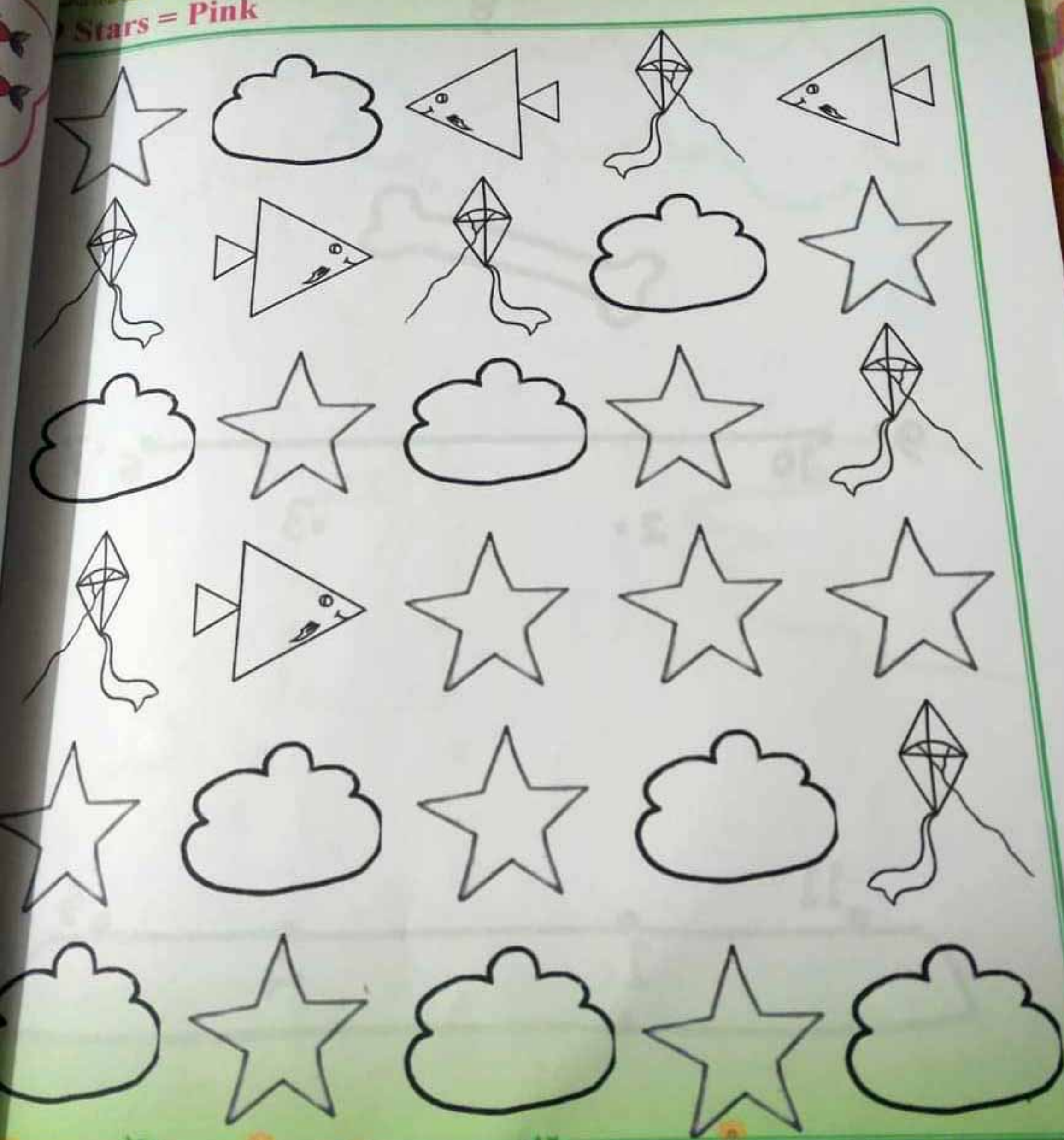

Colour 2 fishes = Yellow, 4 Kites = Red, 7 Clouds = Blue,
9 Stars = Pink

Sorting

Draw lines to join all the things you see in a bed room. Leave out the things you don't see in a bed room.

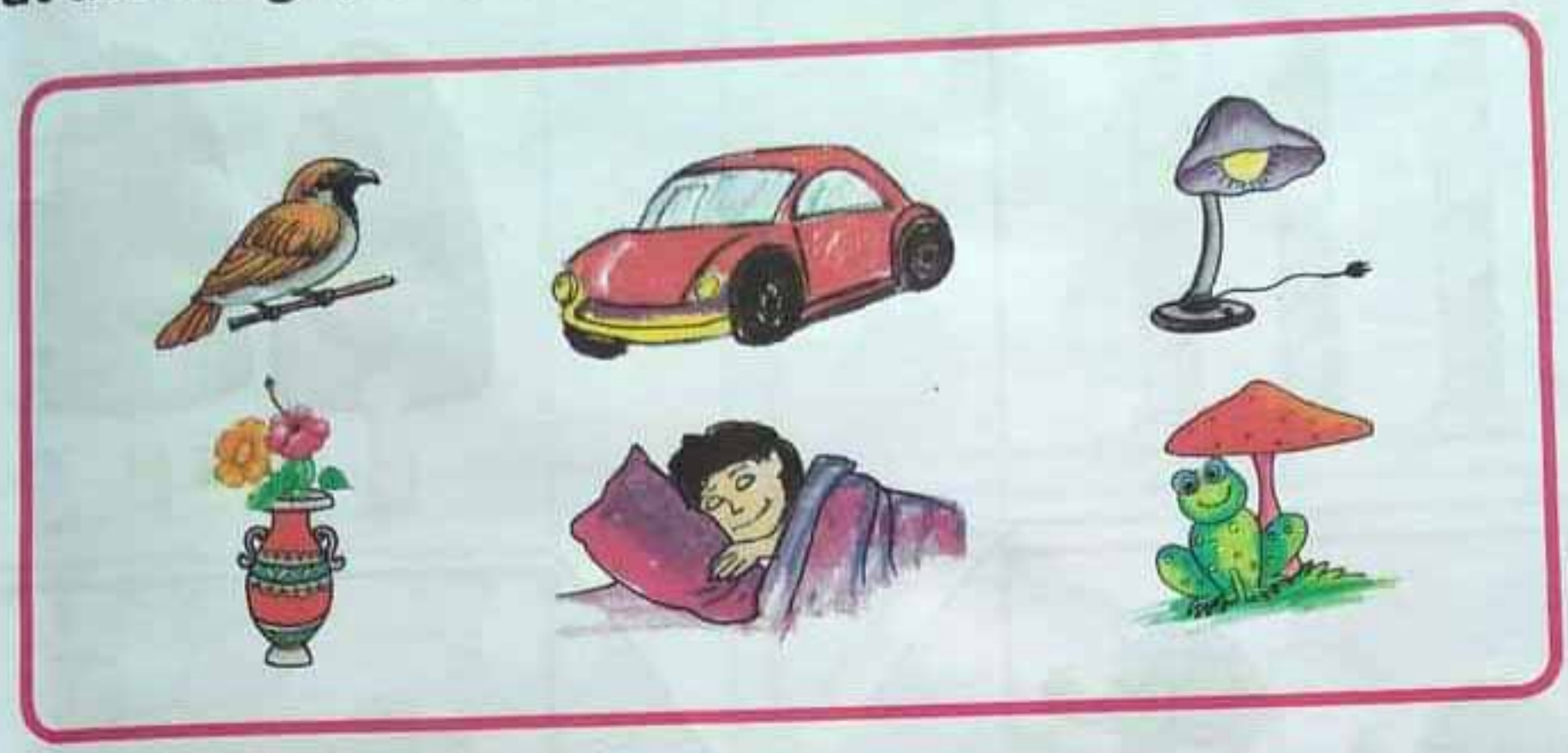

Colour the things we eat.

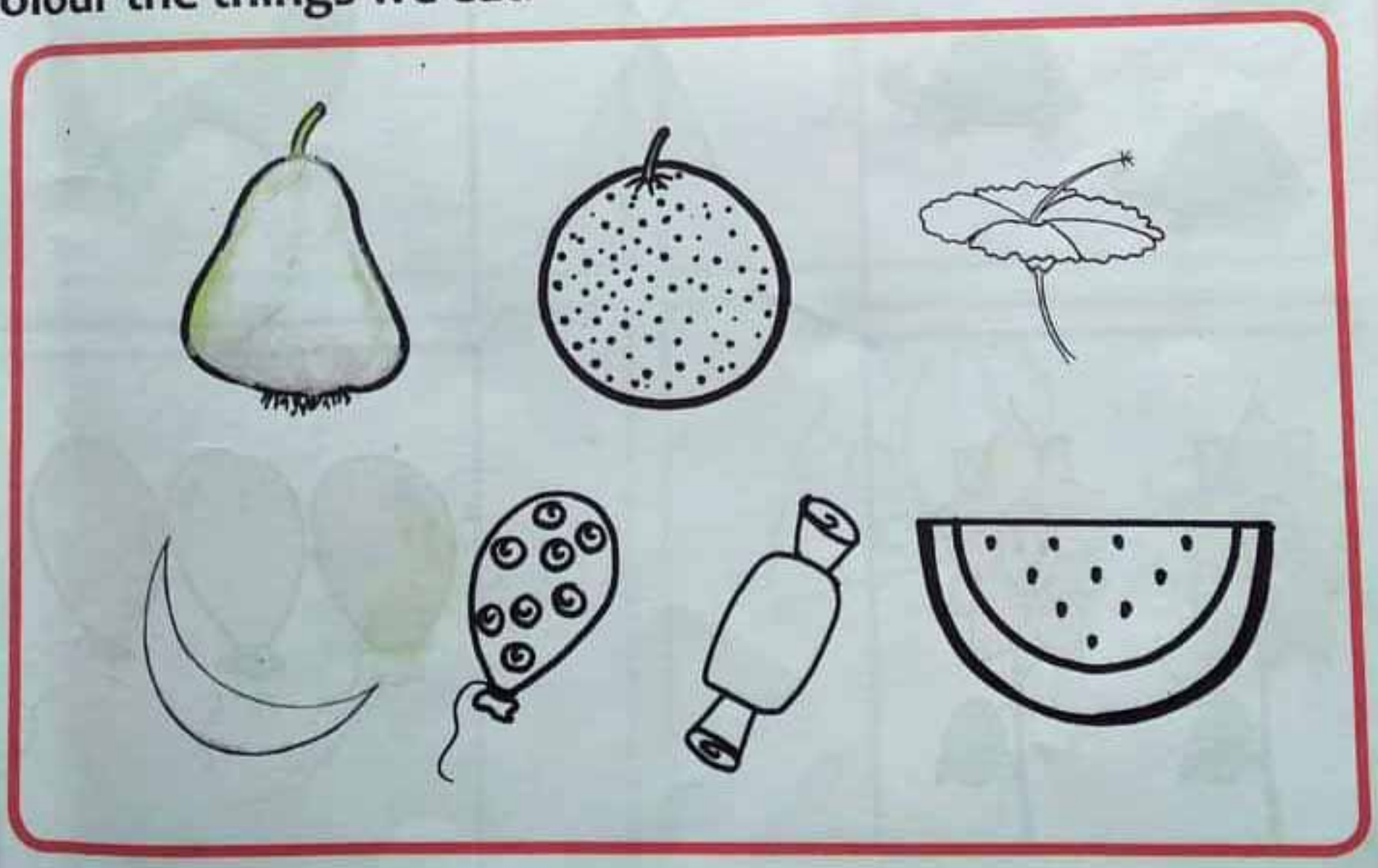

Chapter-15

নিচের প্রদত্ত খালি ঘরে ক্রমানুসারে শূন্যস্থান পূরণ কর (১-১৫) ঃ

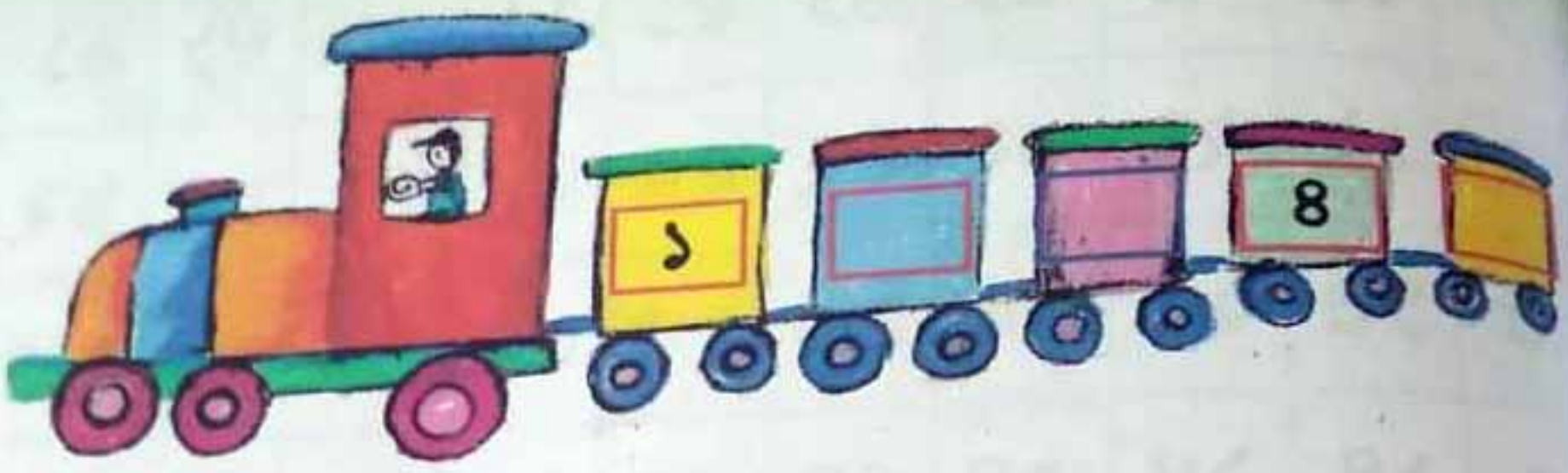

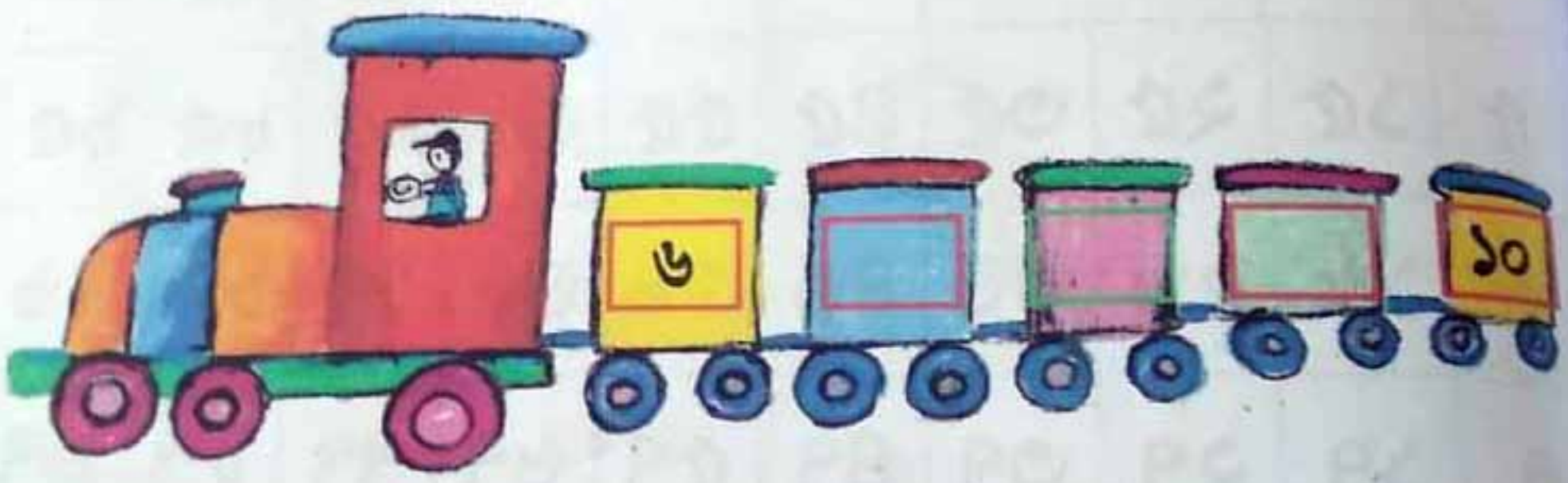

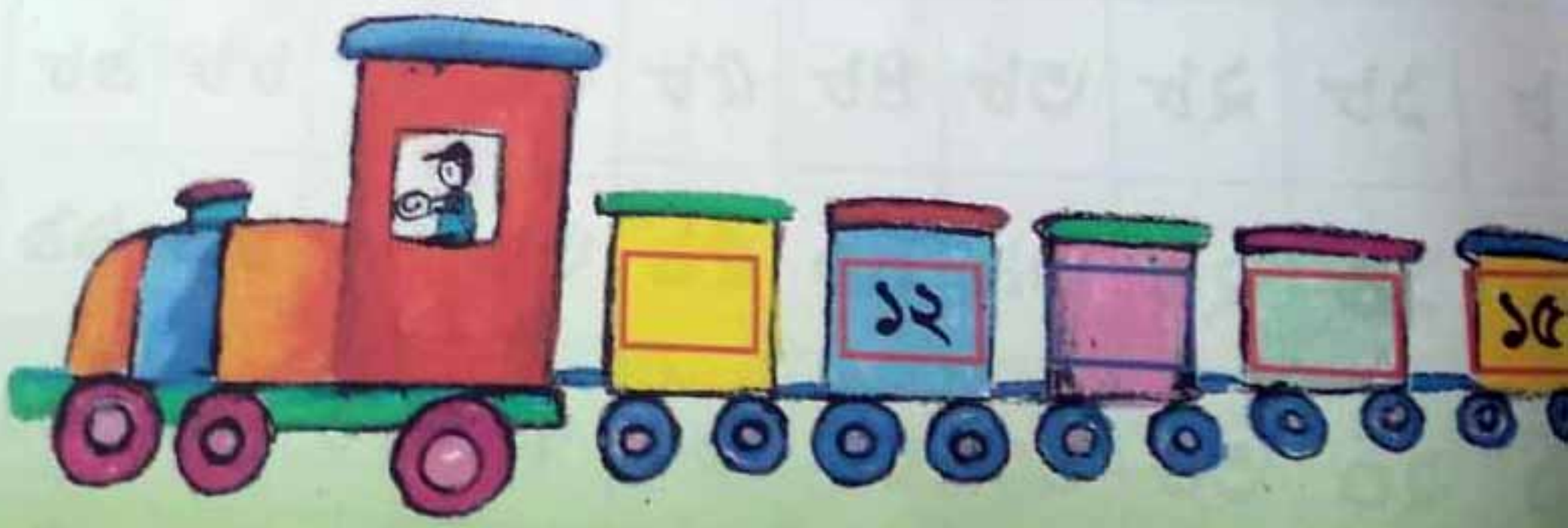

Join the dots in order and colour the pictures for

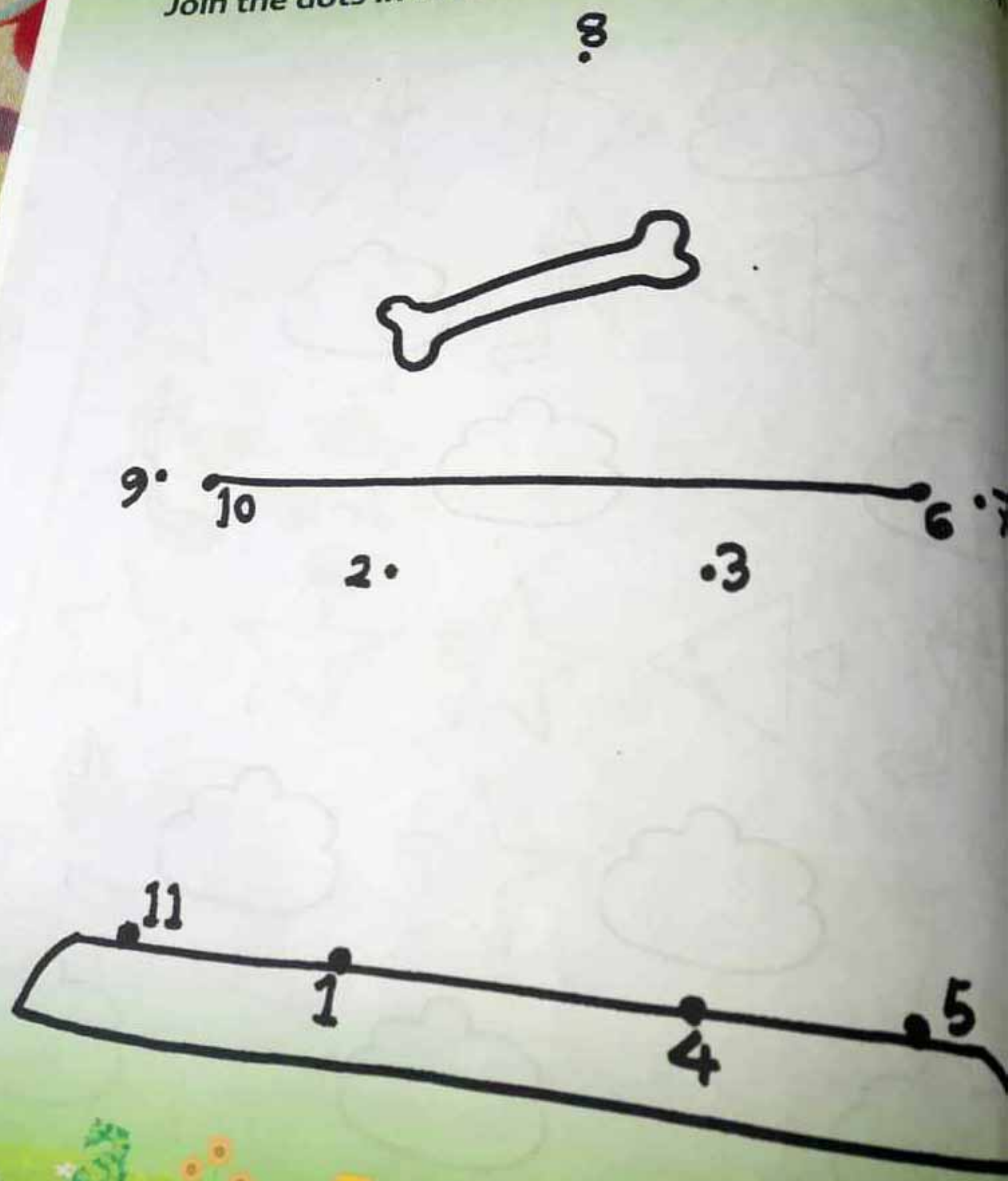

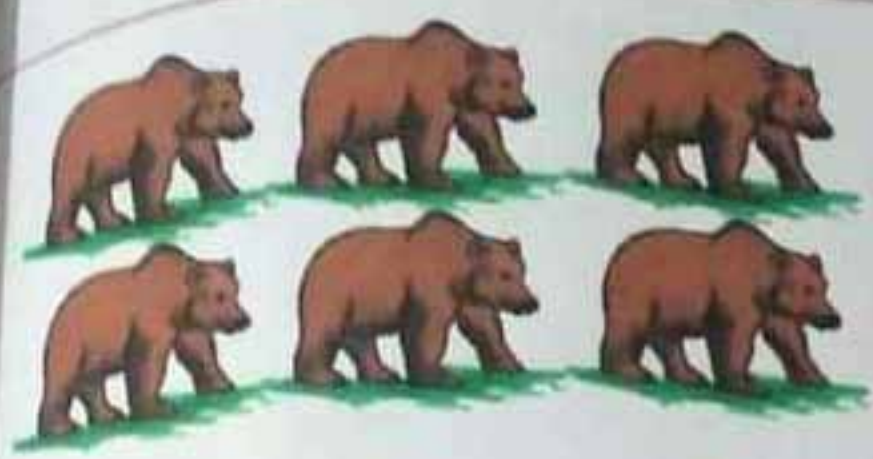

6 + 0 = ☐

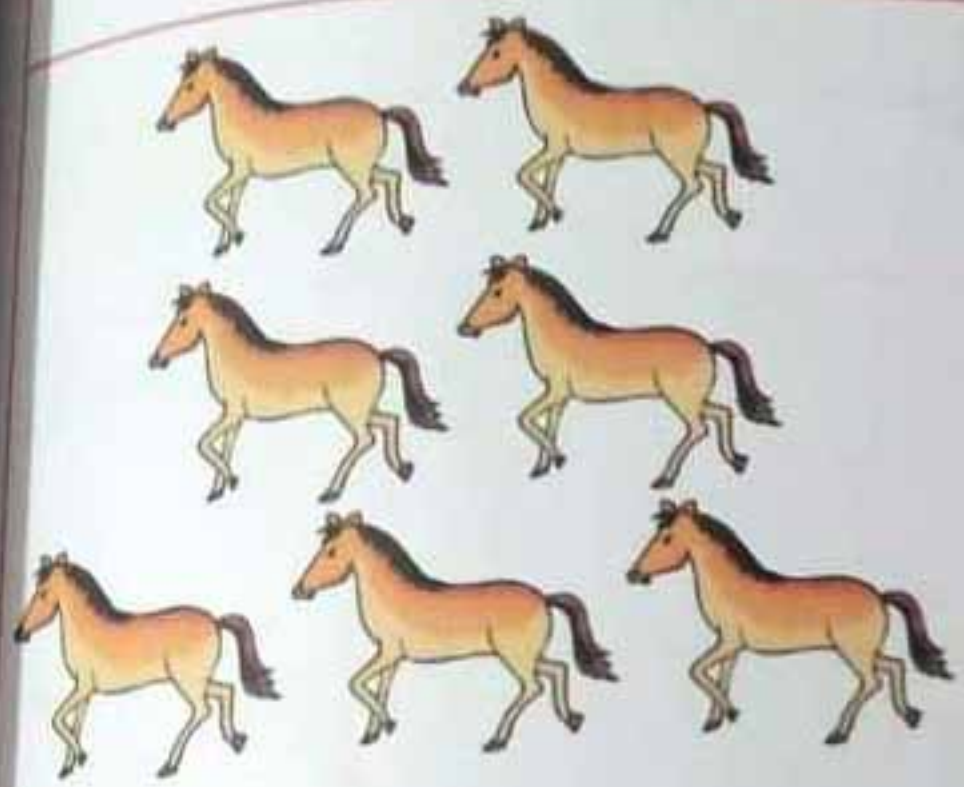

7 + 0 = ☐

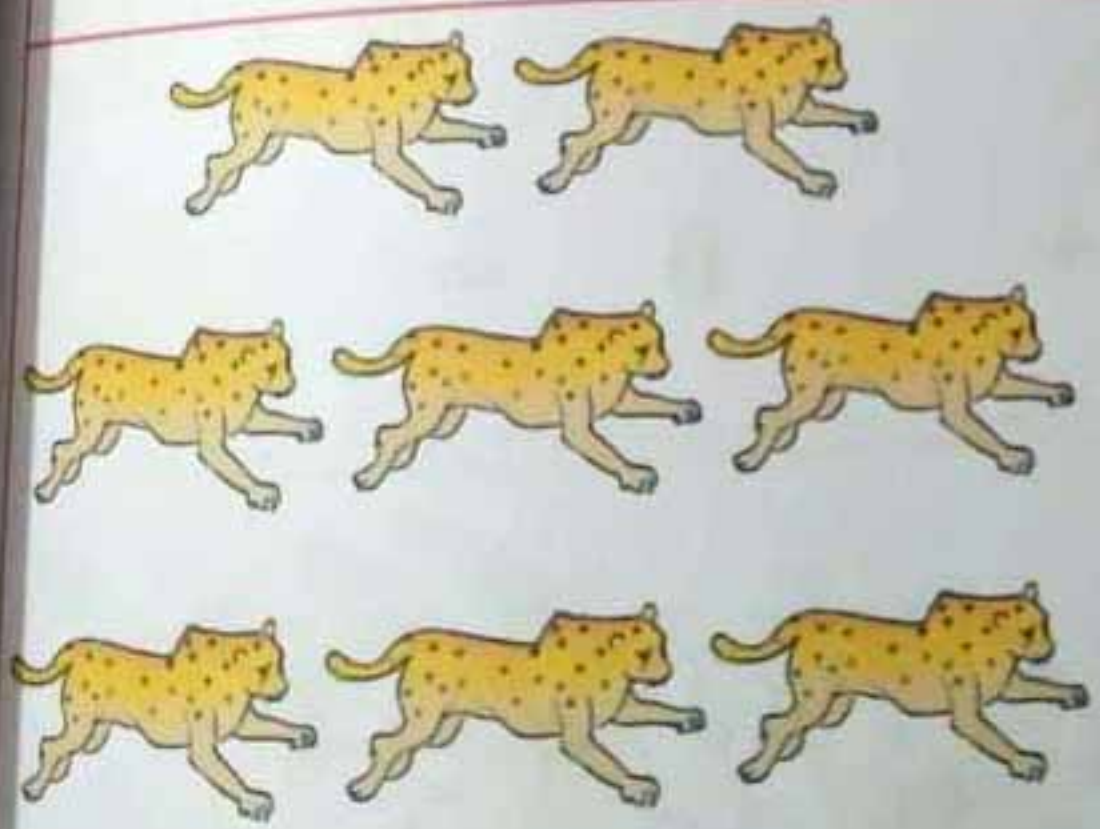

8 + 0 = ☐

Chapter-8

Number Comperision (More and Less)

To the teacher: Let children carry out such activites in the class with concrete objects such as pencils, erasers, counters, etc. before attempting the exercise on paper.

Write the number of objects in each set in the box ( ). Then tick (√) the set which has more.

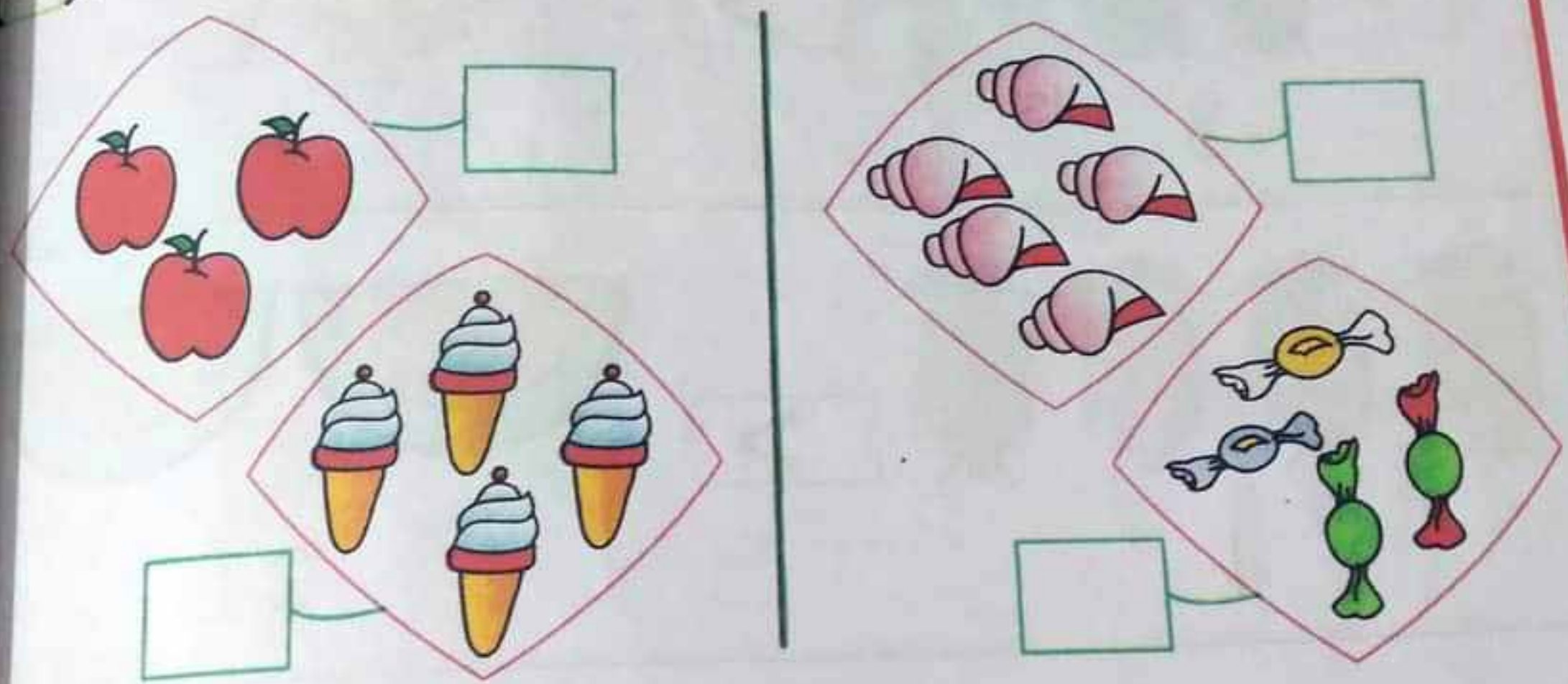

Now tick (√) the set which has less.

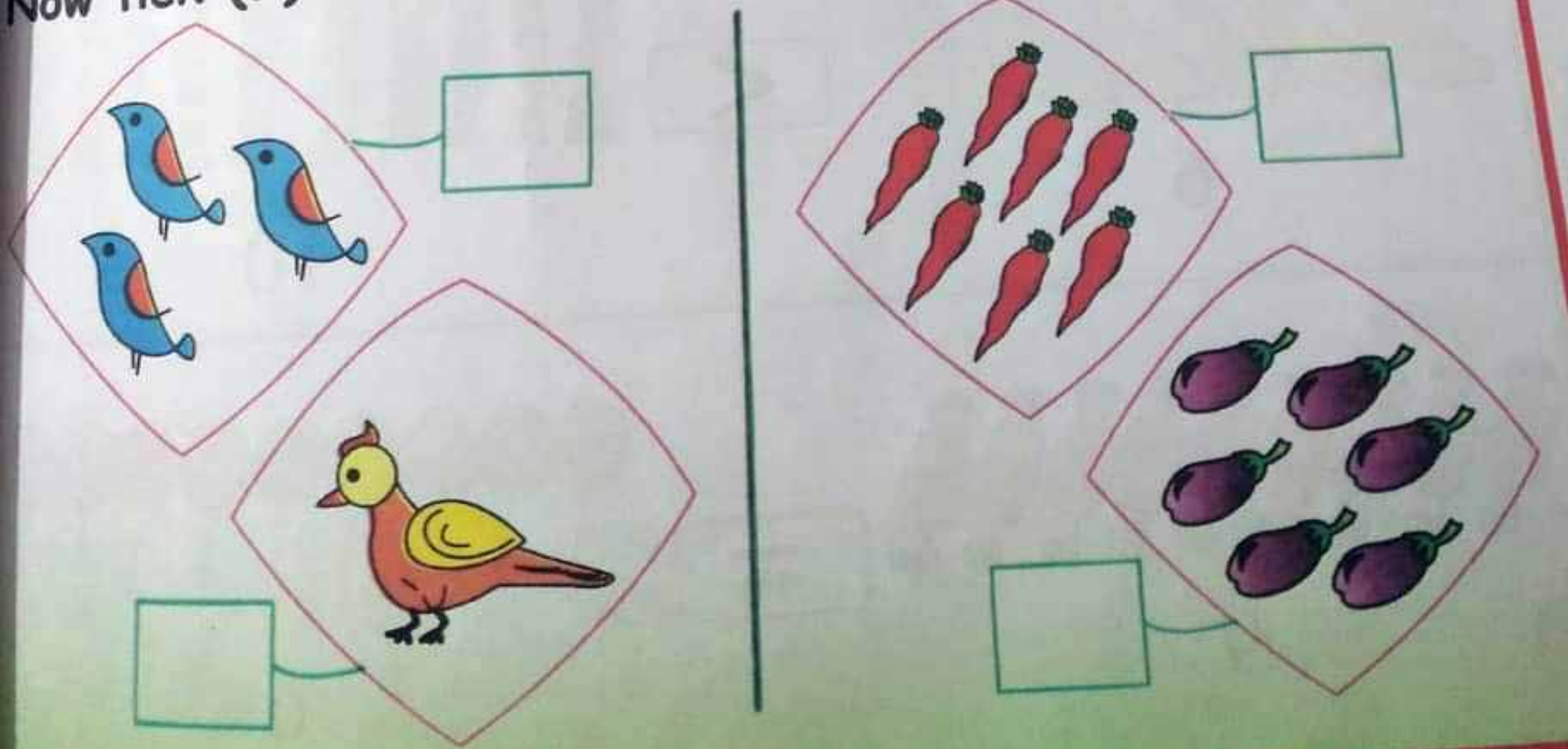

Counting

Count the pictures and write down the numbers below in the given boxex:

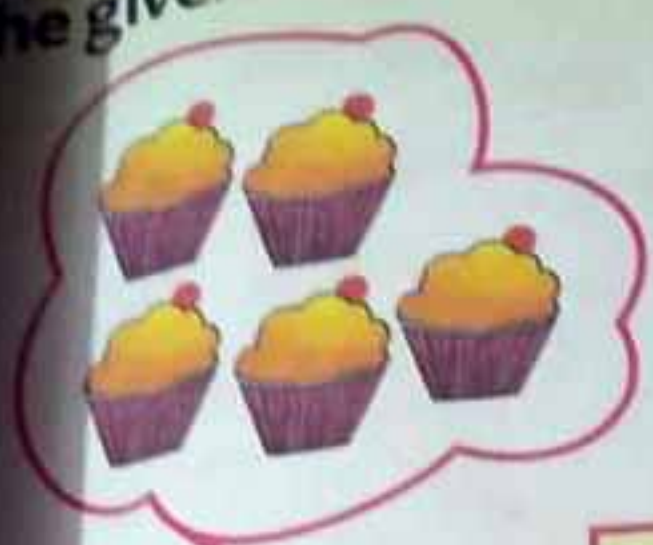

5

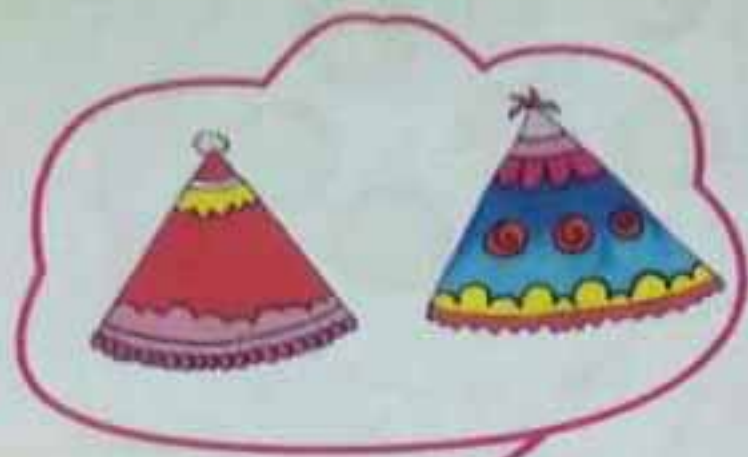

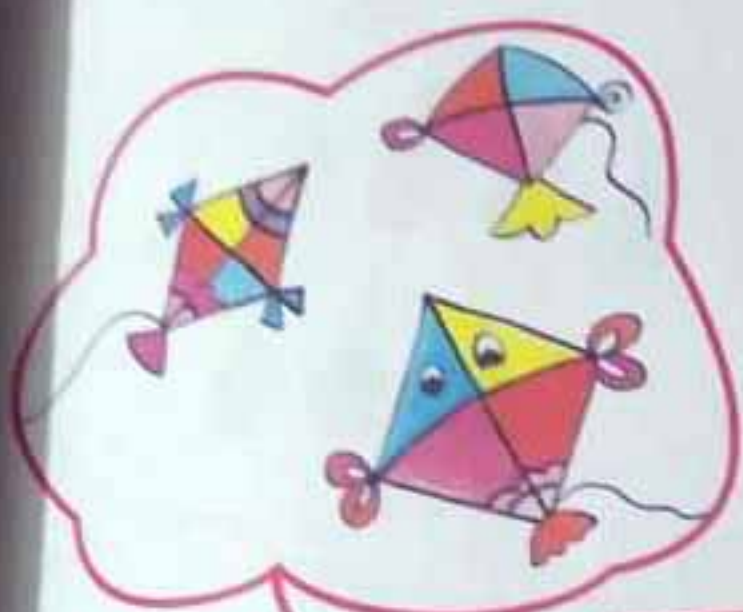

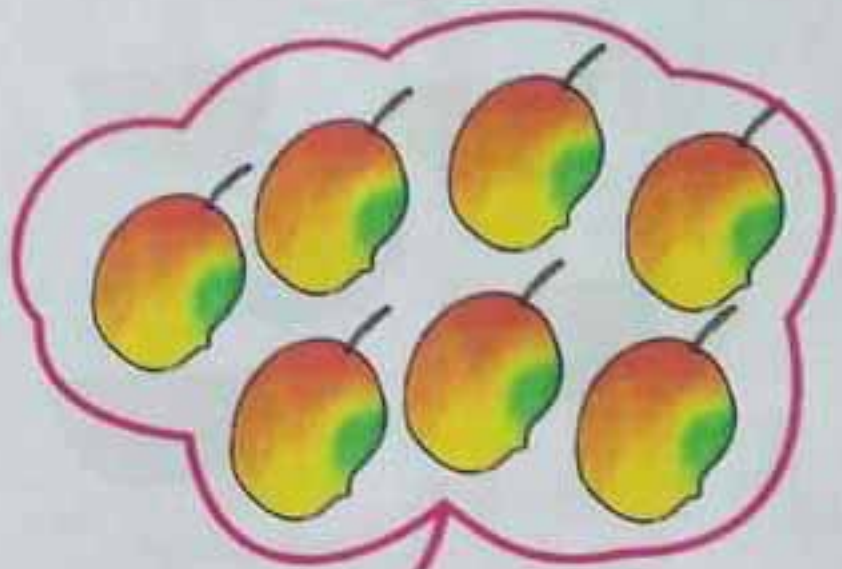

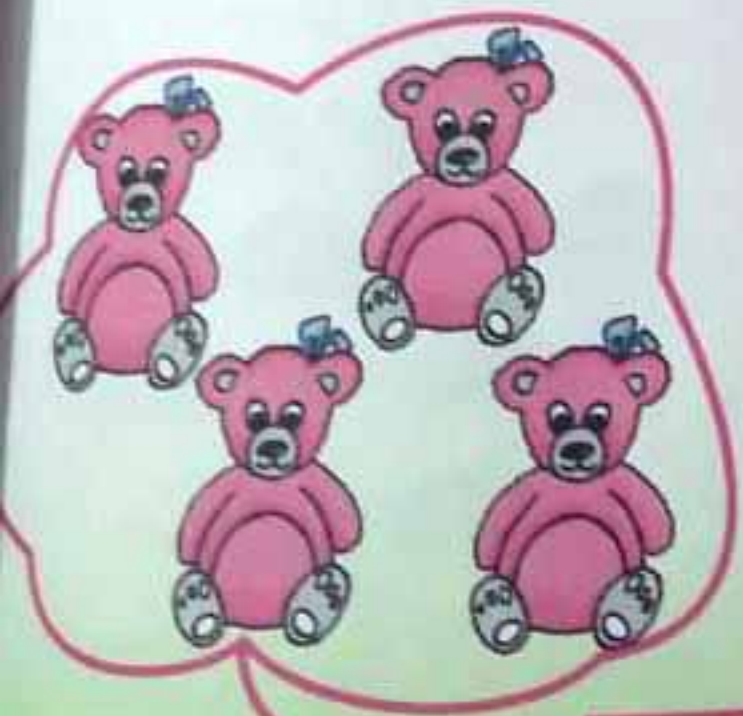

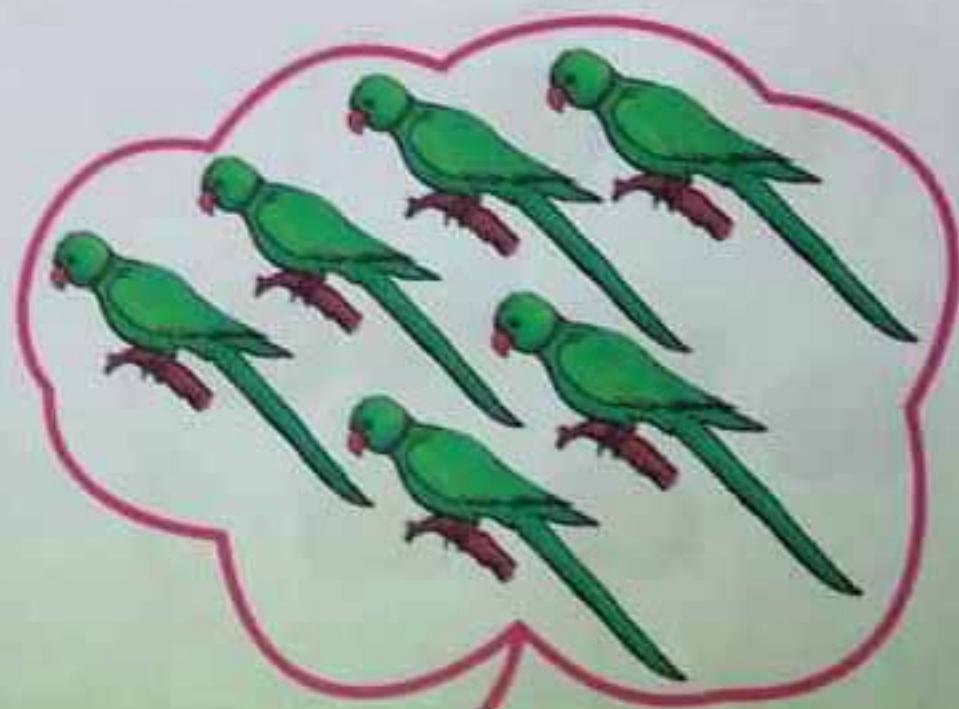

9

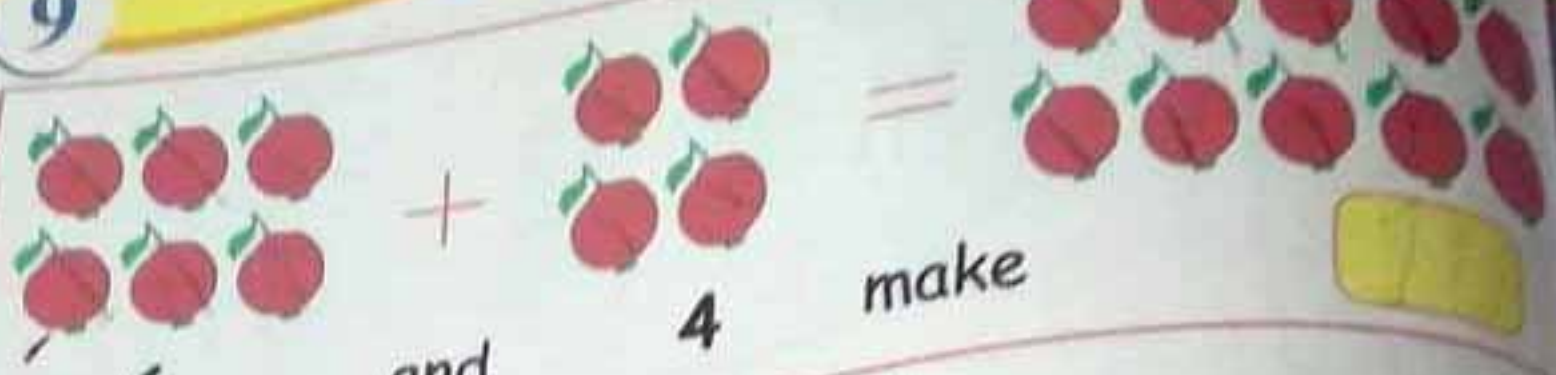

6 and 4 make

Use your fingers to show that

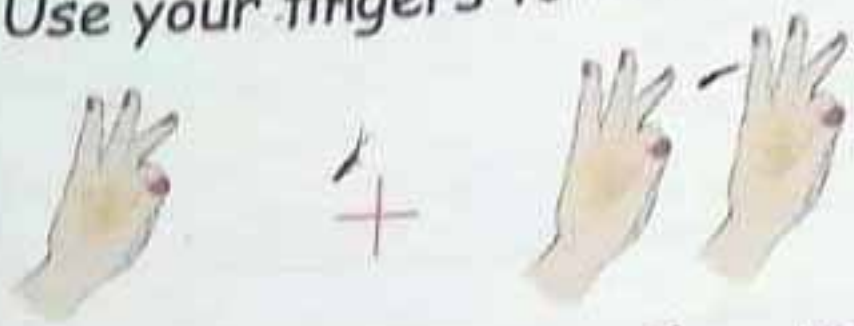

3 and 6 make =

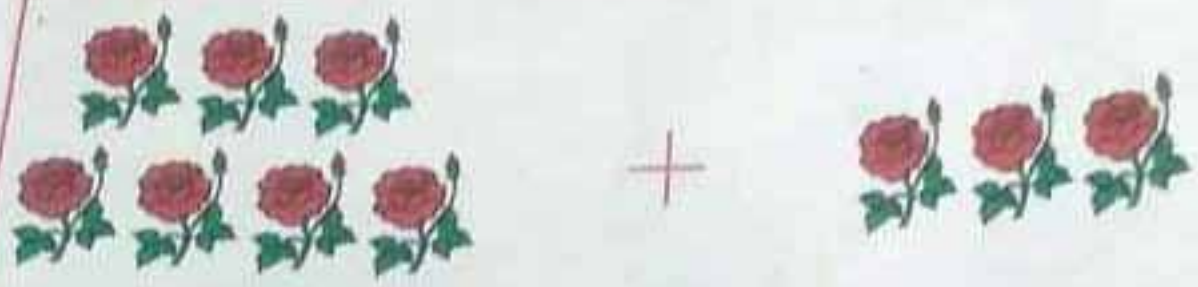

7 + 3 =

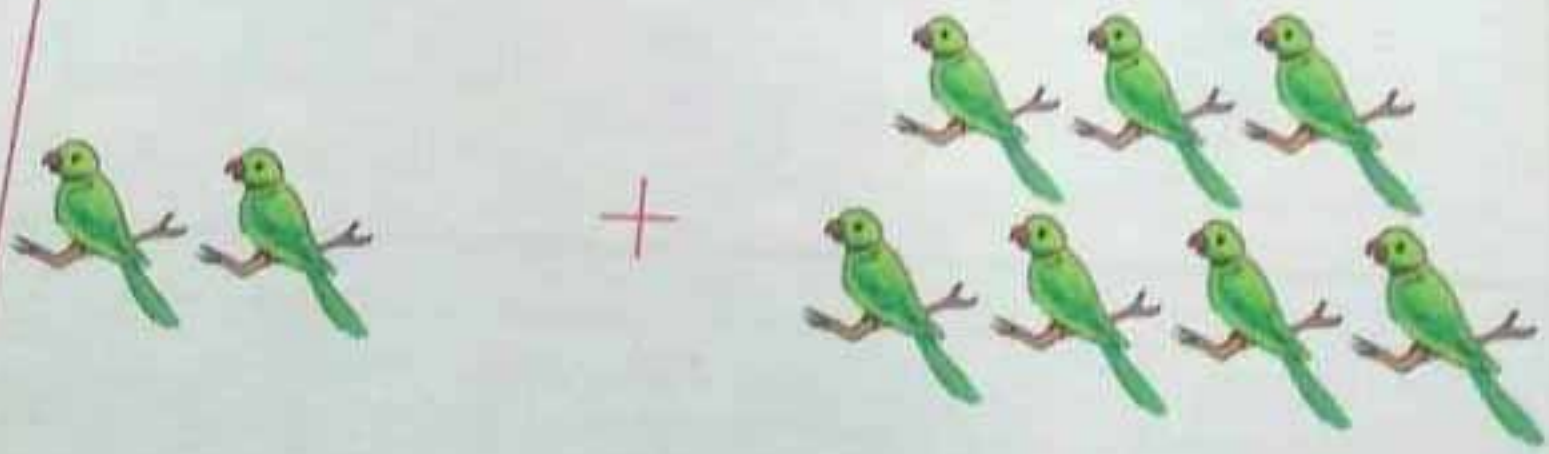

2 + 7 =