First in
Class
First in
Life

Cosmo School

1st Term 2020

Math Home Work

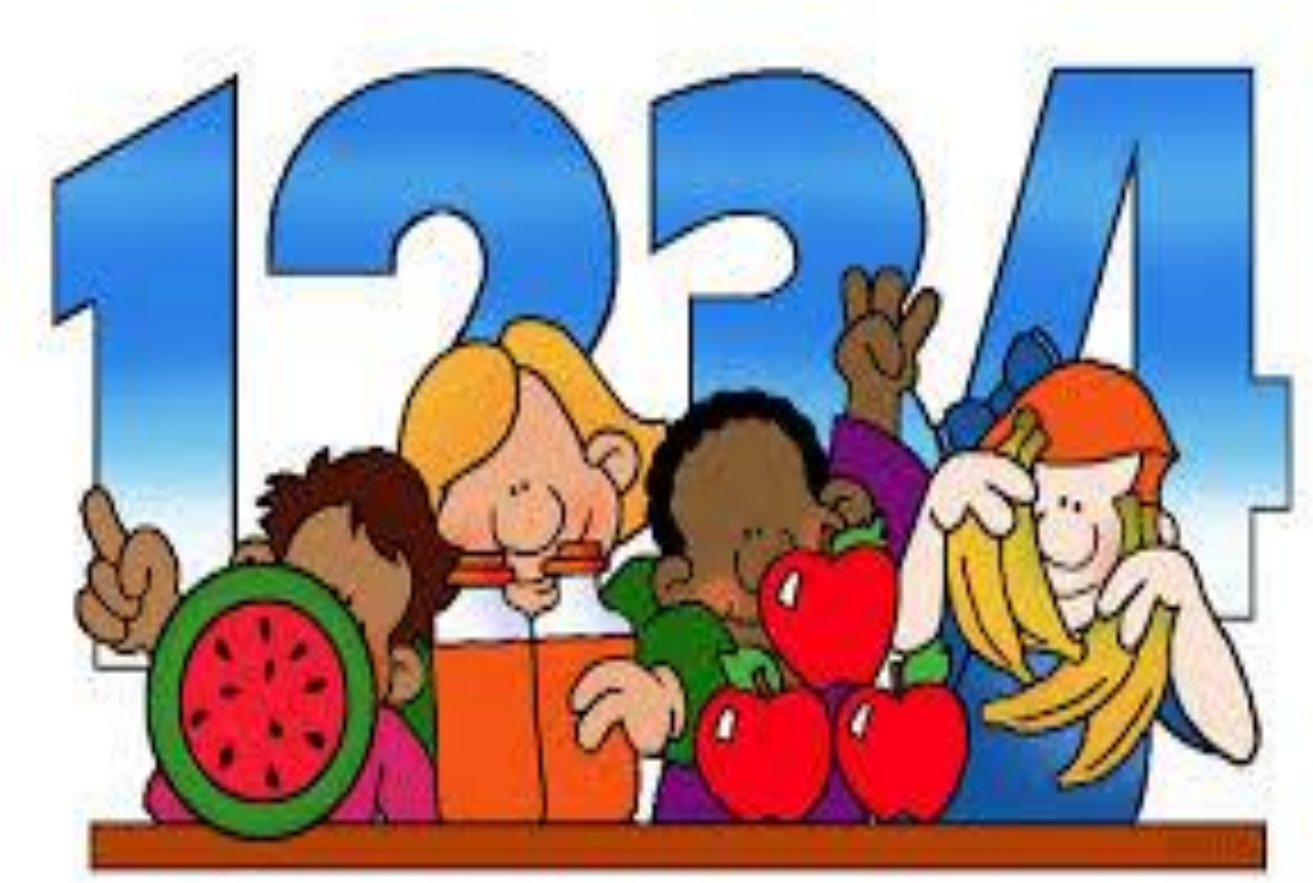

1. Pre number concept

(a) Circle the medium object:

I) 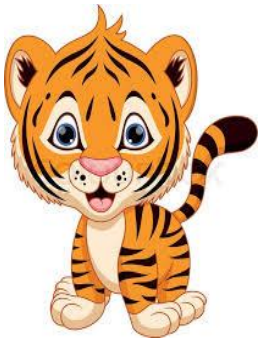	II) 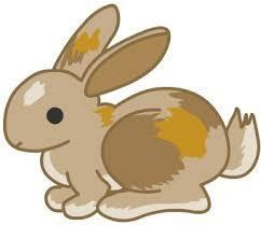	III) 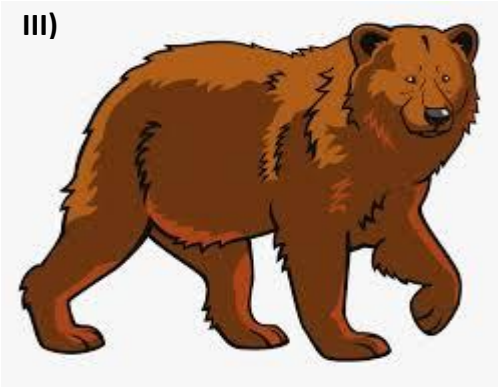

(b)Put a tick on the tall person:

I) 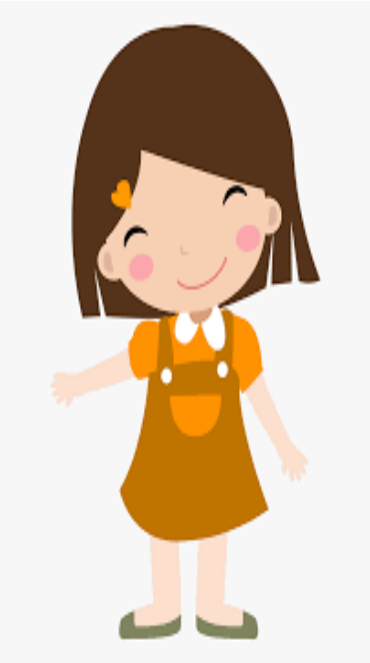	II) 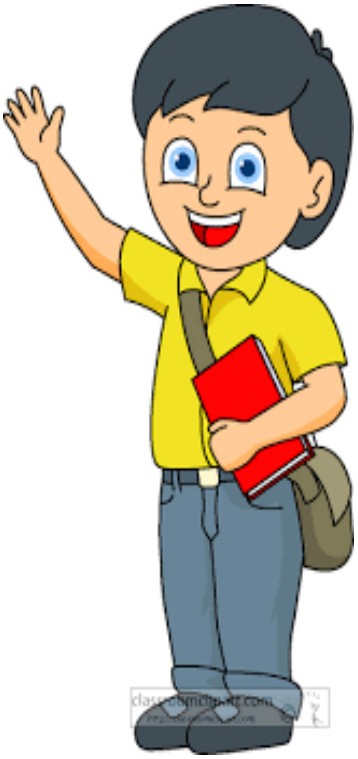

(c)Put a tick on the long object:

I) 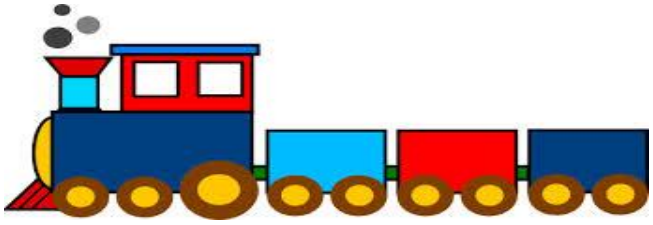	II) 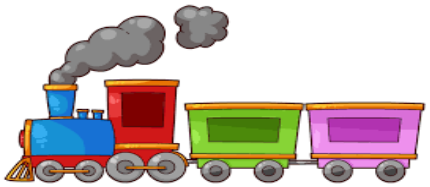

(d) Circle the big object:

I) 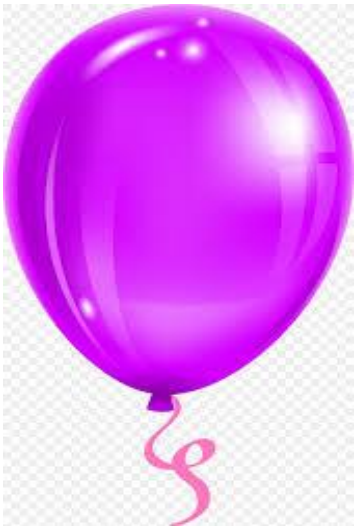	II) 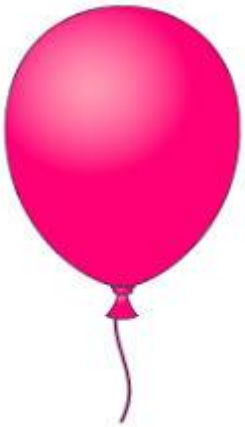

(e) Draw line to join same size object:

I) 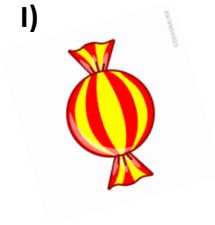	II) 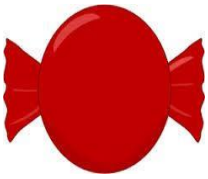	III) 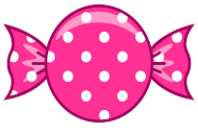	IV) 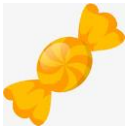	V) 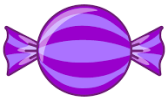

1. Write down the numbers 41-50 in the given boxes:

2. Write down the missing numbers in the given boxes:

11	12	13		15	16	17	18	19	
21		23	24	25	26		28		30

3.

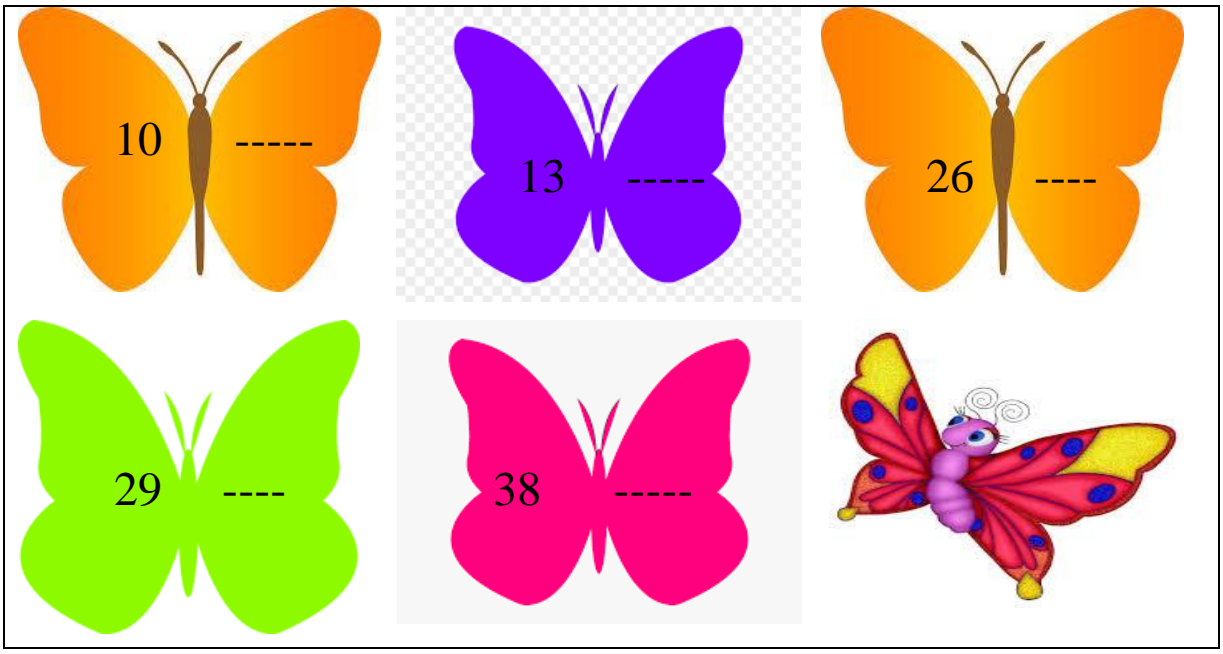

Write down the after numbers which are given below:

4.

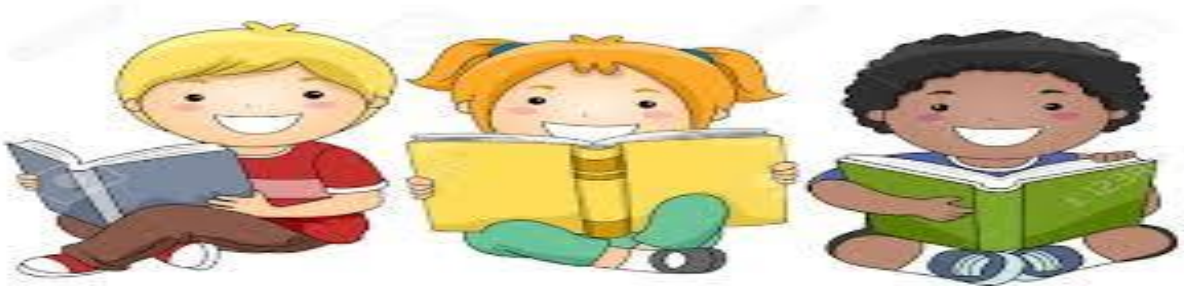

Put <, >, = in the given boxes as required:

I)	2		7
II)	6		3
III)	14		14
IV)	17		20
V)	19		9

6.Write down the number in ascending order which are given below:

4	9	**3**	**7**	**1**

7.নিচে প্রদত্ত খালি ঘরে সংখ্যা লিখ (২১-৩০)ঃ

8.

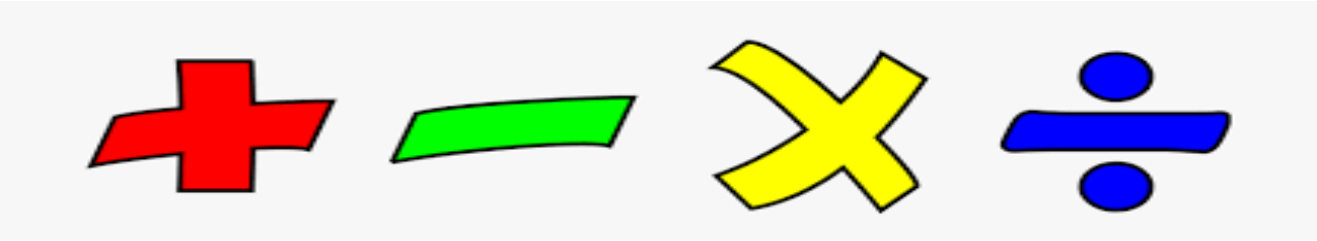

শূণ্য স্থান পূরণ করঃ

১১	১২	১৩		১৫	১৬	১৭		১৯
	২১	২২	২৩		২৫	২৬	২৭	

9.Count the picture and write down the number in the given boxes :

I) 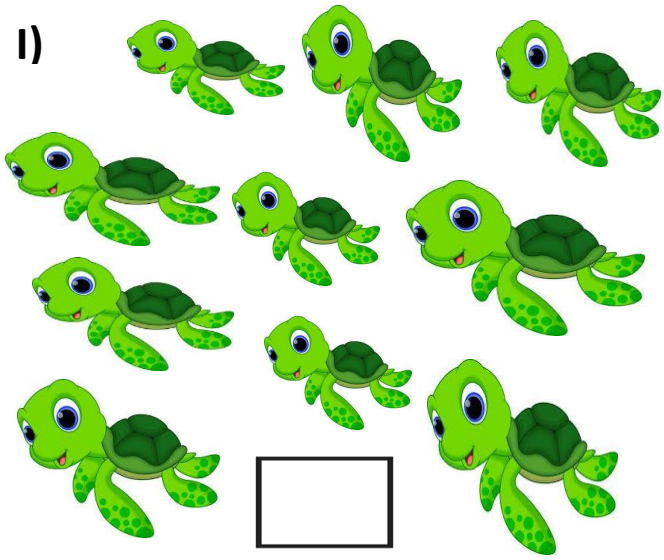	II) 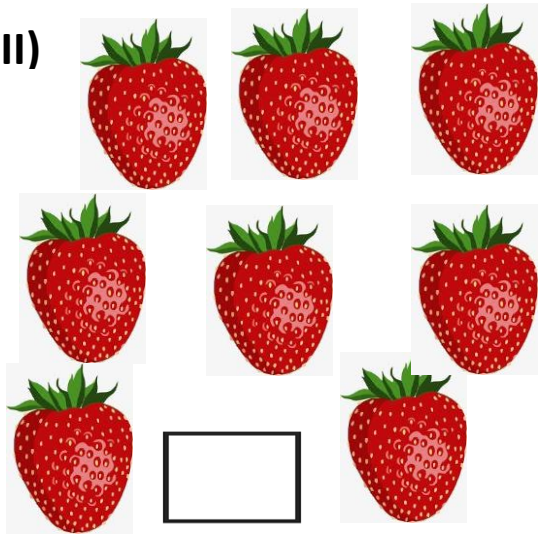
III) 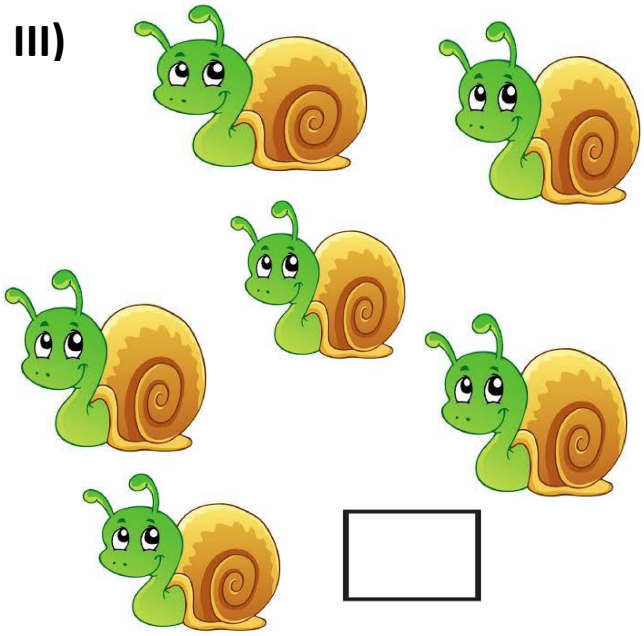	V) 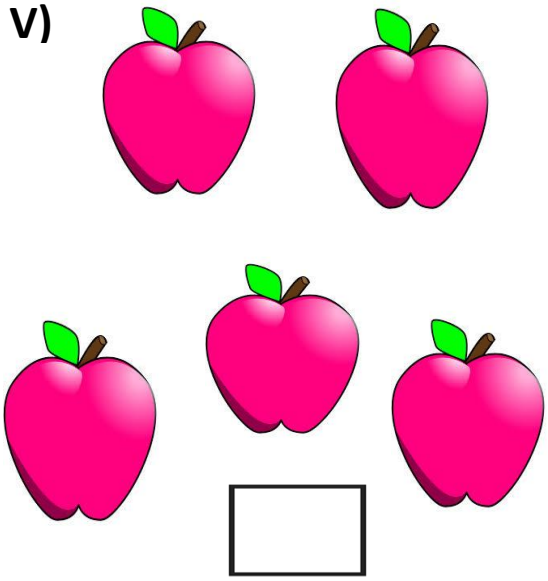

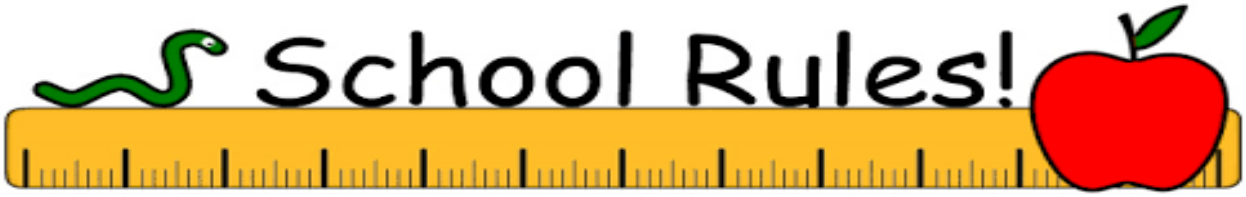

10.Count the picture and write down the number in the given boxes and do addition:

I)	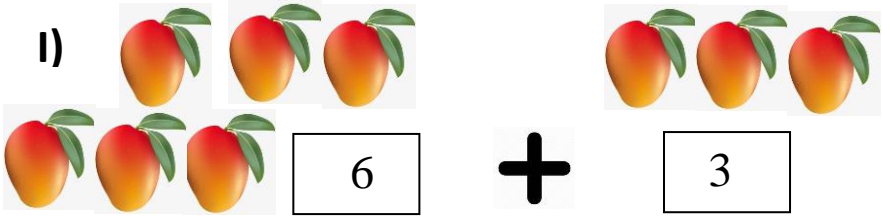	6	+	3	=	
II)	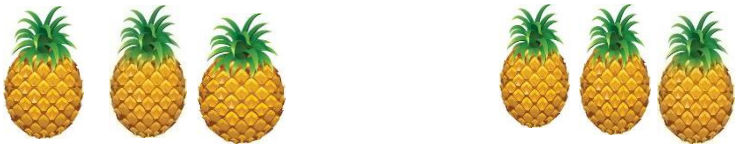	3	+	3	=	
III)	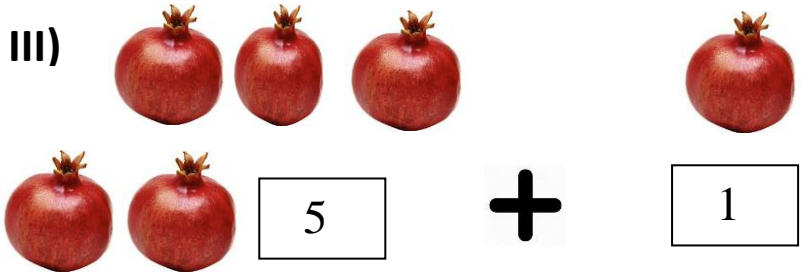	5	+	1	=	
IV)	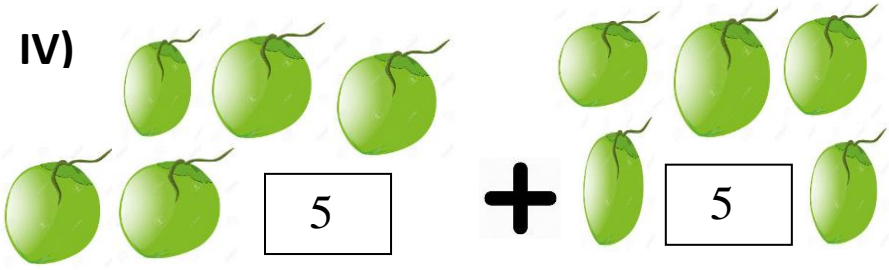	5	+	5	=	
V)	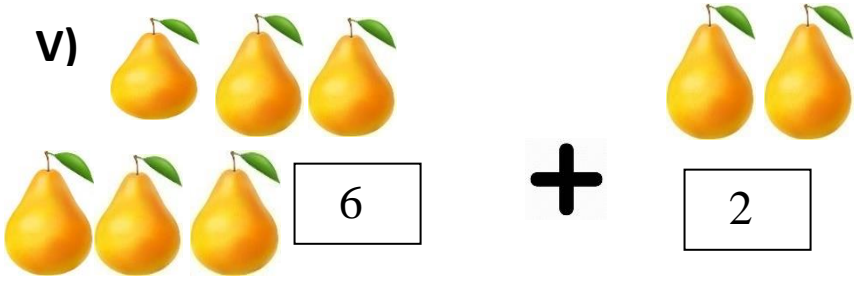	6	+	2	=	