Class Two Mathematics Lecture note

Shameema Akhtar
Asst. Mathematics Teacher
Jun 21, 2020

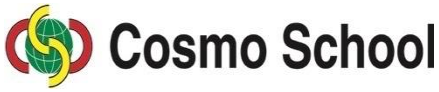

Chapter: Multiplication

Rivision-1.

1. Recite times table 1 to 10 within 10 minutes.

2. Fill in the blanks with the missing numbers.

a. $4 \times \square = 8$.

b. $\square \times 2 = 4$

c. $\square \times 2 = 14$

d. $2 \times \square = 16$

e. $9 \times 5 = \square$

3. Calculate by using multiplication sing:

a. 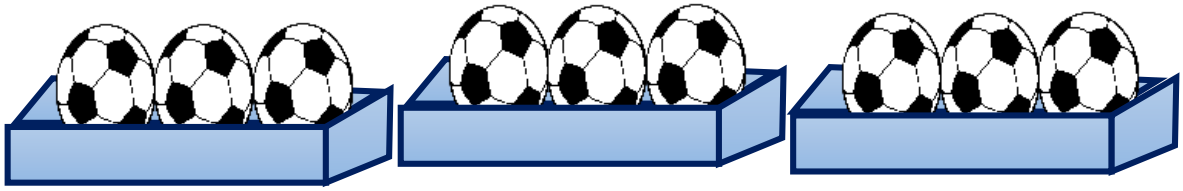

$\square \times \square = \square$ footballs

Class Two Mathematics Lecture note

Shameema Akhtar
Asst. Mathematics Teacher
Jun 21, 2020

b.

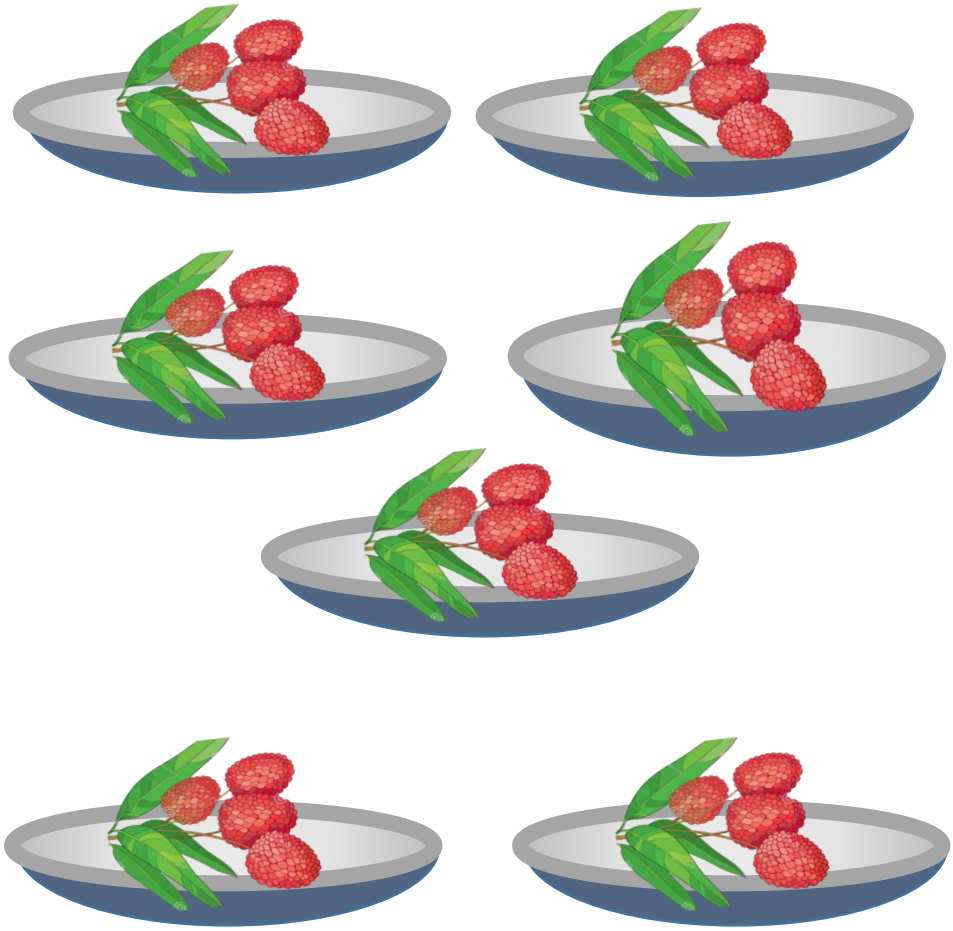

$\square \times \square = \square$ litchis

Class Two Mathematics Lecture note

Shameema Akhtar
Asst. Mathematics Teacher
Jun 21, 2020

c.

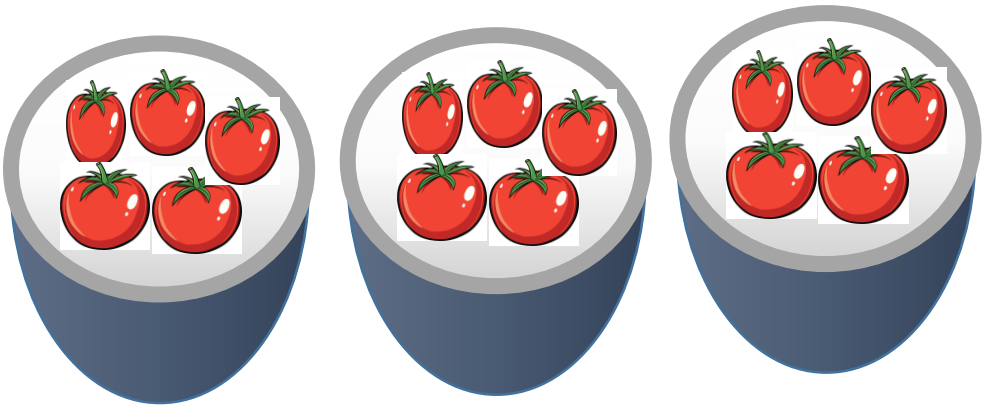

$\square \times \square = \square$ tomatos

3. Do Multiplications:

a.16×8 b.20×4 c.14×0