Exercise-4: Let's think about the time and match it with a straight line.

1)	6:00	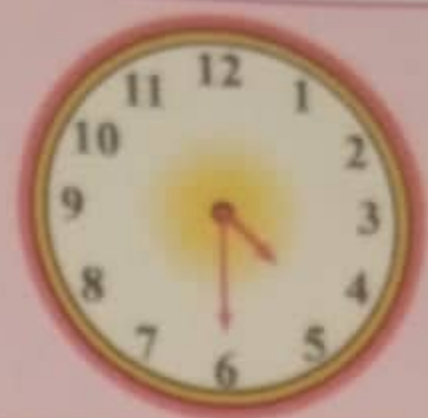
2)	4:30	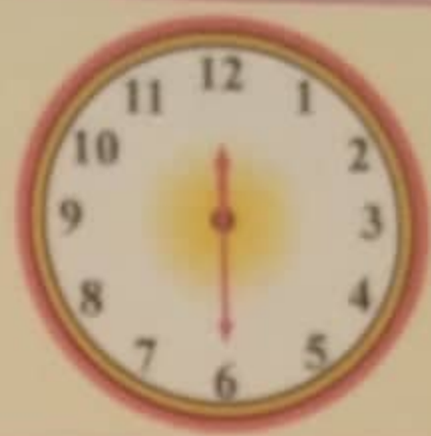
3)	10:00	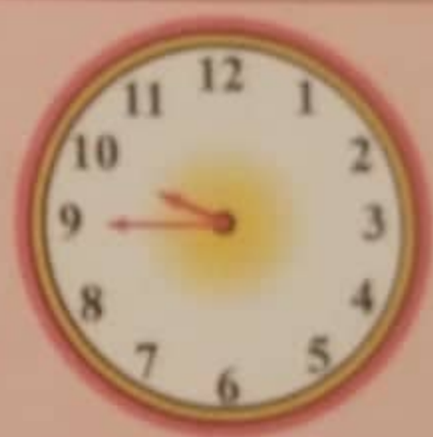
4)	9:45	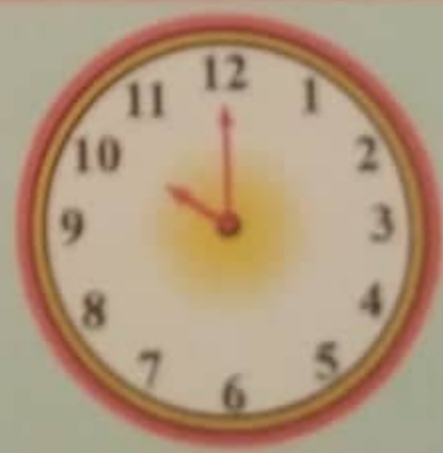
5)	12:00	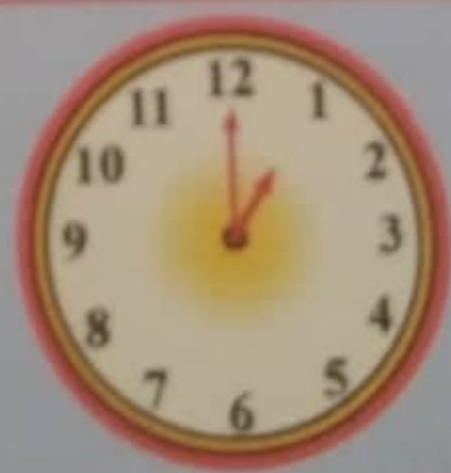
6)	01:00	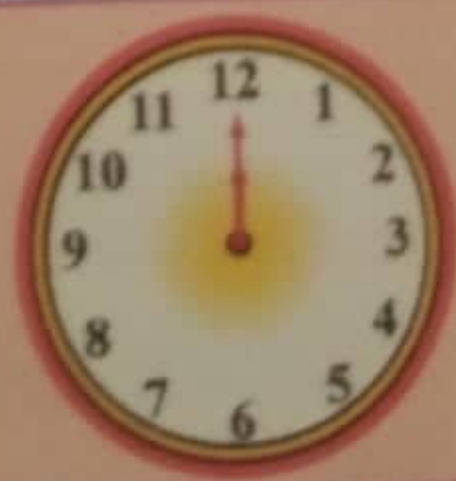

7)	12:10	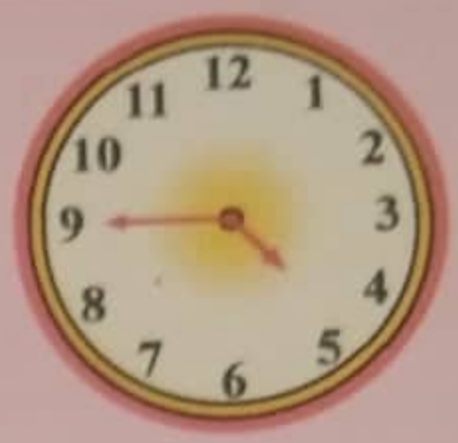
8)	4:45	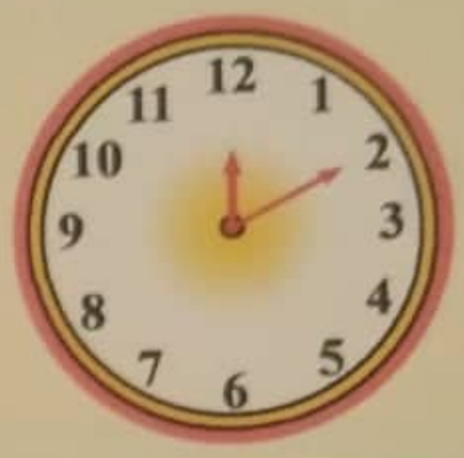
9)	11:25	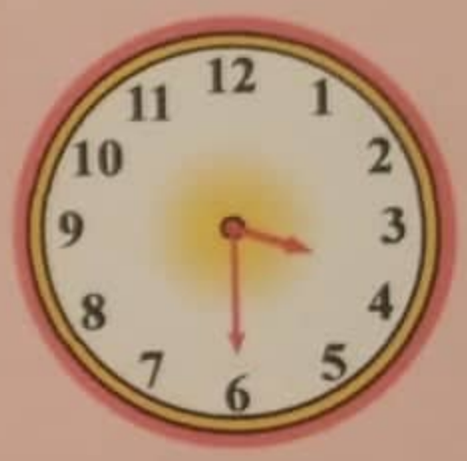
10)	1:20	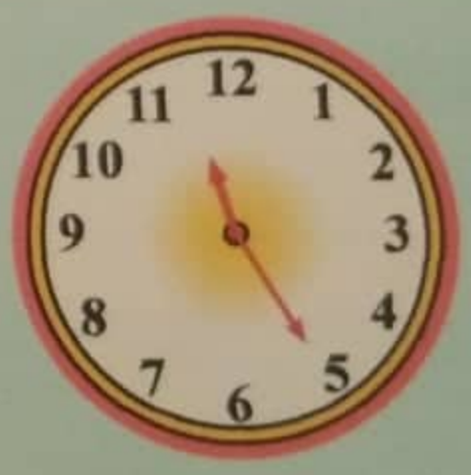
11)	3:30	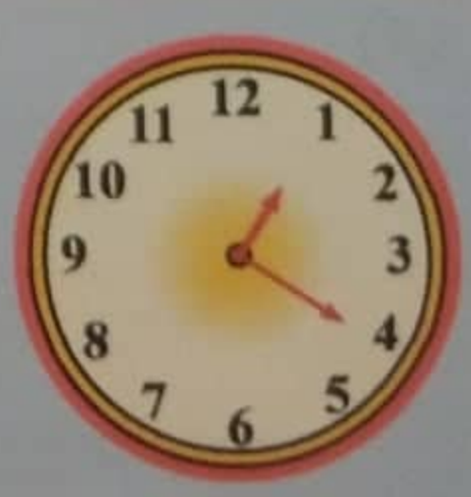