Exercise-1: Can you read the clock and write the time?

1. 4:30
2.
3.
4.
5.
6.
7.
8.
9.
10.
11.
12.
13.
14.
15.
16.

Exercise-2: Draw the hands of the clock by watching time which are given below.

1)	4:30	2)	5:00	3)	3:45
4)	1:00	5)	12:00	6)	10:30
7)	9:45	8)	8:00	9)	9:00
10)	8:10	11)	7:15	12)	6:45