Class: 3
Subject: Mathematics

Prepared by Shameema Akhtar

Date: 22/09/2020

Cosmo School

Revision sheet

Chapter: Geometry

****** CHT DATE : 24 / 09 / 2020

***** **Practice sheet 1 and 2**

1.

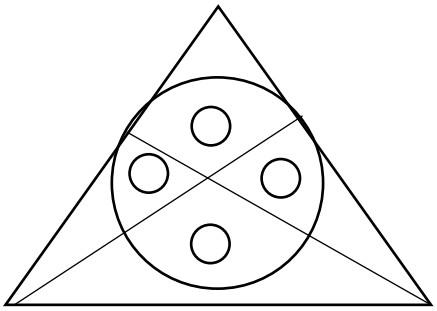

How many circles are there in the figure?

a.2 b.3 c.4 d.5

2.

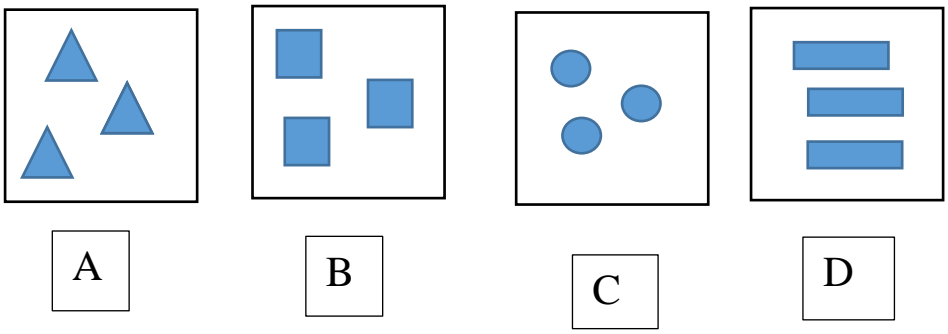

Rimi has 4 groups of shapes. In which group she will put a ring,

a.A b.B c.C d.D

Class: 3
Subject: Mathematics

Prepared by Shameema Akhtar

Date: 22/09/2020

3.

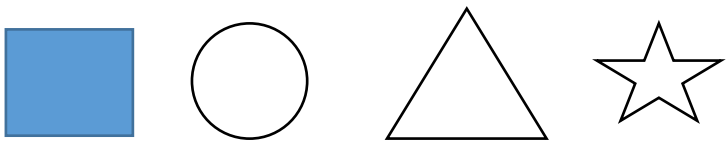

Name the shape which is shaded bellow?

a. Quadrilateral b. circle c. Triangle d. star

4.

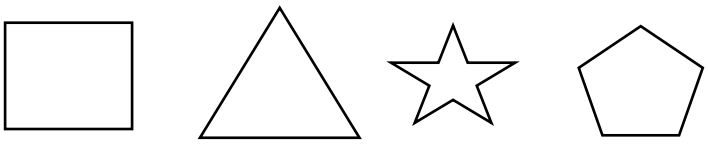

Which shape is not shown here?

a. Quadrilateral b. circle c. Triangle d. star

5. Which shape has four sides?

a. Quadrilateral b. circle c. Triangle d. star