Class: 2

Subject: Mathematics

Prepared by Shameema Akhtar

Date: 17/ 09/ 2020

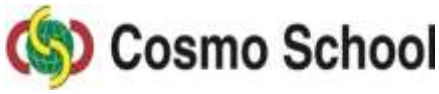

Chapter: Geometry

Solution of Lecture -1 notes

Answer to the question no-1

a. **Quadrangle:** A shape that is enclosed by 3 straight lines is called a Quadrangle or quadrilateral.

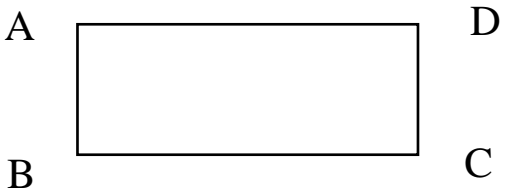

Here, ABCD is a quadrangle.

b .Rectangle: A quadrilateral where all four corners are right angle and opposite sides are equal is called a rectangle.

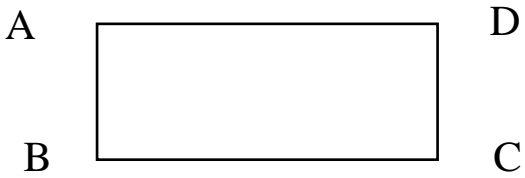

Here, ABCD is a rectangle.

c. Square: A quadrilateral where all four corners are right angle and all sides are equal is called a square.

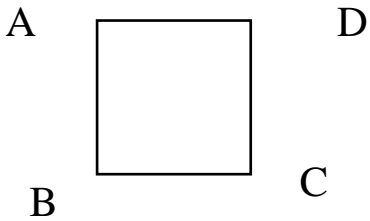

Here, ABCD is a square

Class: 2

Subject: Mathematics

Prepared by Shameema Akhtar

Date: 17/ 09/ 2020

Answer to the question no-2

a. four b. Rectangle c. equal d. opposite e. right angle

Answer to the question no-3

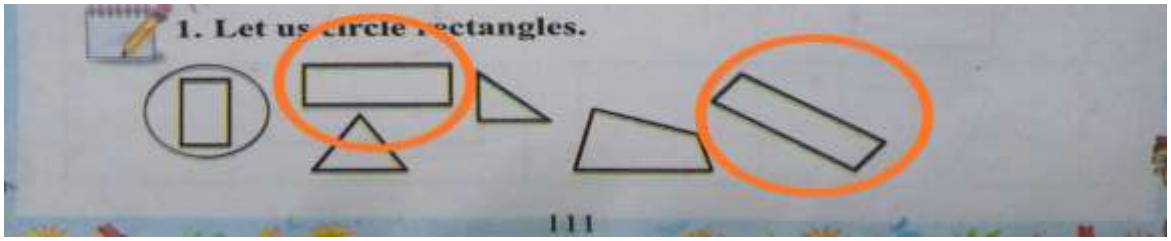

Answer to the question no-4

Do yourselves

Answer to the question no-5

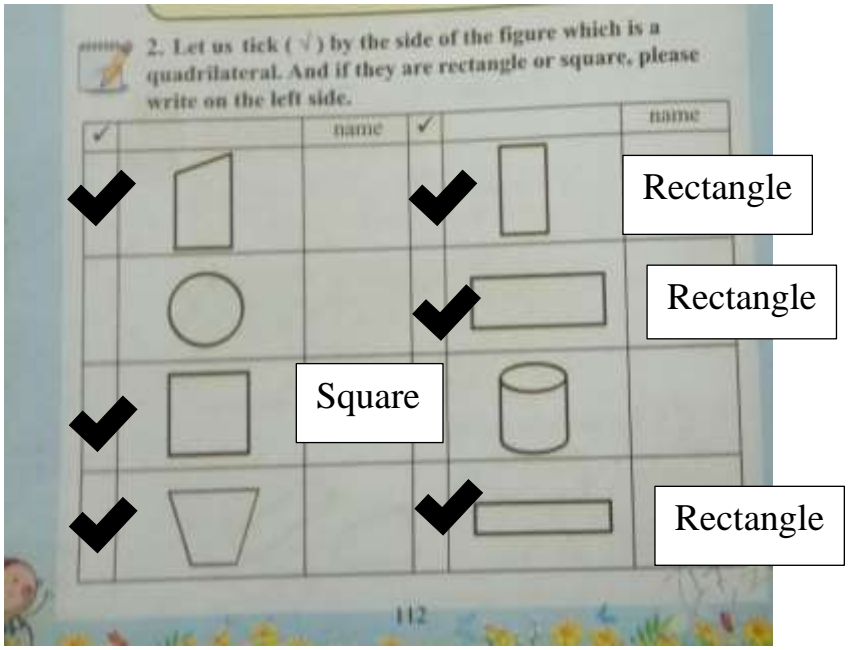